Oliver had eighteen cherries. He ate three of them. How many cherries does Oliver have left?

www.CommonCoreSheets.com

1

A chef had eight apples. After making a pie he had two left. How many apples did he use in the pie?

www.CommonCoreSheets.com

2

Adam has sixteen shirts. After he got rid of some there were six left. How many did he get rid of?

www.CommonCoreSheets.com

3

The book fair sold eight posters. Now they have two posters left. How many posters did they have to begin with?

www.CommonCoreSheets.com

4

15

www.CommonCoreSheets.com

1

6

www.CommonCoreSheets.com

2

10

www.CommonCoreSheets.com

3

10

www.CommonCoreSheets.com

4

A chef had eight apples. After making a pie he had two left. How many apples did he use in the pie?

www.CommonCoreSheets.com

5

Adam has sixteen shirts. After he got rid of some there were six left. How many did he get rid of?

www.CommonCoreSheets.com

6

The book fair sold eight posters. Now they have two posters left. How many posters did they have to begin with?

www.CommonCoreSheets.com

7

Sam had some quarters. He spent ten of them at the arcade and had eight left over. How many quarters did he have to start with?

www.CommonCoreSheets.com

8

6

www.CommonCoreSheets.com

5

10

www.CommonCoreSheets.com

6

10

www.CommonCoreSheets.com

7

18

www.CommonCoreSheets.com

8

Adam has sixteen shirts. After he got rid of some there were six left. How many did he get rid of?

www.CommonCoreSheets.com

The book fair sold eight posters. Now they have two posters left. How many posters did they have to begin with?

www.CommonCoreSheets.com

Sam had some quarters. He spent ten of them at the arcade and had eight left over. How many quarters did he have to start with?

www.CommonCoreSheets.com

A pet store had thirteen gerbils. If they sold six of them, how many would they have left?

www.CommonCoreSheets.com

10

www.CommonCoreSheets.com

9

10

www.CommonCoreSheets.com

10

18

www.CommonCoreSheets.com

11

7

www.CommonCoreSheets.com

12

The book fair sold eight posters. Now they have two posters left. How many posters did they have to begin with?

www.CommonCoreSheets.com

Sam had some quarters. He spent ten of them at the arcade and had eight left over. How many quarters did he have to start with?

www.CommonCoreSheets.com

A pet store had thirteen gerbils. If they sold six of them, how many would they have left?

www.CommonCoreSheets.com

A group was sitting at a lunch table. After finishing, eight people left and there were six left at the table. How many people were at the table to start with?

www.CommonCoreSheets.com

10

www.CommonCoreSheets.com

13

18

www.CommonCoreSheets.com

14

7

www.CommonCoreSheets.com

15

14

www.CommonCoreSheets.com

16

Sam had some quarters. He spent ten of them at the arcade and had eight left over. How many quarters did he have to start with?

www.CommonCoreSheets.com

A pet store had thirteen gerbils. If they sold six of them, how many would they have left?

www.CommonCoreSheets.com

A group was sitting at a lunch table. After finishing, eight people left and there were six left at the table. How many people were at the table to start with?

www.CommonCoreSheets.com

At the arcade Mike spent nine tickets on stuffed tiger. Then he had two left. How many tickets did Mike have to start with?

www.CommonCoreSheets.com

18

www.CommonCoreSheets.com

17

7

www.CommonCoreSheets.com

18

14

www.CommonCoreSheets.com

19

11

www.CommonCoreSheets.com

20

Name:

1. _____
2. _____
3. _____
4. _____
5. _____
6. _____
7. _____
8. _____
9. _____
10. _____
11. _____
12. _____
13. _____
14. _____
15. _____
16. _____
17. _____
18. _____
19. _____
20. _____

Name:

1. _____
2. _____
3. _____
4. _____
5. _____
6. _____
7. _____
8. _____
9. _____
10. _____
11. _____
12. _____
13. _____
14. _____
15. _____
16. _____
17. _____
18. _____
19. _____
20. _____

Math www.CommonCoreSheets.com

Name:

1-10	95	90	85	80	75	70	65	60	55	50
11-20	45	40	35	30	25	20	15	10	5	0

1. 15
2. 6
3. 10
4. 10
5. 18
6. 7
7. 14
8. 11
9. 9
10. 10
11. 5
12. 17
13. 15
14. 8
15. 7
16. 3
17. 12
18. 14
19. 8
20. 6