Name _____

Title of Graph: Favorite Ice Cream Flavors

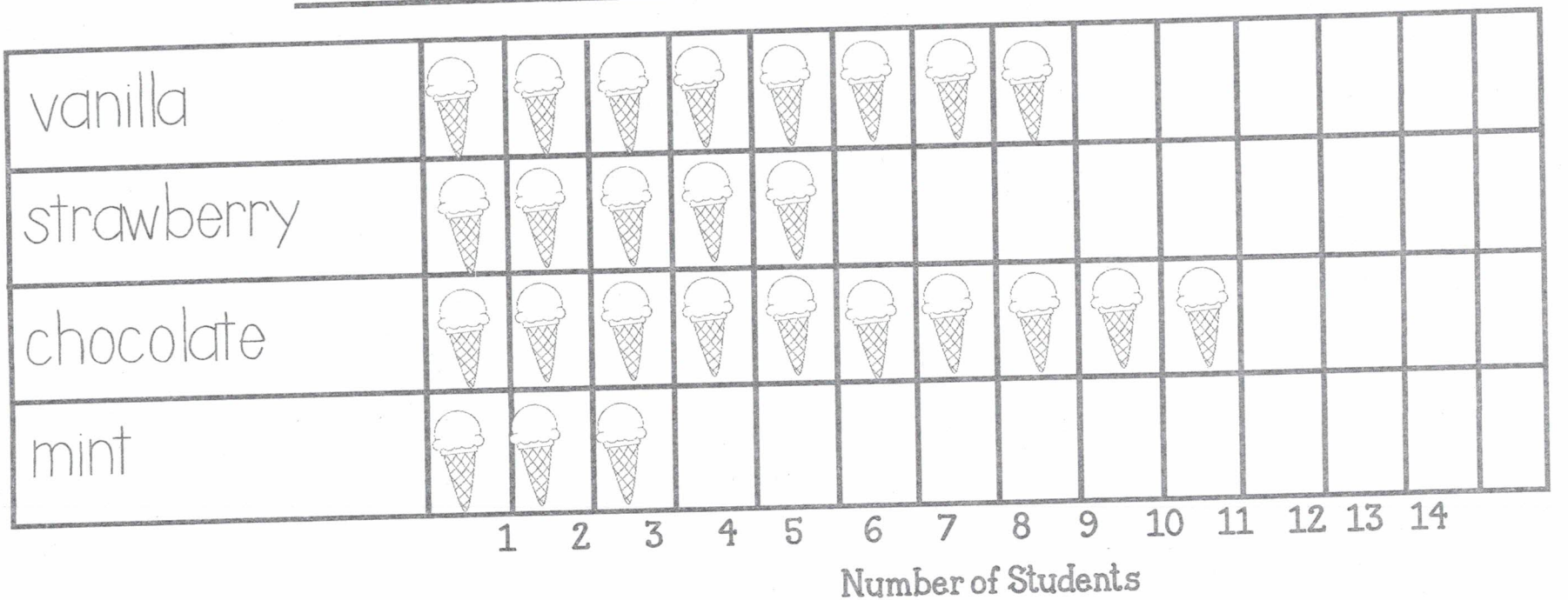

1. Which one has the greatest? _____

2. Which one has the fewest? _____

3. How many more _____ than _____ are there? _____

beach time graph

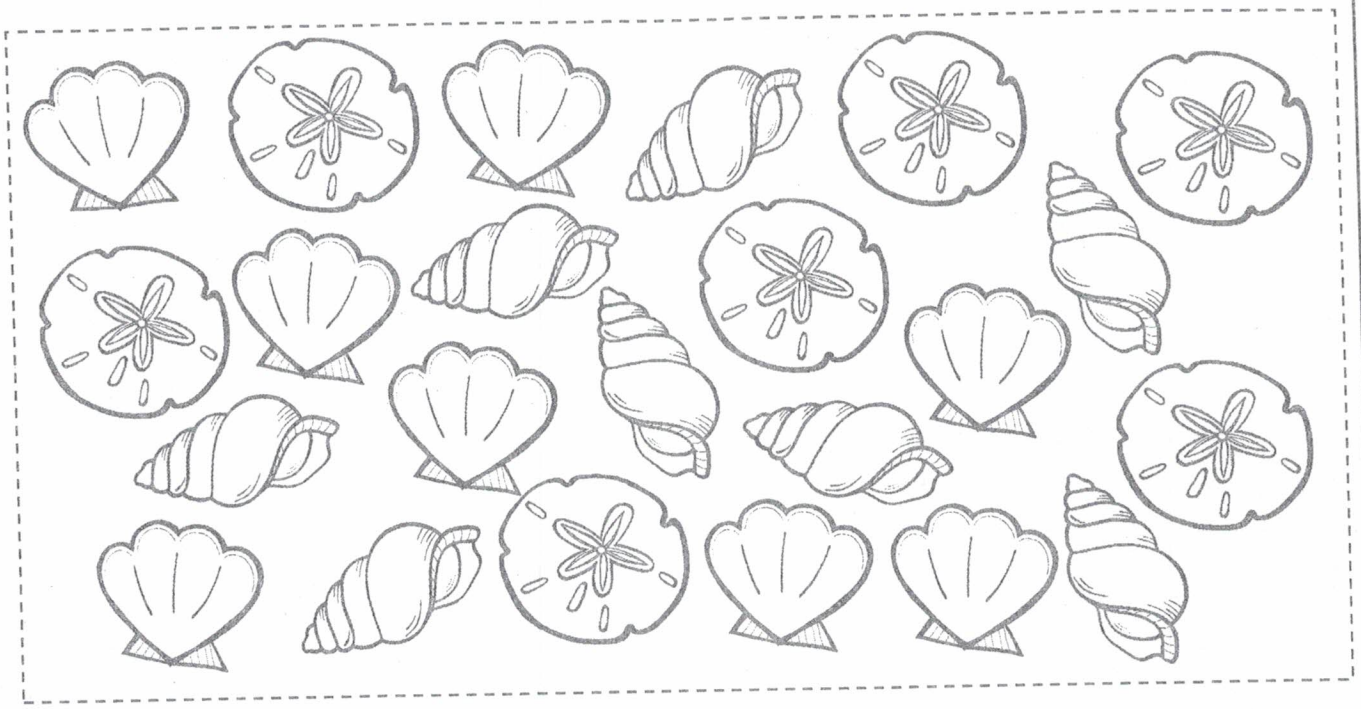

Color the graph to match the pictures. Answer the questions about the graph.

shells											
sand dollar											
clam											

1. Which one has the greatest? _____

2. Which one has the fewest? _____

3. How many more _____ than _____ are there? _____

4. How many fewer _____ than _____ are there? _____