CIRCULAR CONSTRUCTIONS

_____
(name)

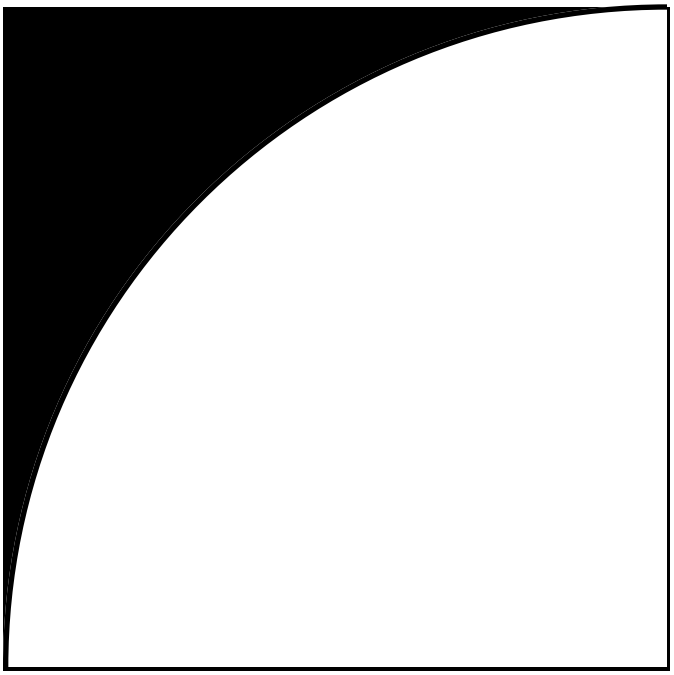

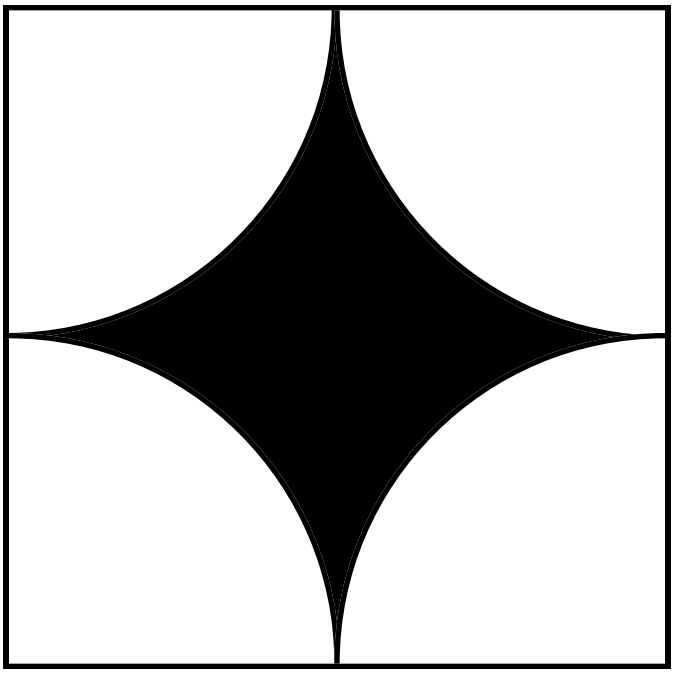

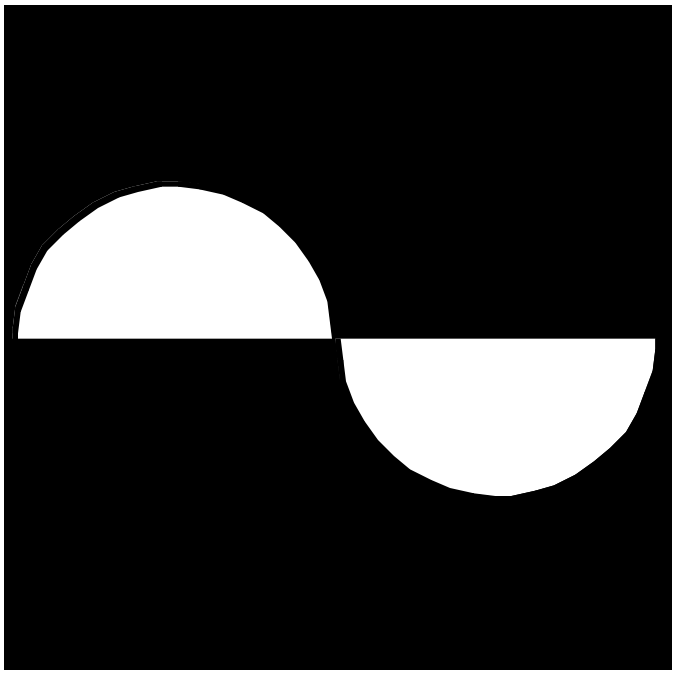

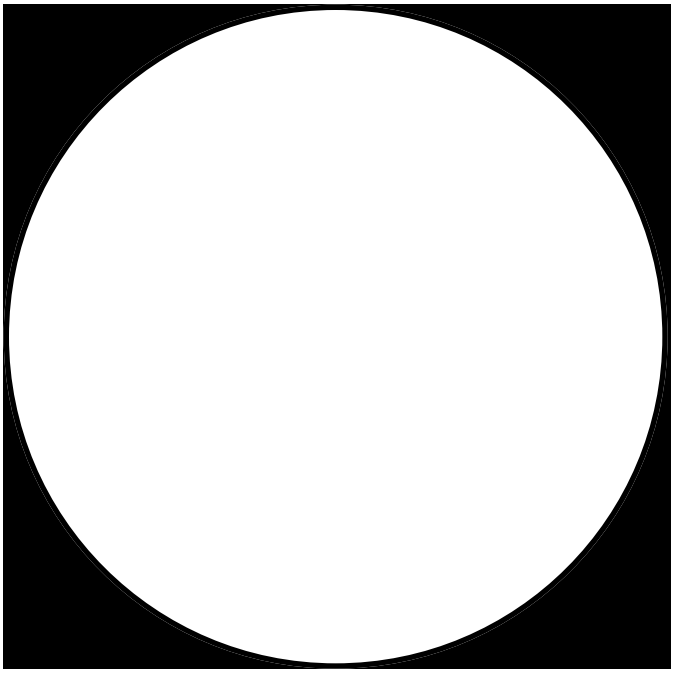

Each square has a side length of 1.
Find the shaded area.

CIRCULAR CONSTRUCTIONS

_____
(name)

Each square has a side length of 1.
Reconstruct the pictures with a compass and straightedge.
Find the shaded area.
