# Step 4 - Dominant 7th Chords 1st Inversion Workbook

## Dominant 7th Chord 1st Inversion

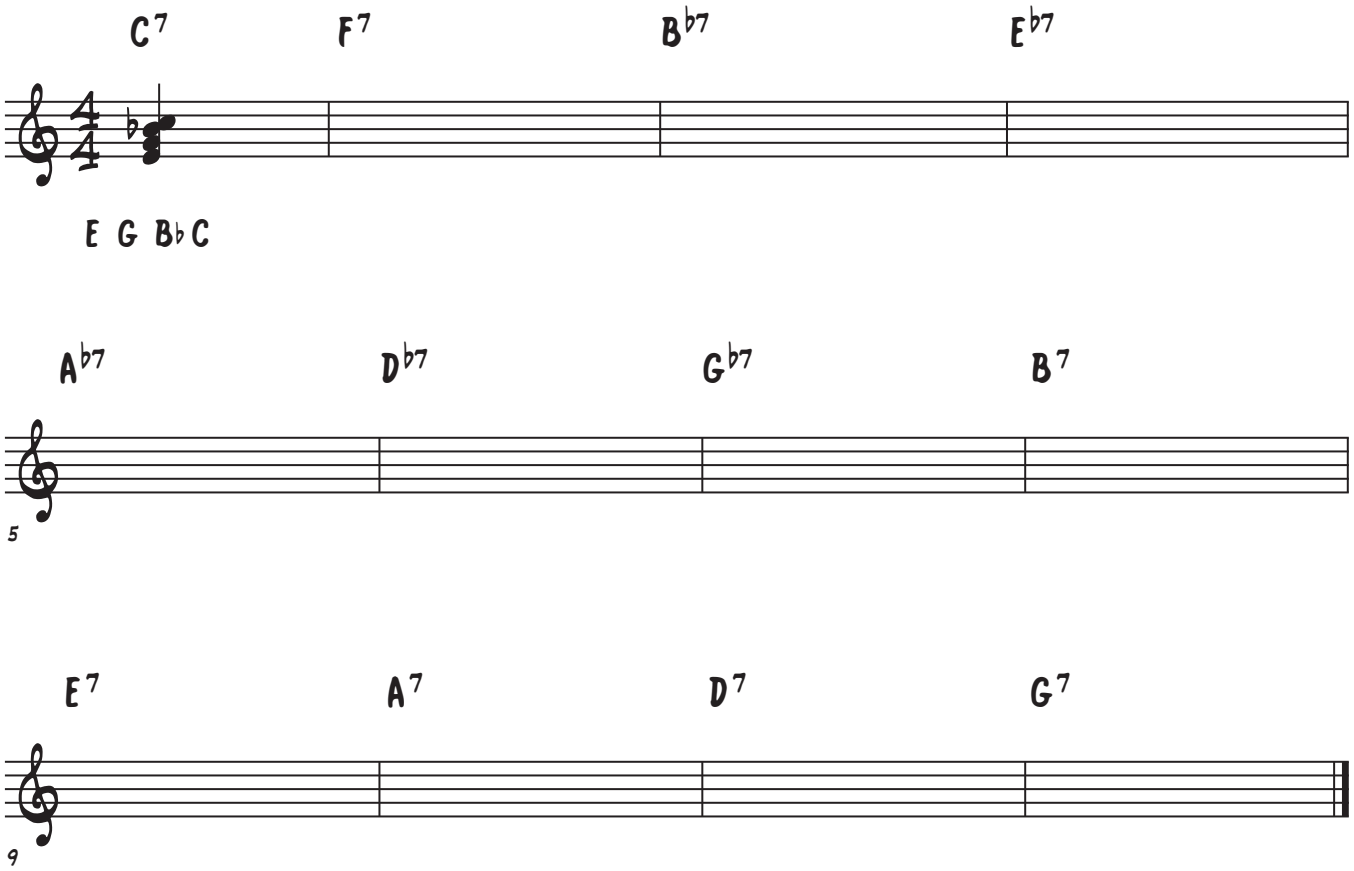

#1 Draw The Notes To Each Dominant 7th Chord In First Inversion And Write The Name Of Each Note In The Chord Below

© Jazzpianoschool.com 2017

# Step 4 - Dominant 7th Chords 2nd Inversion Workbook

## Dominant 7th Chord 2nd Inversion

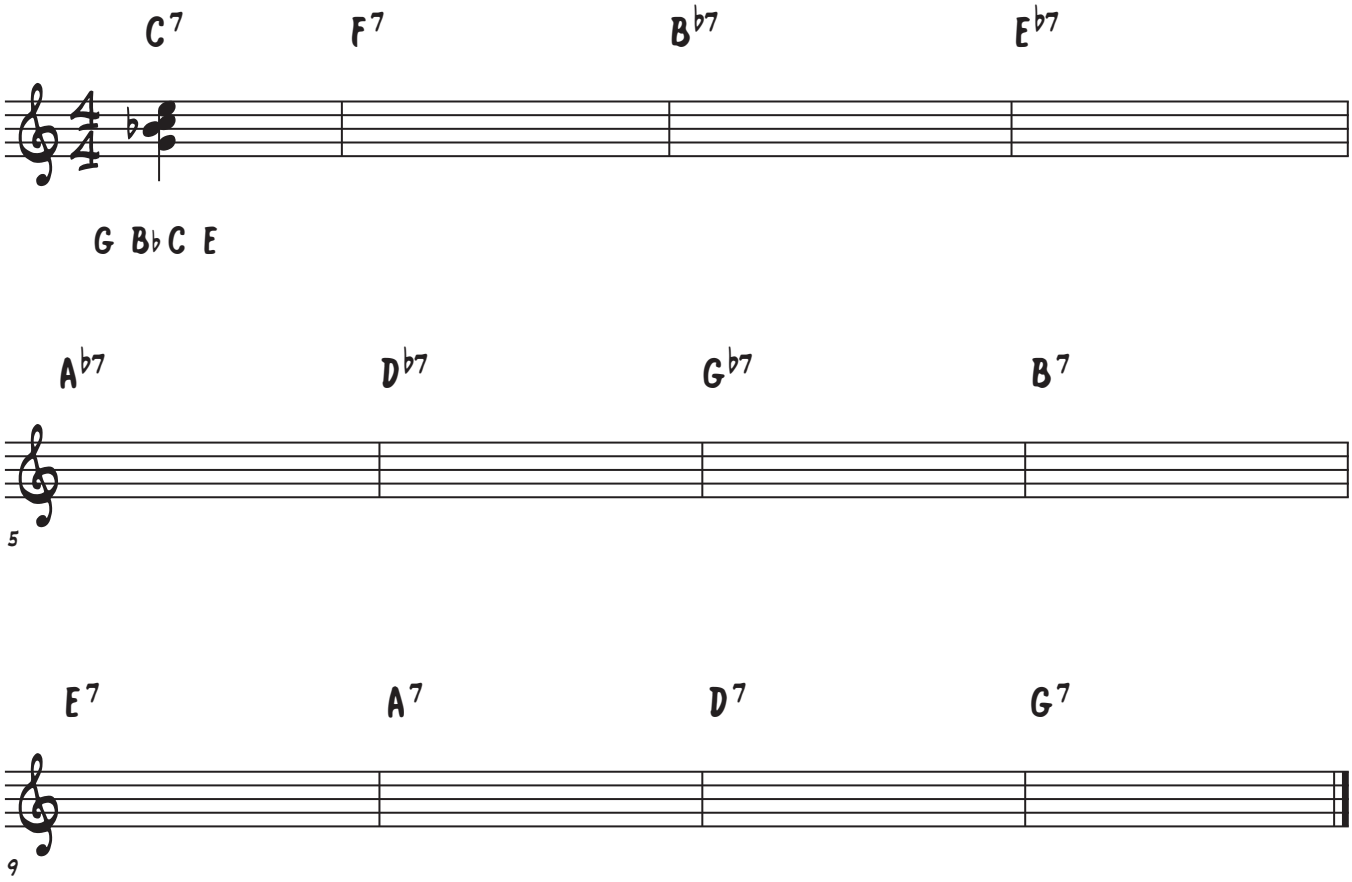

#1 Draw The Notes To Each Dominant 7th Chord In Second Inversion And Write The Name Of Each Note In The Chord Below

© Jazzpianoschool.com 2017

# Step 4 - Dominant 7th Chords 3rd Inversion Workbook

## Dominant 7th Chord 3rd Inversion

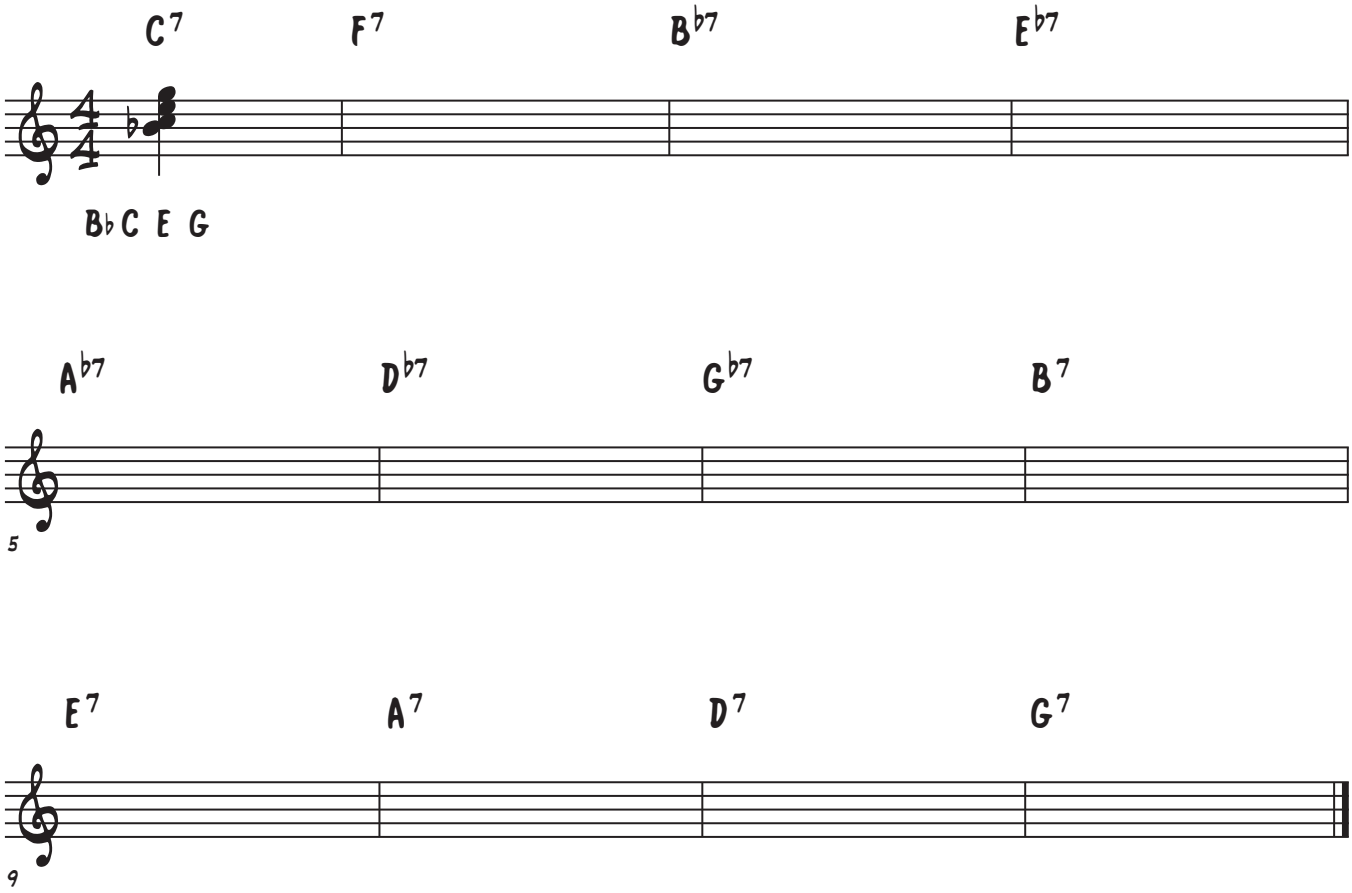

#1 Draw The Notes To Each Dominant 7th Chord In Third Inversion And Write The Name Of Each Note In The Chord Below

© Jazzpianoschool.com 2017

# Step 4 - Major 7th Cords 1st Inversion Workbook

## Major 7th Chord 1st Inversion

#1 Draw The Notes To Each Major 7th Chord In First Inversion And Write The Name Of Each Note In The Chord Below

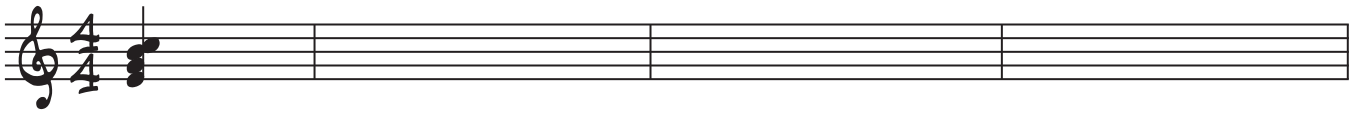

C maj7 F maj7 B♭ maj7 E♭ maj7

E G B C

A♭ maj7 D♭ maj7 G♭ maj7 B maj7

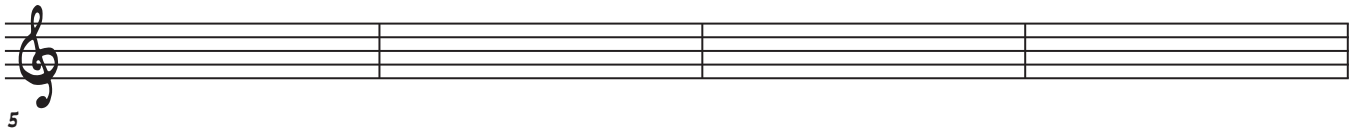


E maj7 A maj7 D maj7 G maj7

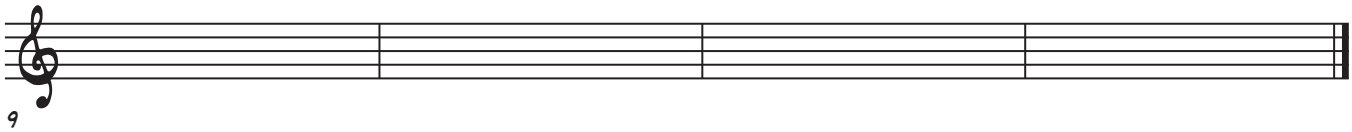


© Jazzpianoschool.com 2017

# Step 4 - Major 7th Chords 2nd Inversion Workbook

## Major 7th Chord 2nd Inversion

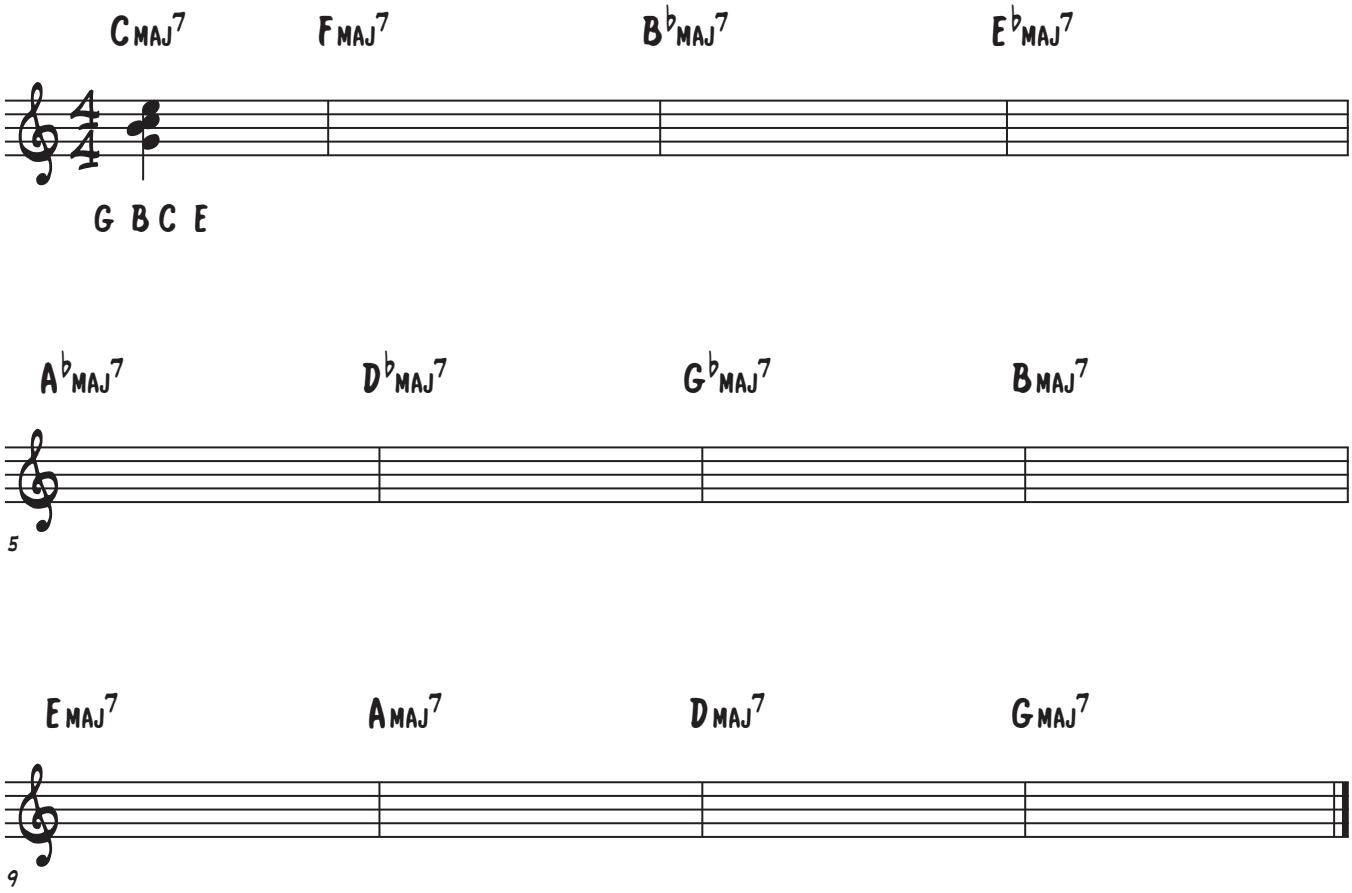

#1 Draw The Notes To Each Major 7th Chord In Second Inversion And Write The Name Of Each Note In The Chord Below

© Jazzpianoschool.com 2017

# Step 4 - Major 7th Chords 3rd Inversion Workbook

## Major 7th Chord 3rd Inversion

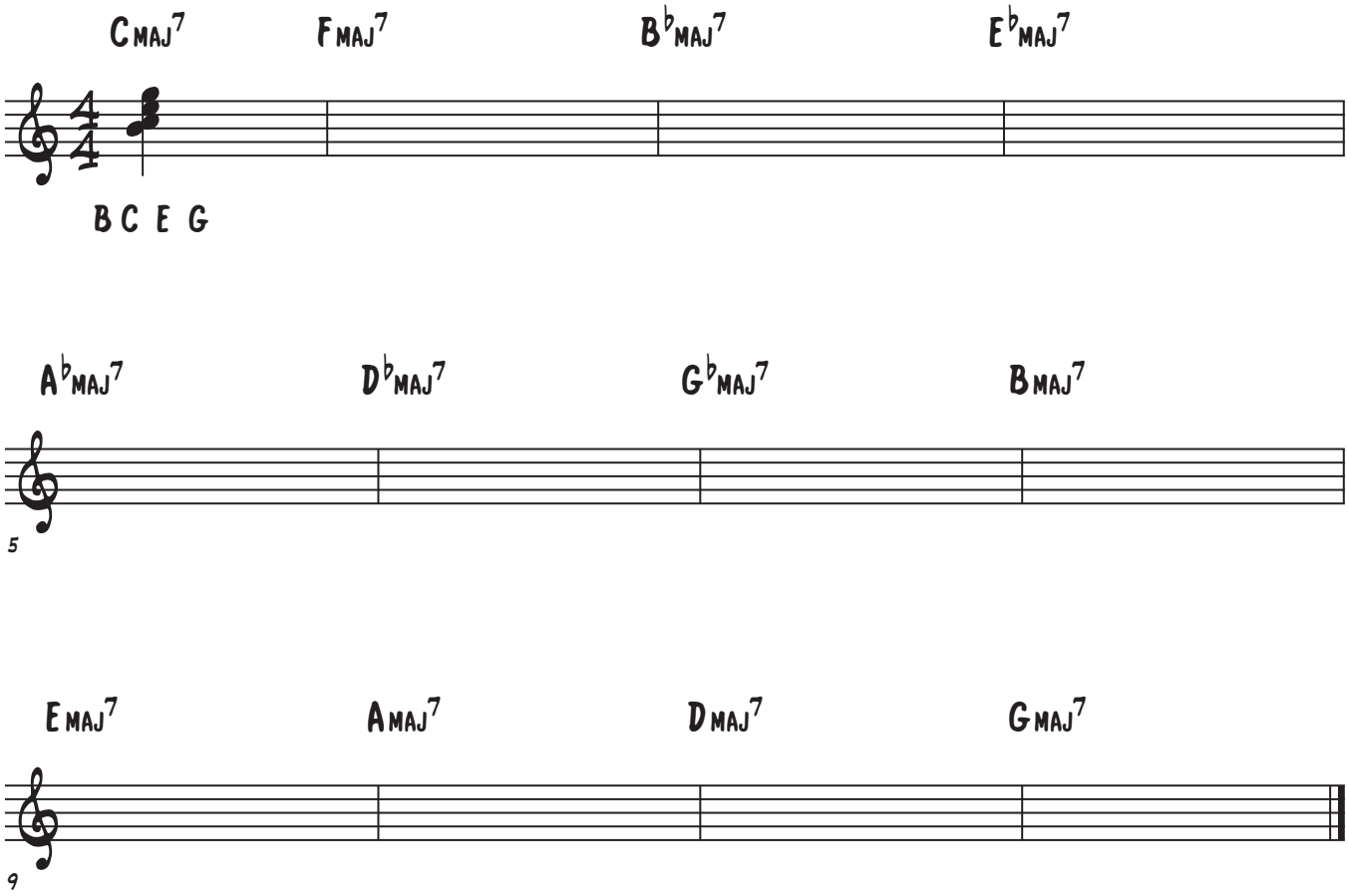

#1 Draw The Notes To Each Major 7th Chord In Third Inversion And Write The Name Of Each Note In The Chord Below

© Jazzpianoschool.com 2017

# Step 4 - Minor 7th Chords 1st Inversion Workbook

## Minor 7th Chord 1st Inversion

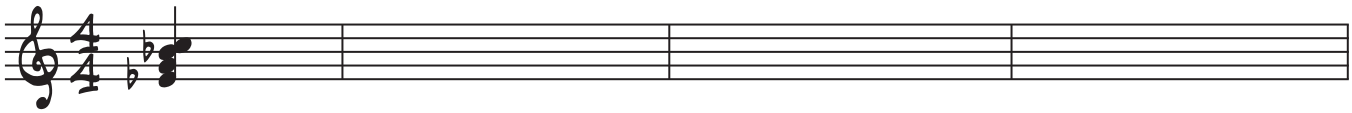

#1 Draw The Notes To Each Minor 7th Chord In First Inversion And Write The Name Of Each Note In The Chord Below

C-7 F-7 B♭-7 E♭-7

E♭ G B♭ C

A♭-7 D♭-7 G♭-7 B-7

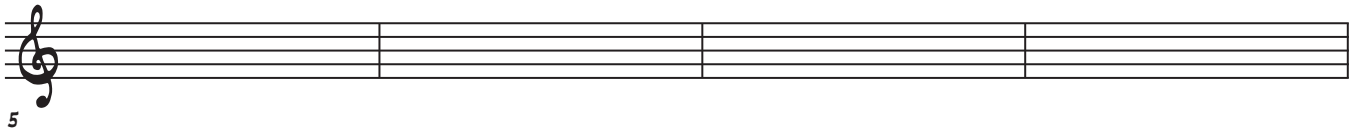


E-7 A-7 D-7 G-7

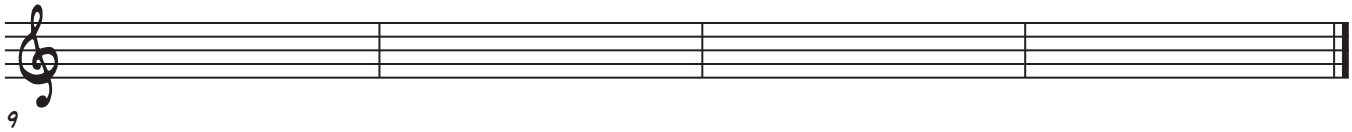


© Jazzpianoschool.com 2017

# Step 4 - Minor 7th Chords 2nd Inversion Workbook

## Minor 7th Chord 2nd Inversion

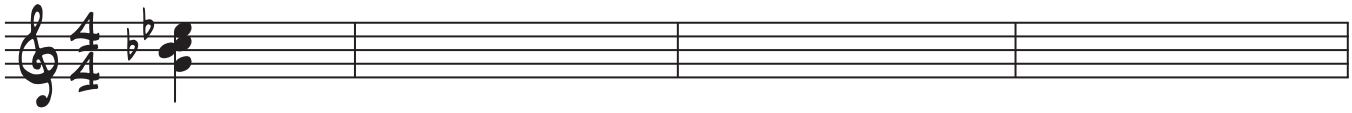

#1 Draw The Notes To Each Minor 7th Chord In Second Inversion And Write The Name Of Each Note In The Chord Below

C-7 F-7 B♭-7 E♭-7

G B♭ C E♭

A♭-7 D♭-7 G♭-7 B-7

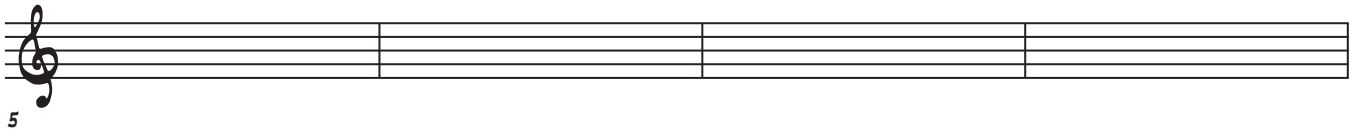

E-7 A-7 D-7 G-7

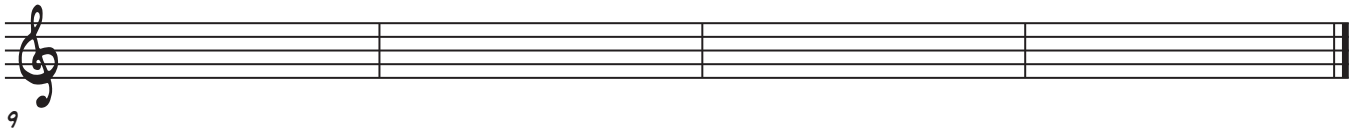

© Jazzpianoschool.com 2017

# Step 4 - Minor 7th Chords 3rd Inversion Workbook

## Minor 7th Chord 3rd Inversion

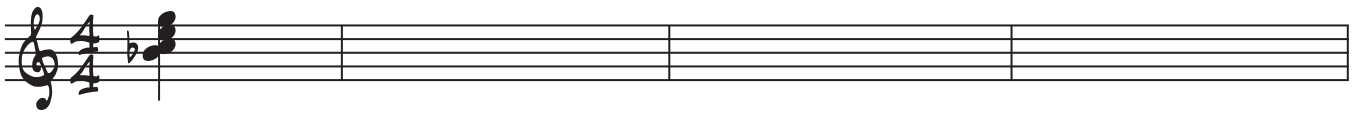

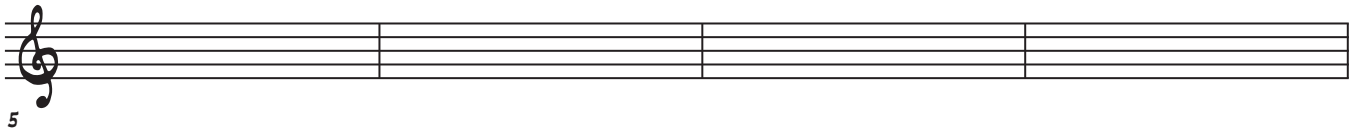

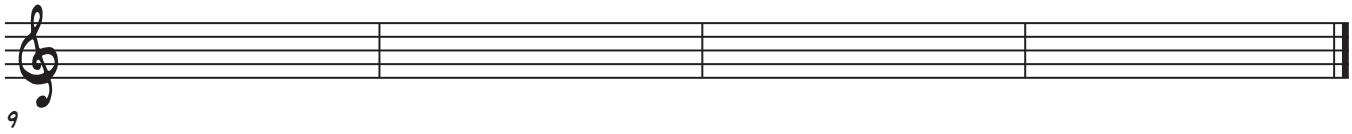

#1 Draw The Notes To Each Minor 7th Chord In Third Inversion And Write The Name Of Each Note In The Chord Below

C-7 F-7 B♭-7 E♭-7

B♭ C E♭ G

A♭-7 D♭-7 G♭-7 B-7

5

E-7 A-7 D-7 G-7

9

© Jazzpianoschool.com 2017