Name: _____ Date: _____

Multiply Side Lengths to Find the Area

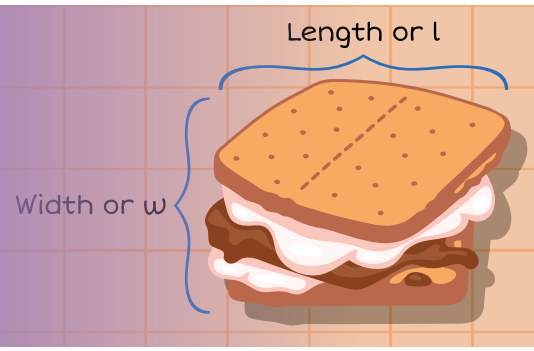

Find the area of each rectangle by multiplying. Remember to include the unit of measurement.

Example

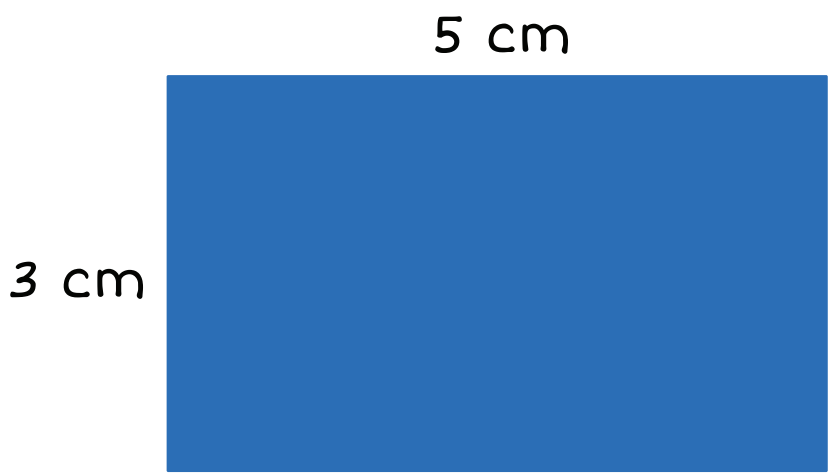

To find the area of a rectangle, multiply the length by the width (l x w).

3 cm x 5 cm = 15 square cm

Area= 15 square cm

Next page

1.

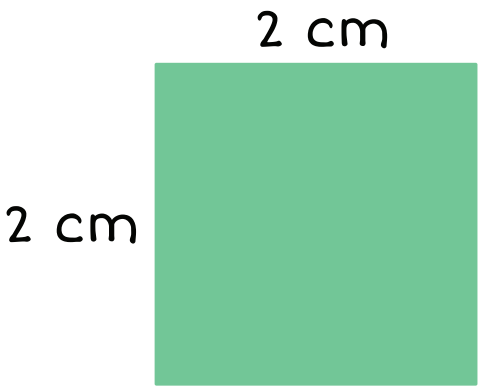

Area=

2.

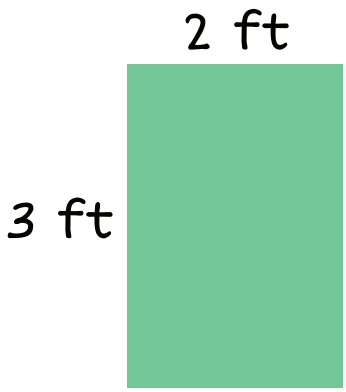

Area=

Next page

3.

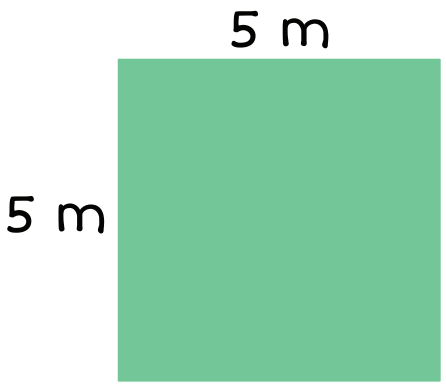

Area=

4.

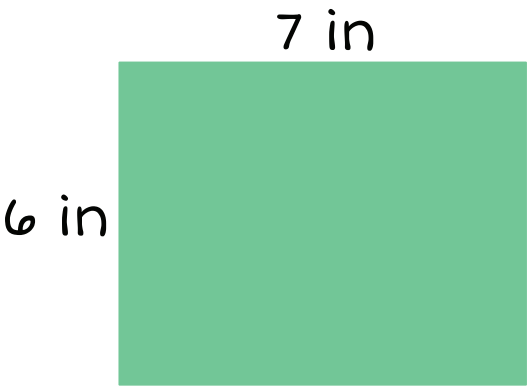

Area=

Next page

5.

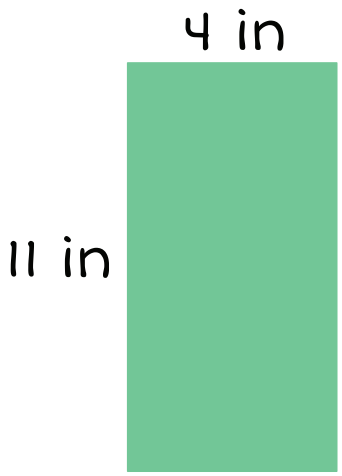

Area=

6.

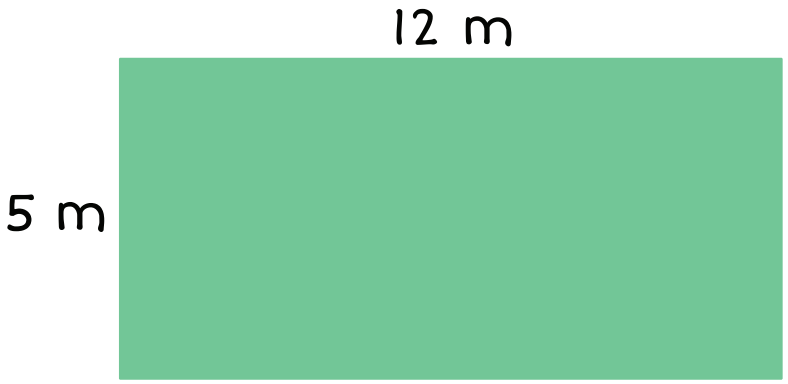

Area=

Next page

7.

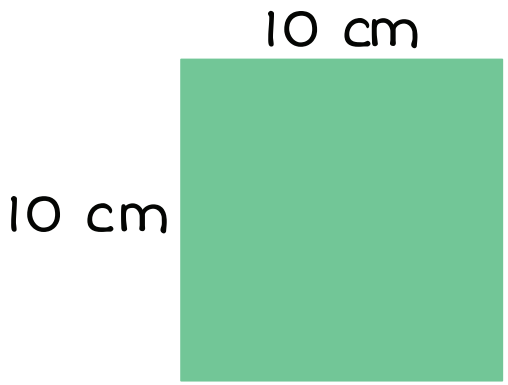

Area=

8.

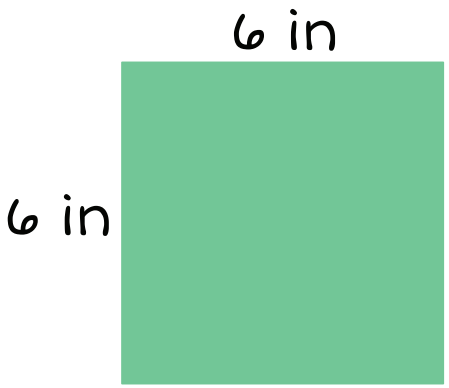

Area=

Next page

9.

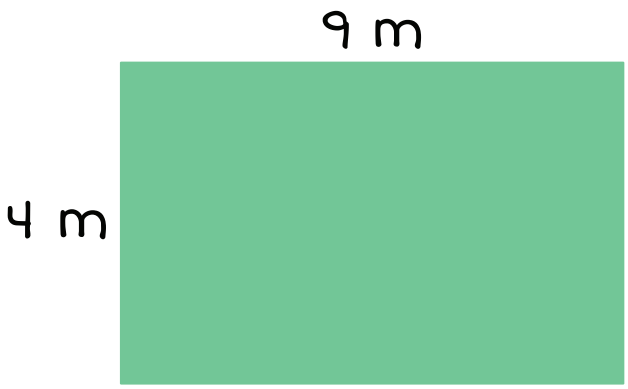

Area=

10.

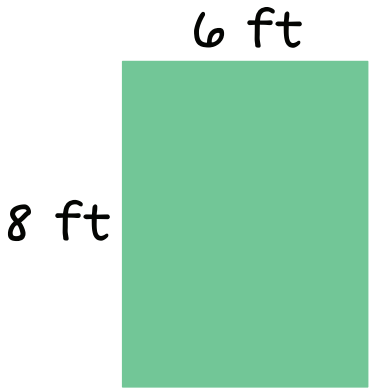

Area=