Name: _____ Date: _____

Compare with Blocks

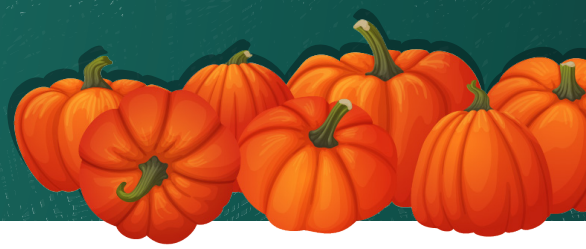

Harper sees more pumpkins! Can you compare groups of pumpkins? Use your place-value chart and blocks. Then, circle the number that is greater than the other.

Example: Which is bigger: 23 or 26?

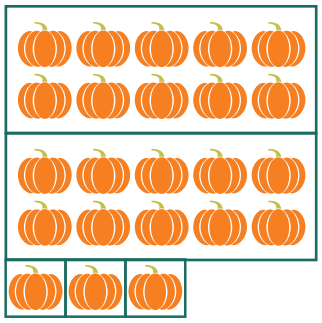

23

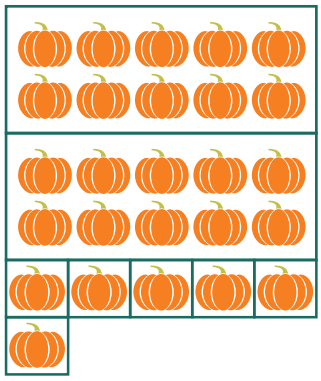

26

Tens	Ones

Use your place-value chart to show each number!

Tens	Ones

1. Which number is bigger: 33 or 39?

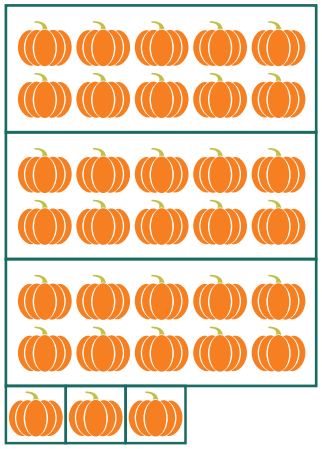

33

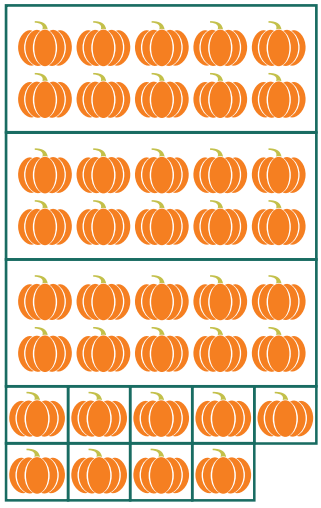

39

Next page

2. Which number is bigger: 31 or 21?

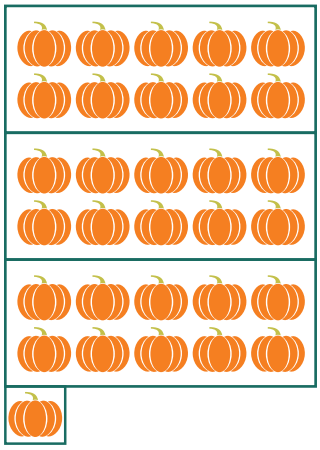

31

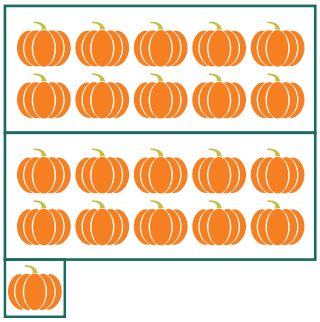

21

3. Which number is bigger: 45 or 52?

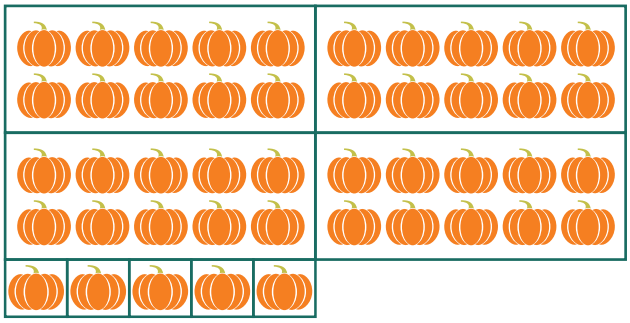

45

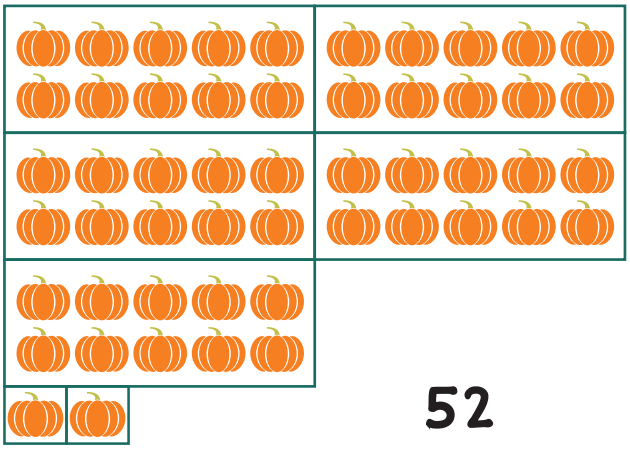

52

4. Which number is bigger: 70 or 64?

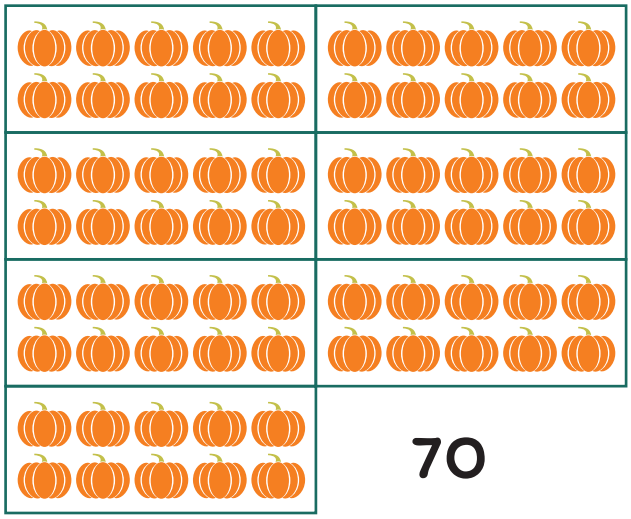

70

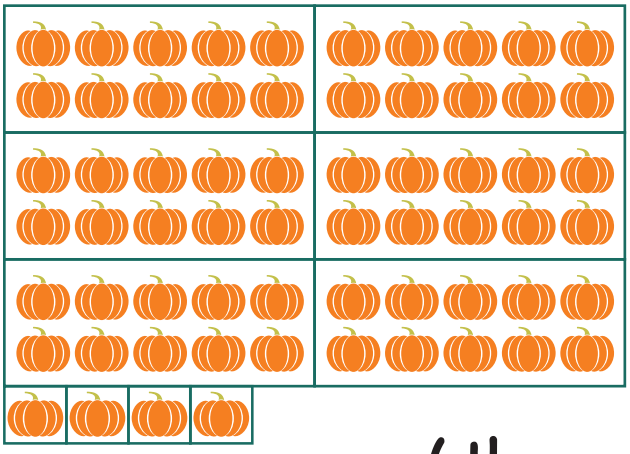

64

Next page

5.

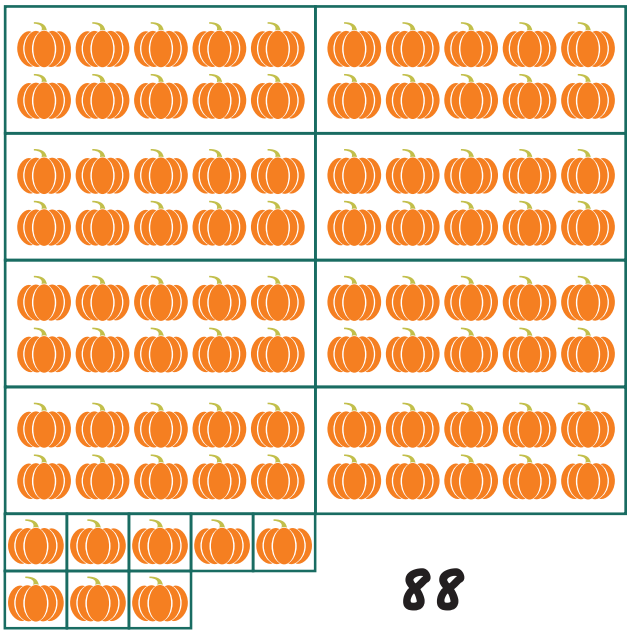

Which number is bigger: *88* or *87*?

88

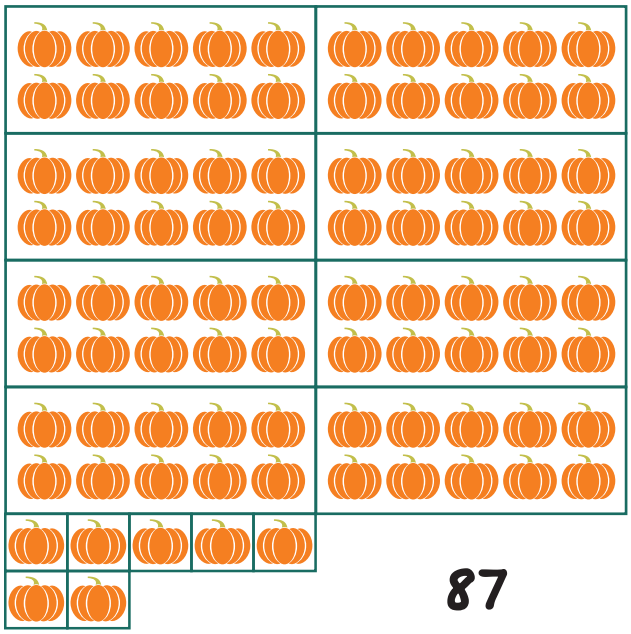

87

Challenge: What is the biggest number you can make with 9 rods and 9 cubes? Use your blocks and write the number on the line below.

Tens	Ones

The biggest number is _____.