
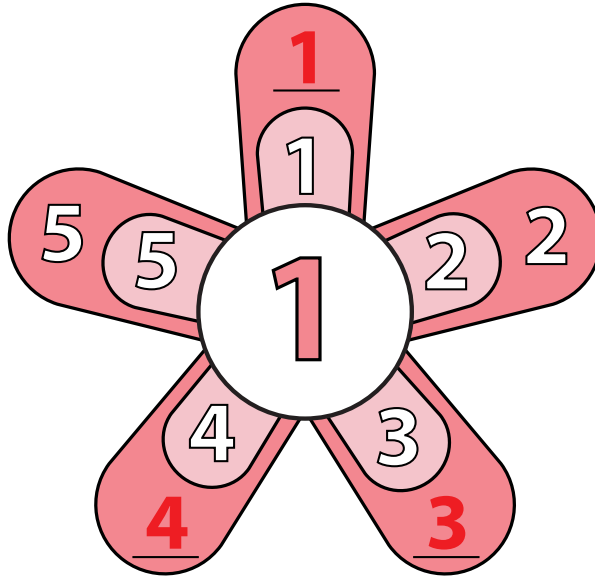


Name: \_\_\_\_\_ Date: \_\_\_\_\_


# Flower Multiplication

Can you fill in the missing numbers in the multiplication flowers? Use any strategy to help you multiply!

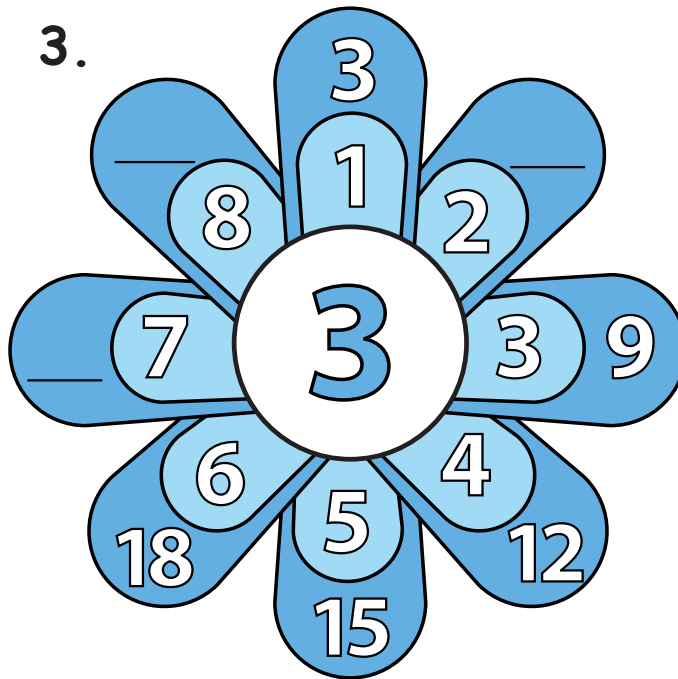
Example:




2.




3.



4.



Fill out the multiplication flower. Write your answer on the line of each multiplication fact!



**Multiply by 5**

$$5 \times 1 = \underline{\quad}$$

$$5 \times 2 = \underline{\quad}$$

$$5 \times 3 = \underline{\quad}$$

$$5 \times 4 = \underline{\quad}$$

$$5 \times 5 = \underline{\quad}$$