Name: _____ Date: _____

Make and Analyze a Bar Graph

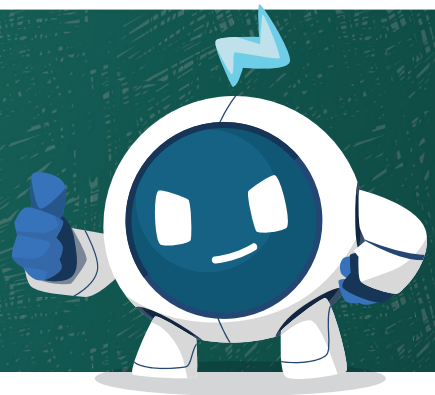

Dot the Robot has gathered data from the city students about their favorite lunch foods! Complete the tally mark data. Complete and color the bar graph to show the lunch favorites.

Lunch Favorites	Total Number of Students	Tally Marks
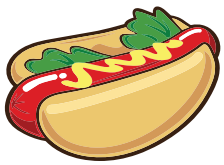 **Example:** Hot Dogs	6	𝍸 I
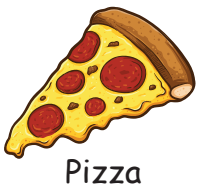 Pizza	10	
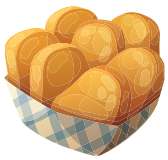 Chicken Nuggets	8	
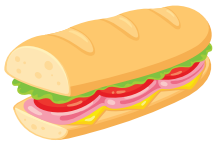 Sandwich	5	
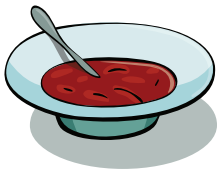 Soup	3	

Next page

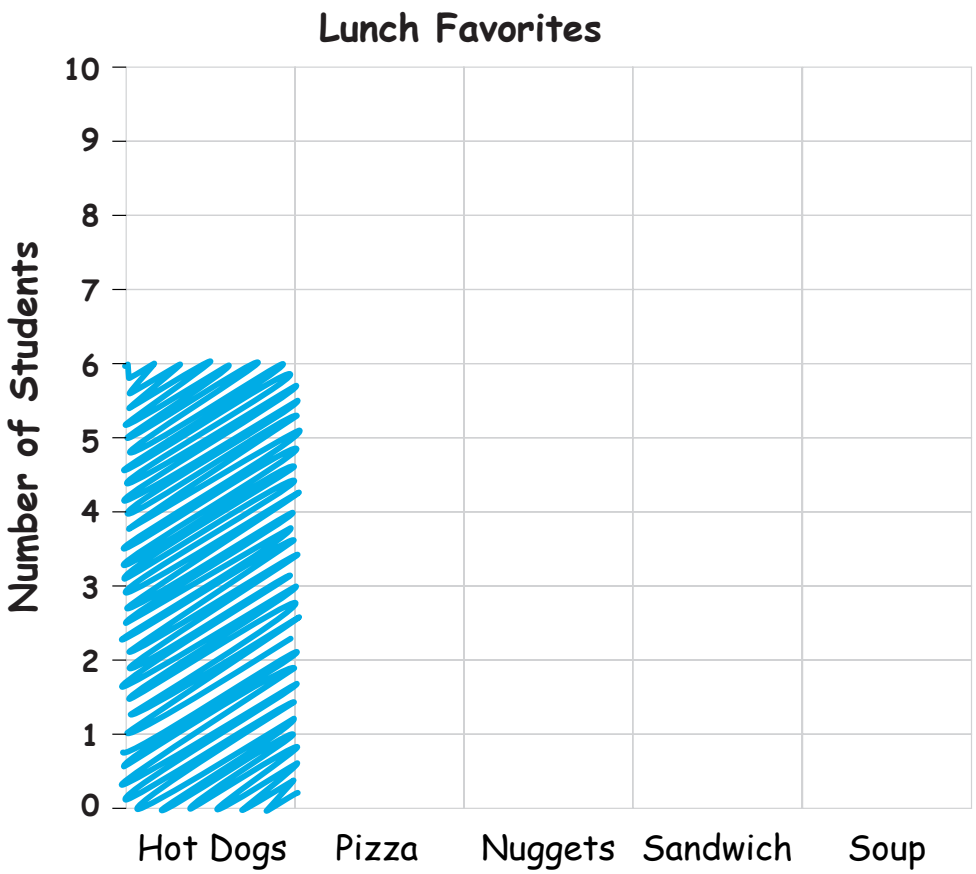

Let's analyze the data! Answer the following questions.

1. What is the title of the bar graph?

2. Which foods are the top two favorites of the city students?

3 Which lunch is the city students' least favorite?

4. Which lunch favorite is liked by 5 students?

5. How many more students like pizza than like soup?