Name: _____ Date: _____

Compare Metric Lengths

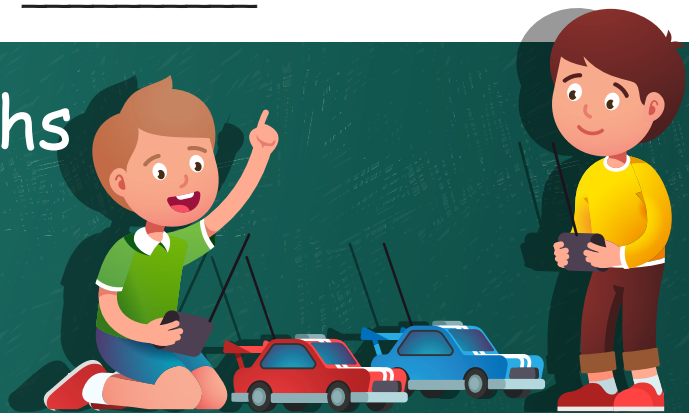

Can you compare the lengths of these toys using centimeters and meters? Record the length or height of each toy, and use subtraction to compare them.

Example:

How much longer is the trombone than the trumpet?

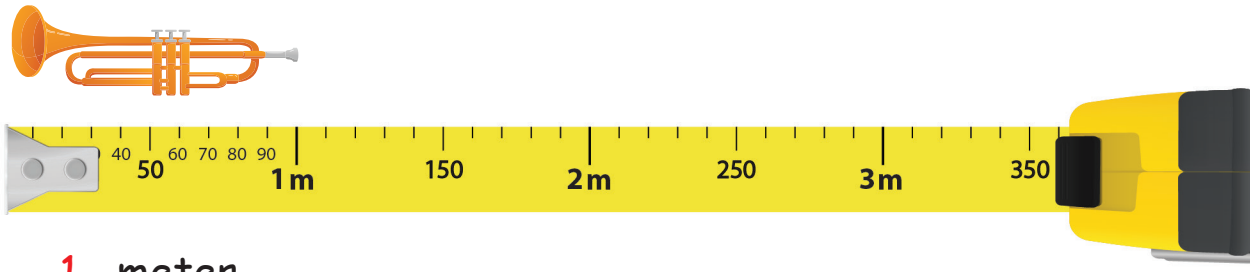

1 meter

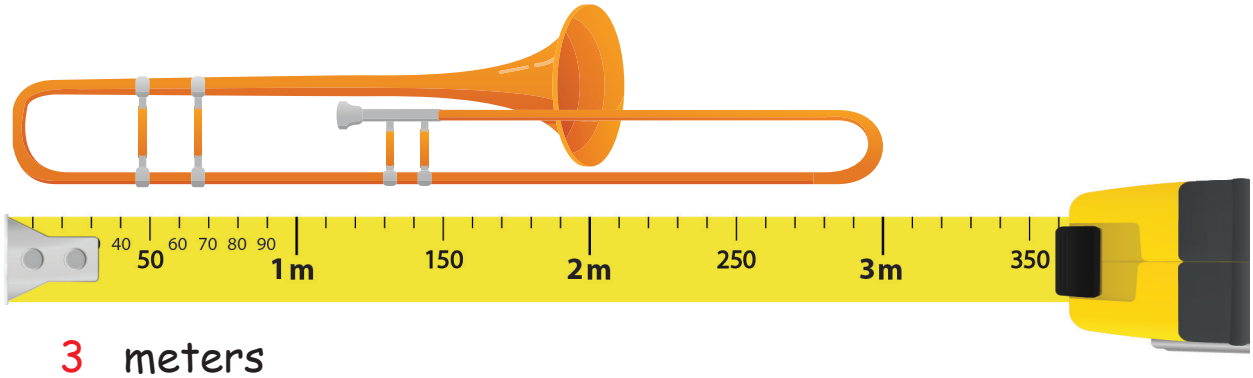

3 meters

3 - 1 = 2

The trombone is 2 meters longer than the trumpet.

Next page

1. How much longer is the hockey glove than the hockey puck?

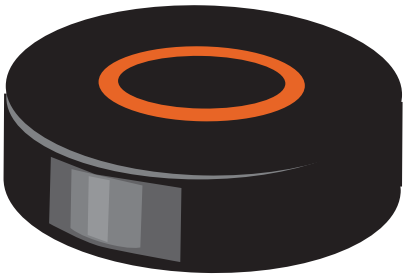

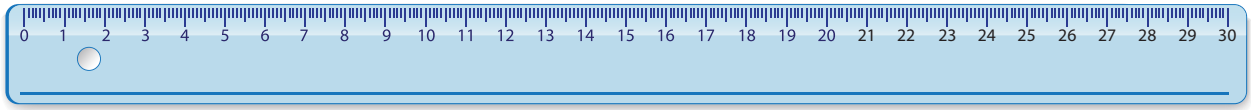

___ centimeters

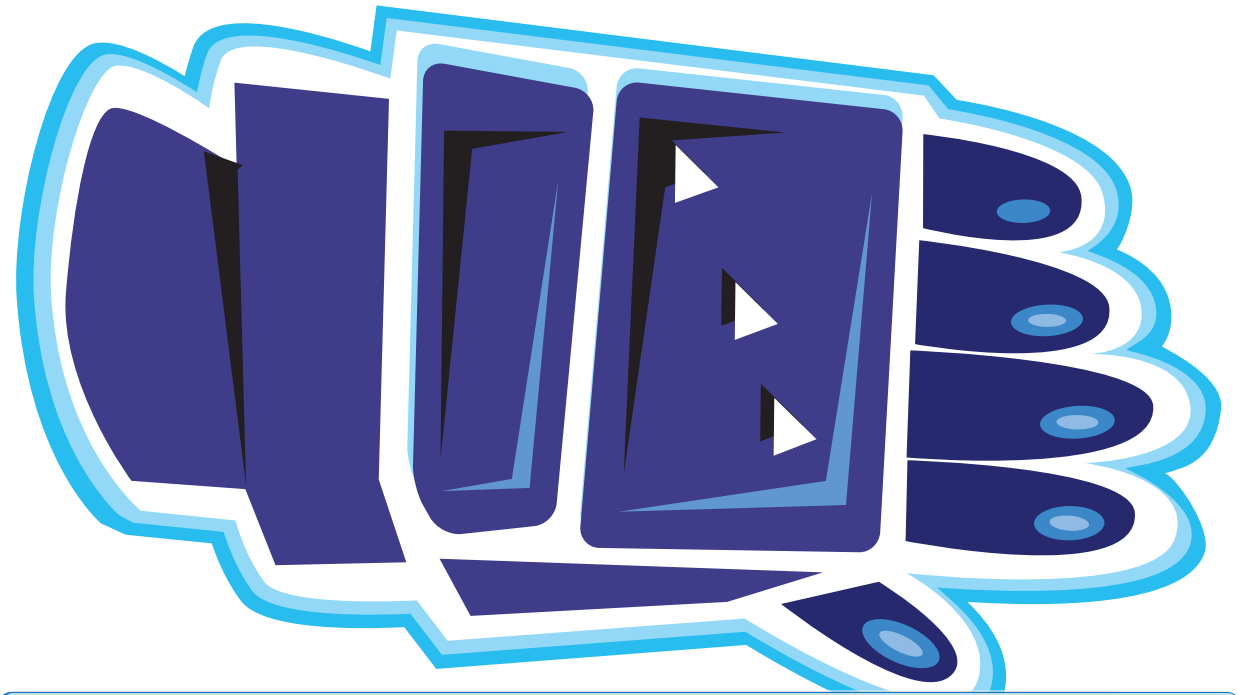

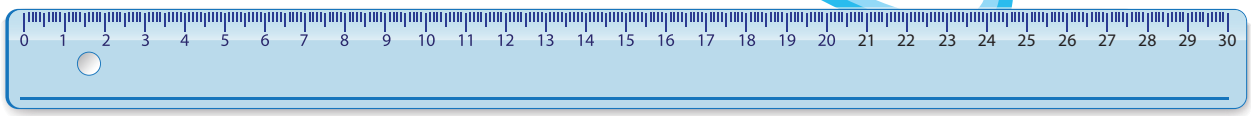

___ centimeters

___ ___ ___

The hockey glove is ___ centimeters longer than the hockey puck.

Next page

2. How much longer is the baseball bat than the baseball?

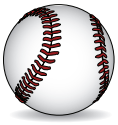

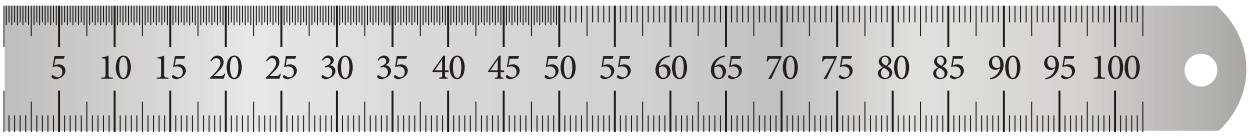

___ centimeters

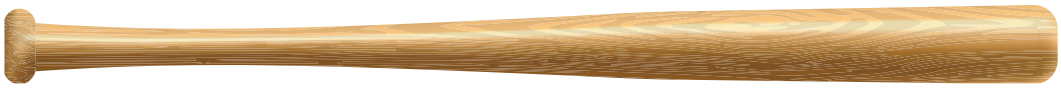

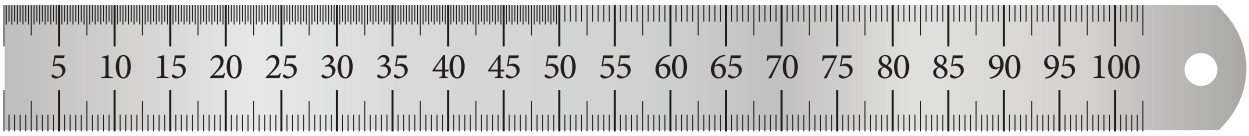

___ centimeters

___ ___ ___

The baseball bat is ____ centimeters longer than the baseball.

Next page

3.

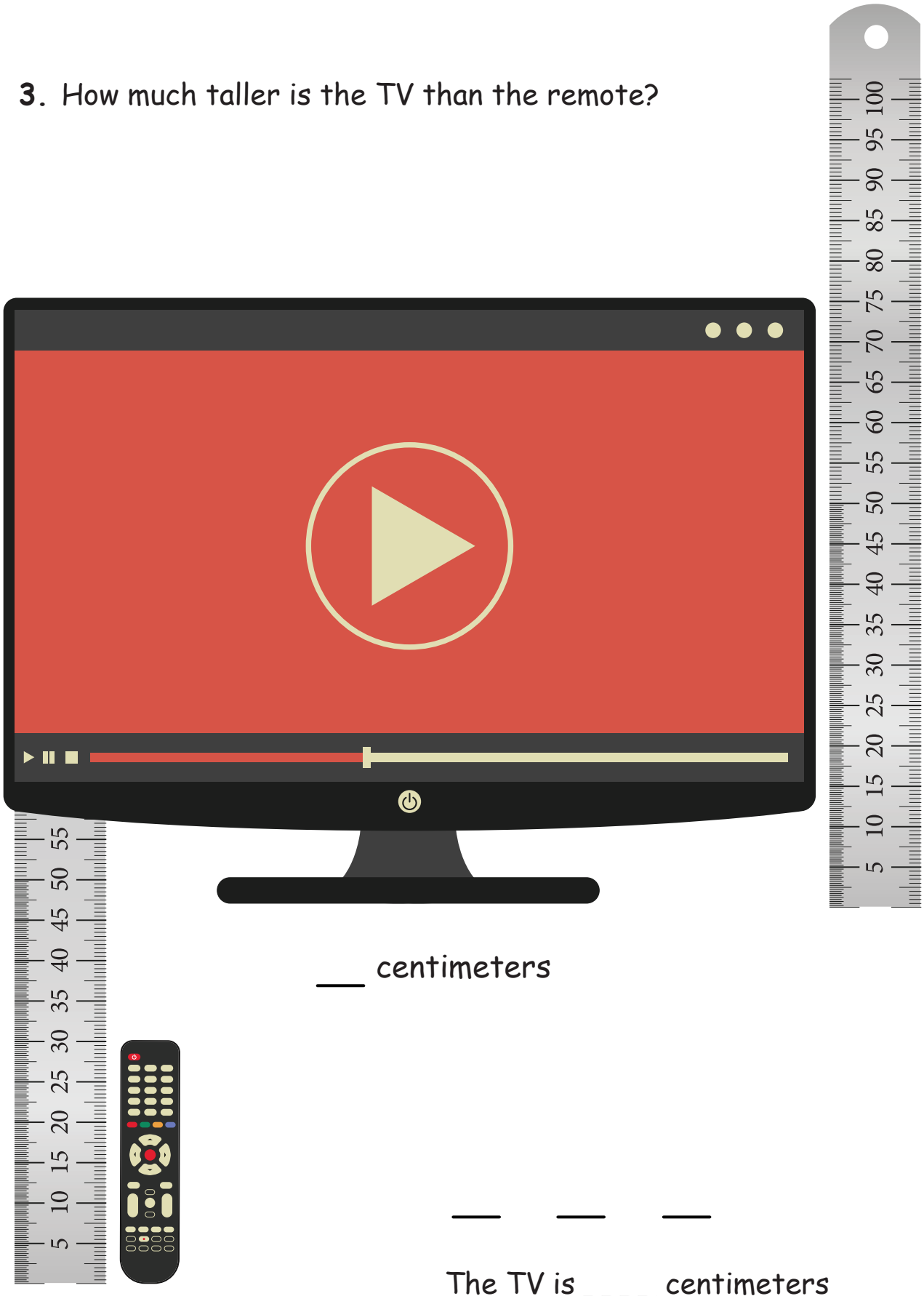

How much taller is the TV than the remote?

___ centimeters

___ centimeters

___ ___ ___

The TV is _____ centimeters taller than the remote.

Next page

3. How much taller is the gray bear than the brown bear?

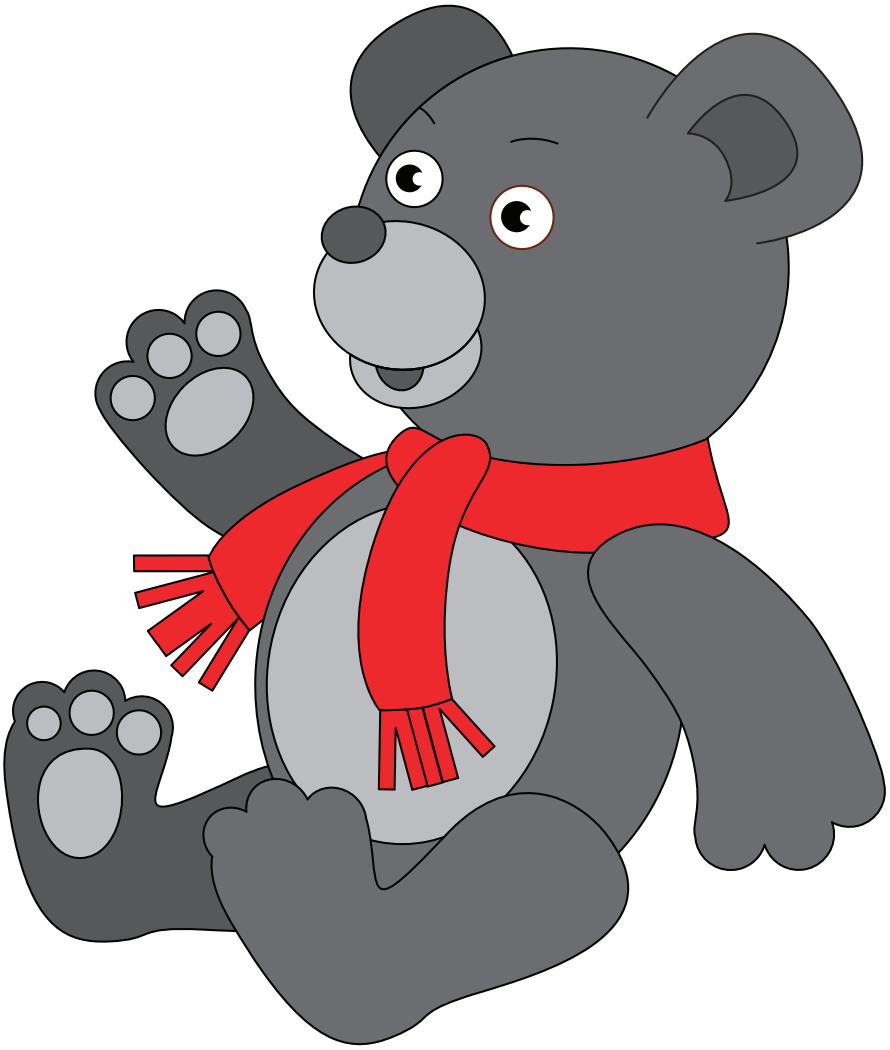

___ centimeters

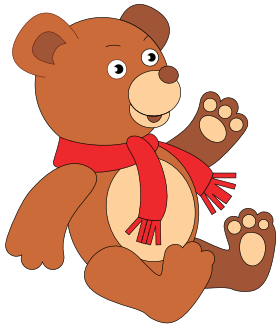

___ centimeters

___ ___ ___

The gray bear is ____ centimeters taller than the brown bear.