Name: _____ Date: _____

Compass Rose & Using Location Terms

Use what you know about cardinal directions to answer these questions.

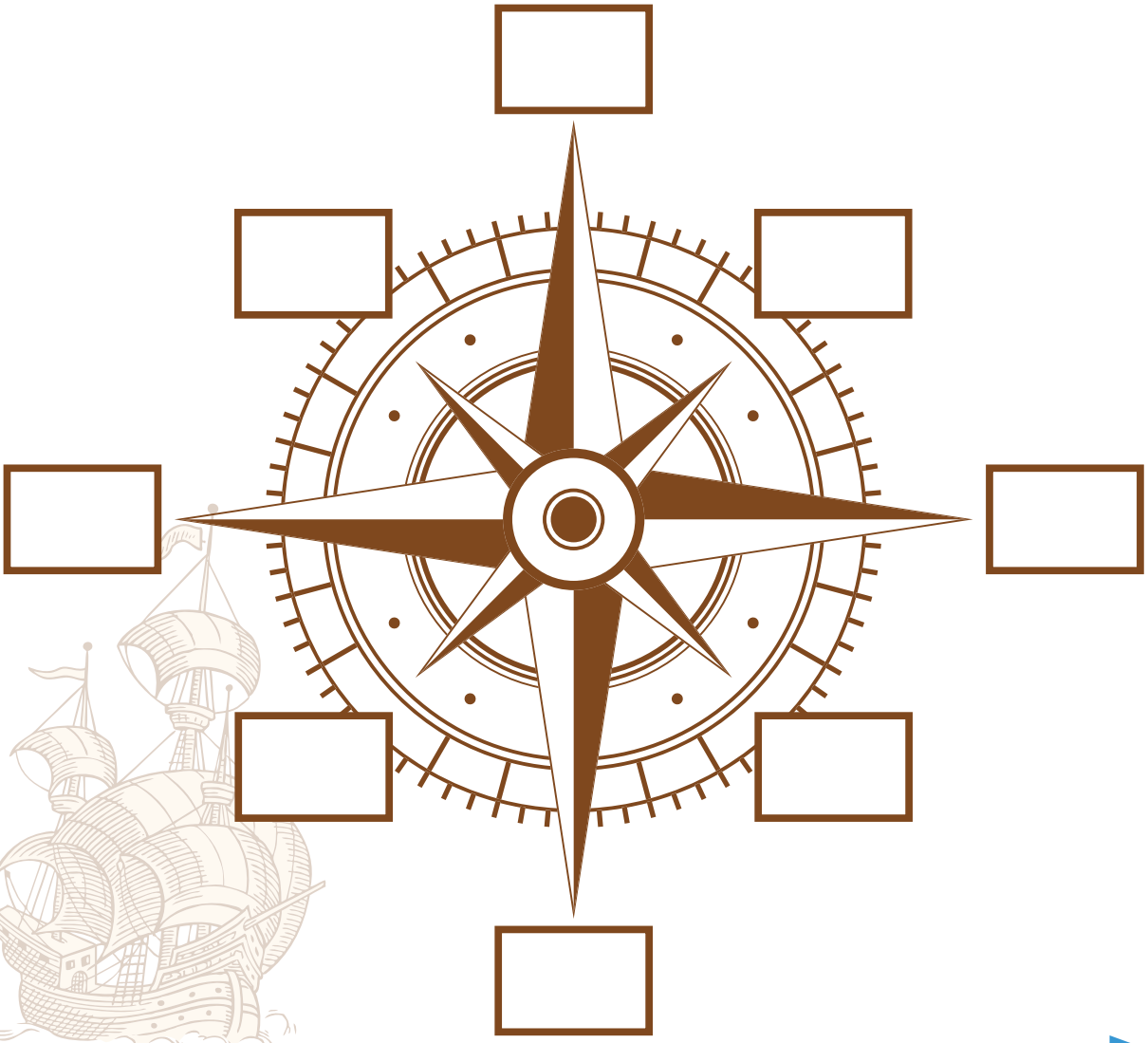

Finish the compass rose. Use the following letters:

N, S, E, W, NE, NW, SE, SW

Continue on next page.

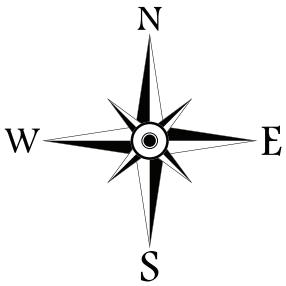

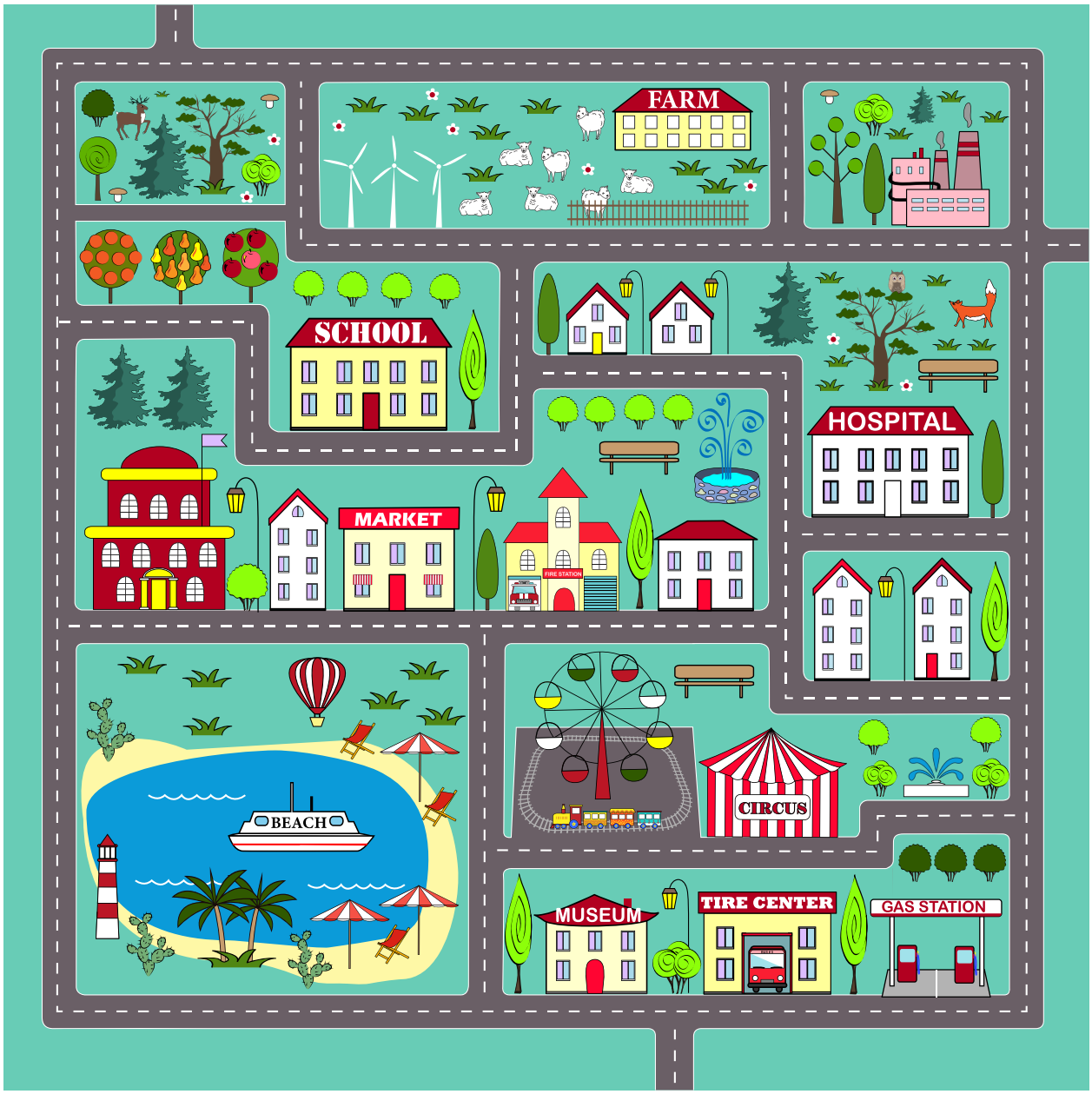

Answer the questions using the map below using the directions north, south, east, and west.

Continue on next page.

1. The hospital is _____ of the school.

2. The market is _____ of the hospital.

3. The farm is _____ of the museum.

4. The tire center is _____ of the circus.

5. The gas station is _____ of the beach.

6. The school is _____ of the market.

7. The beach is _____ of the farm.