Most or Least

Student Name: _____

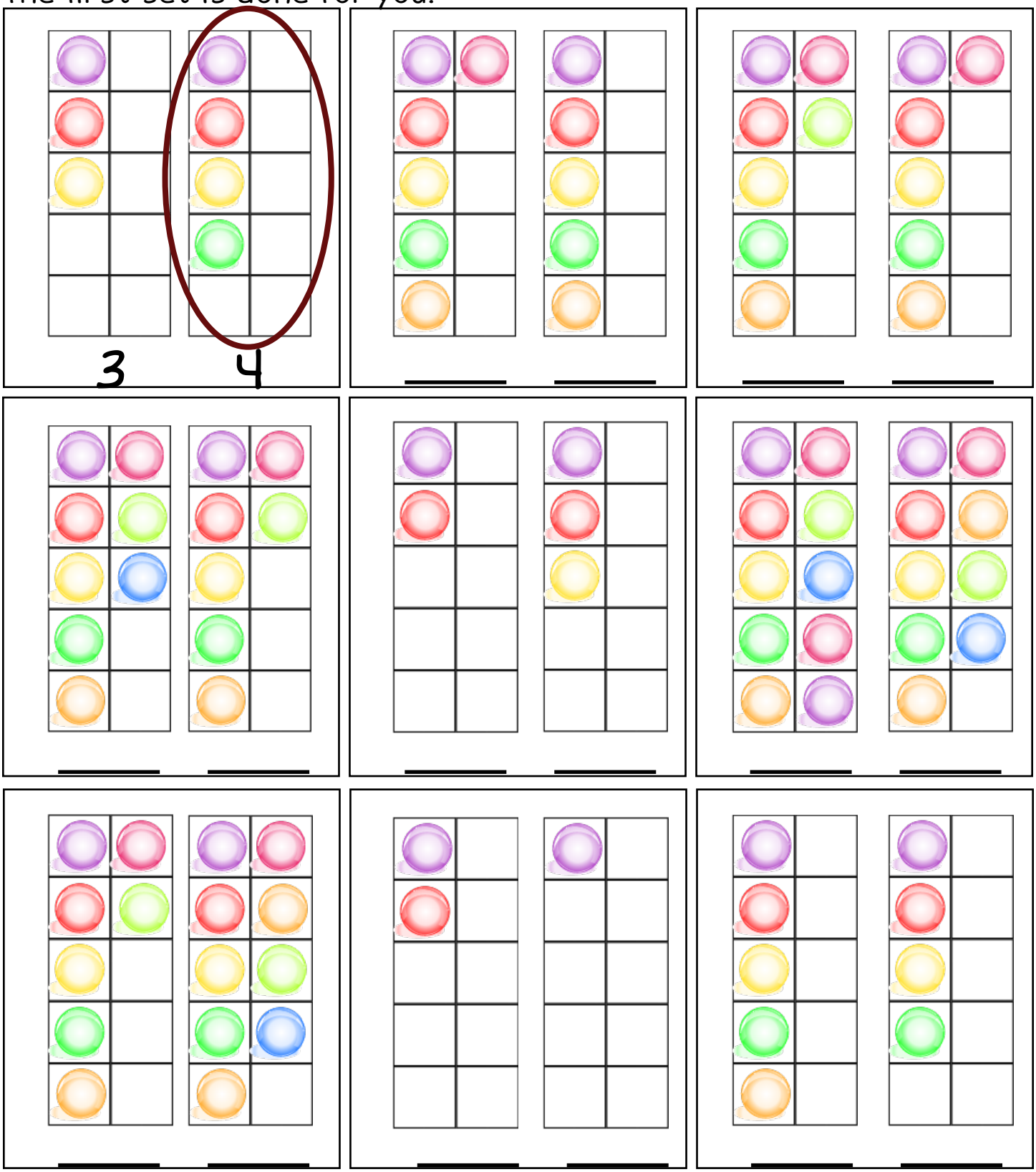

Write the number. Circle the set with the most.
The first set is done for you.

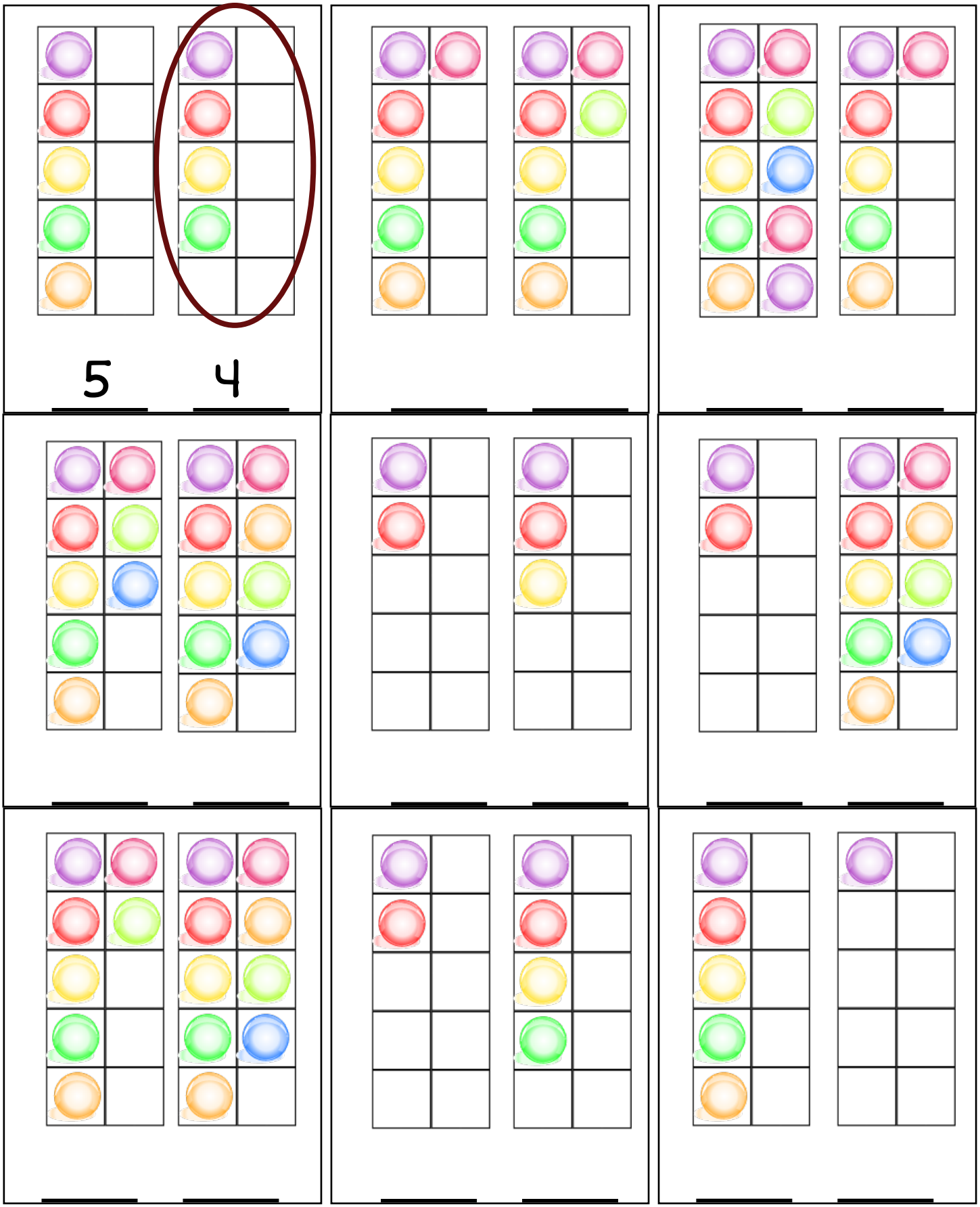

Write the number. Circle the set with the least.
The first set is done for you.