Dear Parents,

It is hard to believe that another school year has passed and that summer is here once again! Your child has worked so hard and accomplished so much, and each of us feels blessed to have been a part of his or her spiritual and educational journey this year.

At Christ Lutheran School, we do not require any summer homework, but we do encourage you to read every day with your child. This gives your child the opportunity to practice what he or she has learned throughout the school year.

Many parents often ask what else they can do to help their child stay sharp-minded during the summer months, so we've attached some helpful tips, websites, book suggestions, math games, and literacy activities.

Reading

- ❑ https://www.getepic.com/ This is like Netflix for books! Thousands of books are available online and sometimes during the summer, you may sign up for free monthly access.
- ❑ When your child is listening to a story being read to them, check in with them about their comprehension. Ask questions such as:
    - ❑ Who are the characters?
    - ❑ What is the setting of the story?
    - ❑ What is the problem in the story?
    - ❑ How does the problem get fixed?
- ❑ Here are some read aloud suggestions:
    - ❑ And Then Comes Summer
    - ❑ On The First Day of Summer Vacation
    - ❑ Froggy Learns to Swim
    - ❑ Day at the Beach
    - ❑ Llama Llama Learns to Swim
    - ❑ Summer Days and Nights
    - ❑ The Rules of Summer
    - ❑ I See Summer
    - ❑ Summer Fun

- ❑ Sandcastle that Lola Built
- ❑ To The Beach
- ❑ Commotion in the Ocean
- ❑ Somewhere in the Ocean
- ❑ Jules vs. the Ocean
- ❑ Bats at the Beach

Once your child is reading more independently, that doesn't mean he/she is always understanding. Here are two different resources that list questions you can ask your child to determine if they are comprehending the text:
https://www.scholastic.com/worldofpossible/sites/default/files/PamAllyn_20_Questions_to_Get_Kids_Talking_About_Books.pdf

https://www.scholastic.com/parents/books-and-reading/raise-a-reader-blog/5-new-questions-to-ask-kids-about-books.html

Reading Programs
Homer (grades K-2)
www.learnwithhomer.com
Public Library Literacy Activities
www.phoenixpubliclibrary.com/kids
www.maricopacountyreads.org

Math
Math is often a use it, or lose it academic area. We would encourage weekly math fact practice (addition, addition with doubles, subtraction) using a deck of cards, or App games. With a deck of cards, you can play Addition or Subtraction War. Deal out all the cards and each player flips over two cards from their deck. Add or subtract. Whoever has the greatest sum or product keeps all the cards. Whoever has the most cards in the end, wins!
Here are some sites that review math topics, too.

Coolmath http://www.coolmath-games.com/

ABCya website http://www.abcya.com

Prodigy https://www.prodigygame.com/main-en/parents

Splash Math www.splashlearn.com

Math facts www.sumdog.com

Workbook Options
These can be completed with a babysitter, a parent, done during quiet time or on the go if you're traveling. All can be purchased on Amazon, but the websites tell more about each.

Summer Learning Head Start
https://www.lumoslearning.com/llwp/parents/summer-learning-headstart-book.html

Bridge Book Series ("bridges" gap between grade levels)
https://www.summerbridgeactivities.org/

Handwriting Without Tears (letter formation and writing practice)
★ Can also be found on Amazon
www.lwtears.com

We look forward to seeing your child continue to learn at home this summer. It will ease the transition back to school and help him/her maintain the pace of CLS. We wish your family a very safe, relaxing, and fun-filled summer. May God's blessings be with you as you enjoy memorable times together over the next couple months. See you in August!

Blessings,
The Kindergarten Team

Whoo's ready for 1st grade?

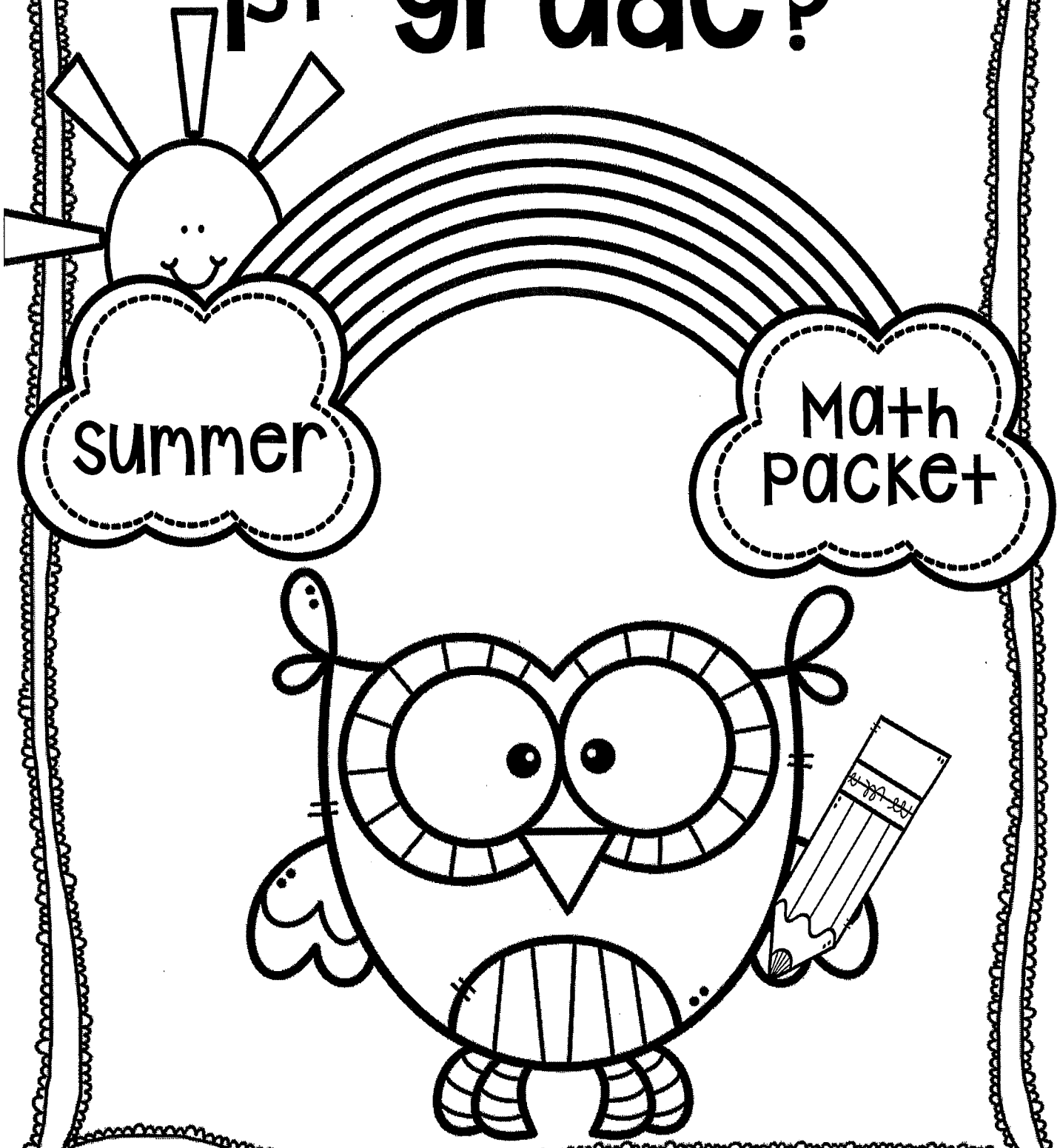

name: _____

Close Read

Math Word Problems

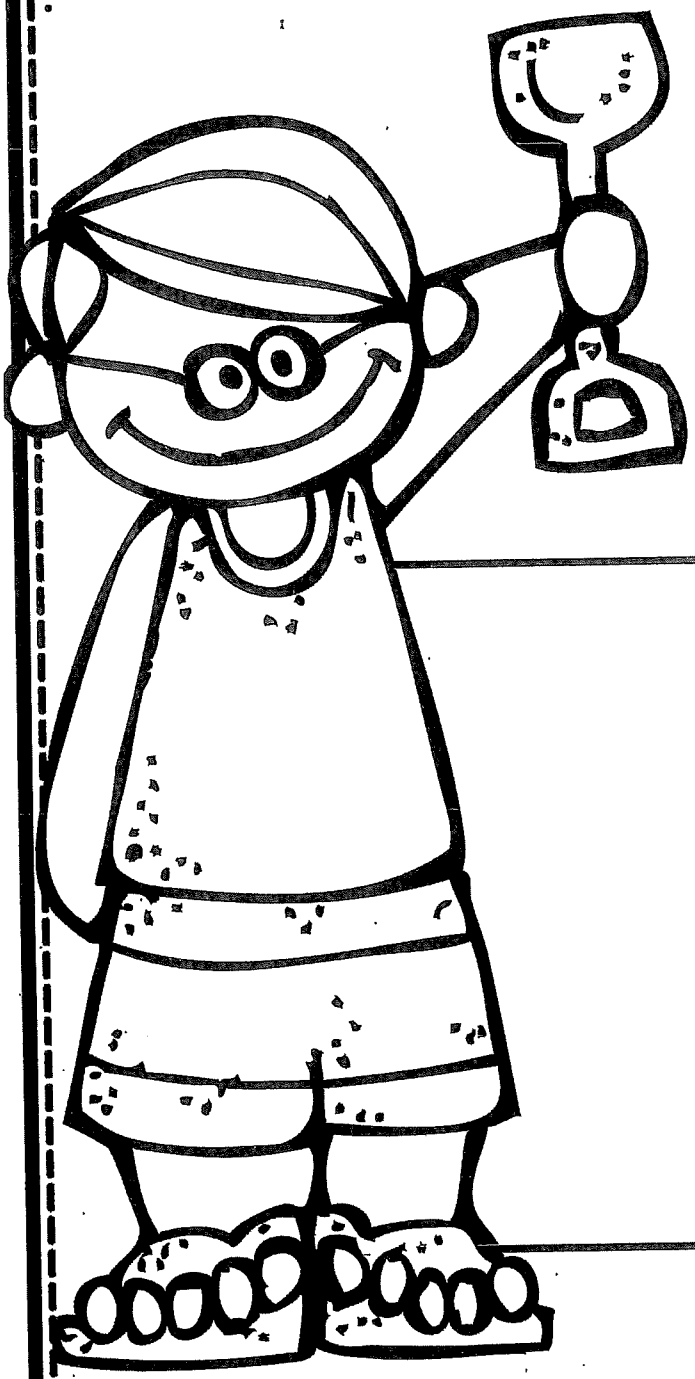

Mike found 8 sea shells. He gave 2 to his mom. He counts how many he has left. How many more sea shells remain?

Show your work!

pink — Highlight numbers pink

Yellow — Highlight important words Yellow

blue — Highlight the question blue

Addition Words

in all
join
both
total
combined
plus
all together

Subtraction Words

how many more
difference
less than
left
remain
take away

name: _____

icecream addition

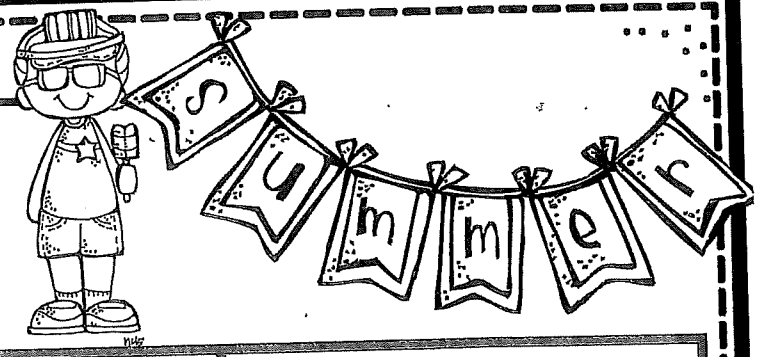

1 3 + 5 _____	2 2 + 2 _____	4 1 + 3 _____
7 1 + 1 _____	2 4 + 1 _____	5 2 + 1 _____
0 2 + 1 _____	4 4 + 2 _____	6 1 + 2 _____

name: _____

Beach Ball Bonanza

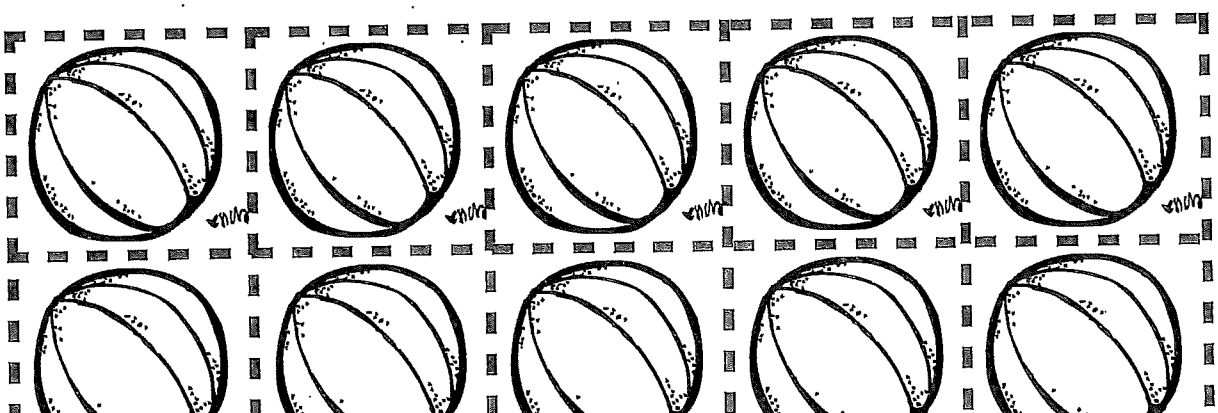

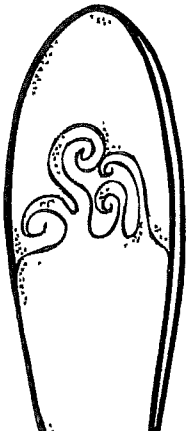

Directions: Use the beach ball counters to solve the subtraction sentences.

9-4= ___	6-3= ___
5-4= ___	9-5= ___
4-1= ___	8-6= ___
7-2= ___	2-2= ___
1-0= ___	3-1= ___

name: _____

FLIP FLOP

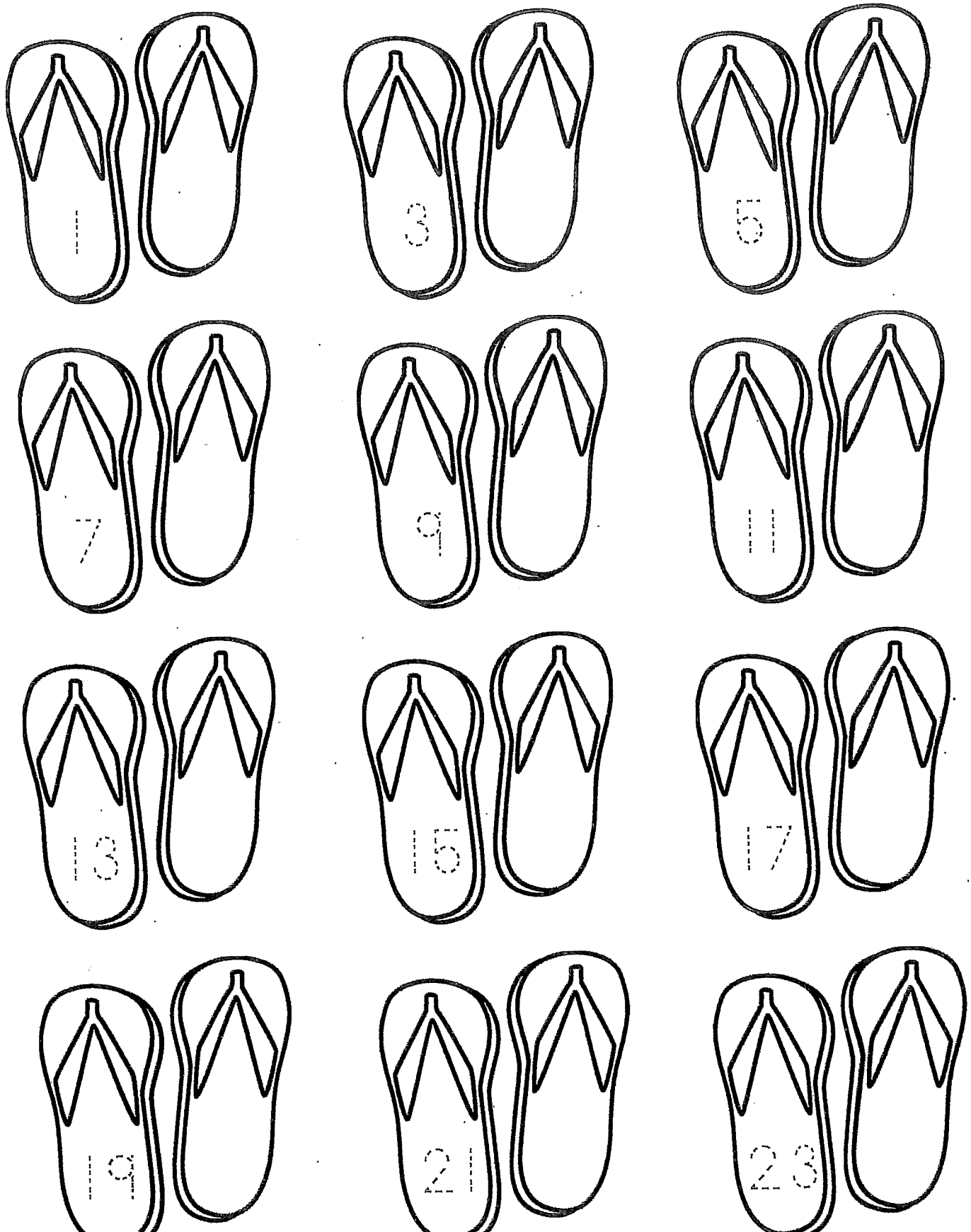

numbers 1-24

Trace the odd numbers and fill in the missing numbers on the flip flops as you count by 2's

name: _____

SURFIN' TEN

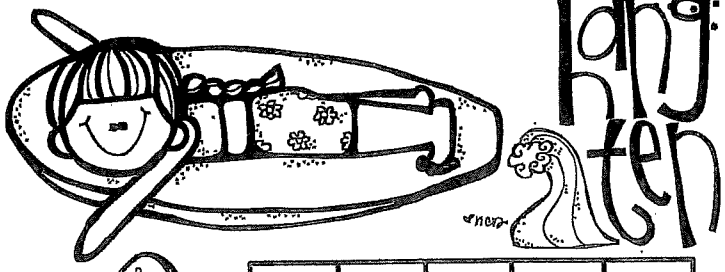

Directions: color the tens frame to represent the numbers. .

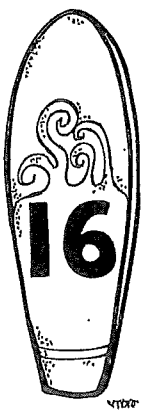

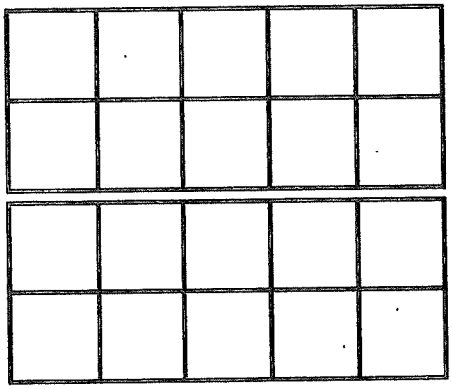

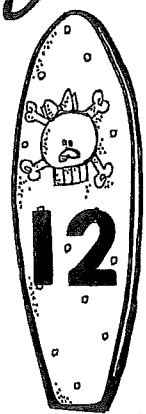

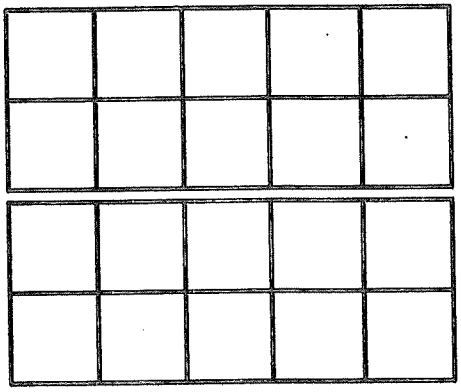

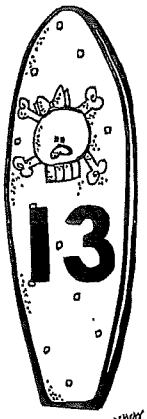

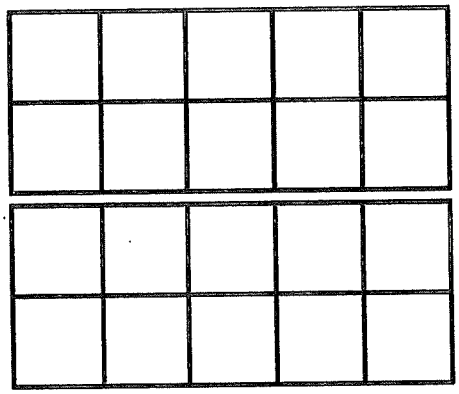

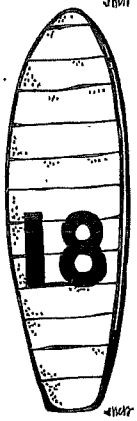

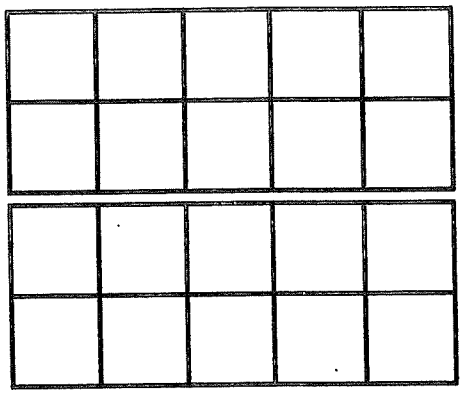

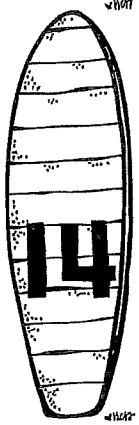

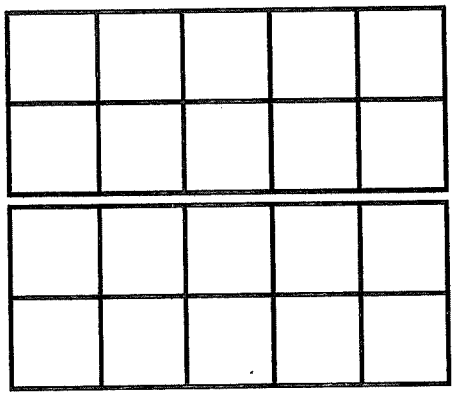

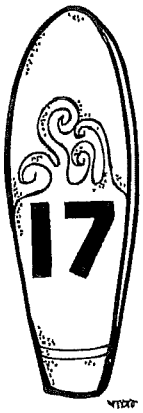

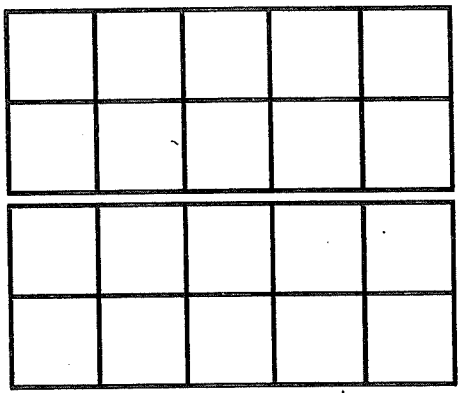

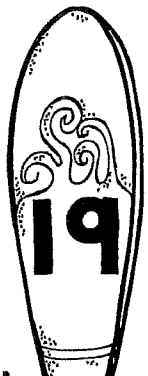

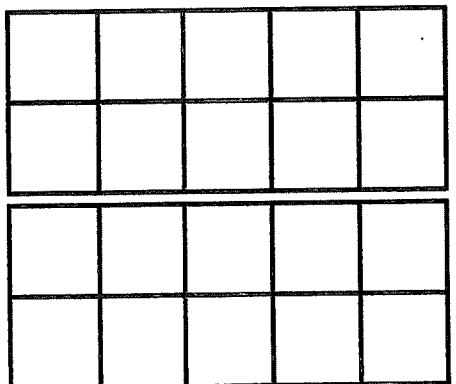

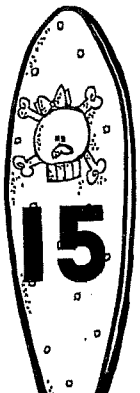

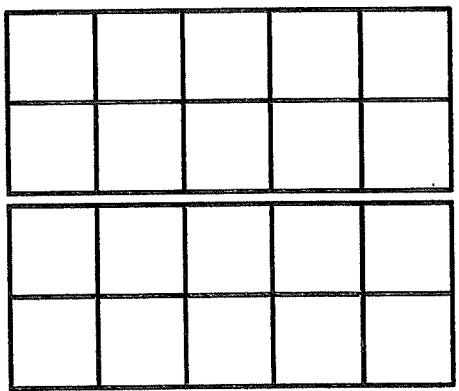

name: _____

icecream addition

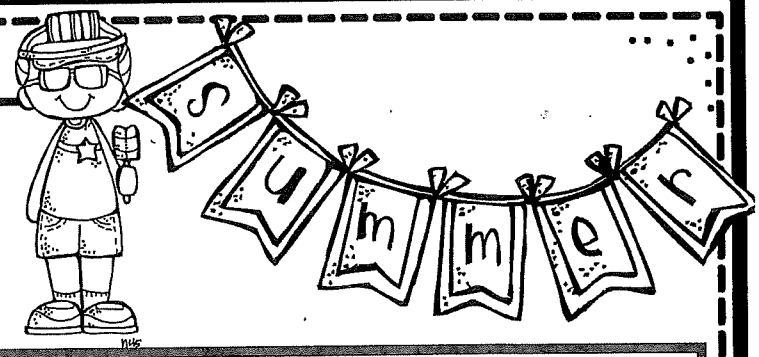

1 3 + 5 _____	2 2 + 2 _____	4 1 + 3 _____
7 1 + 1 _____	2 4 + 1 _____	5 2 + 1 _____
0 2 + 1 _____	4 4 + 2 _____	6 1 + 2 _____

name: _____

SUMMER subtraction

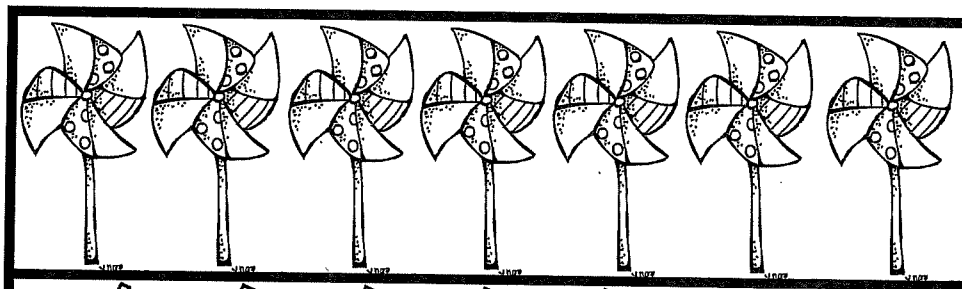

7-2= _____

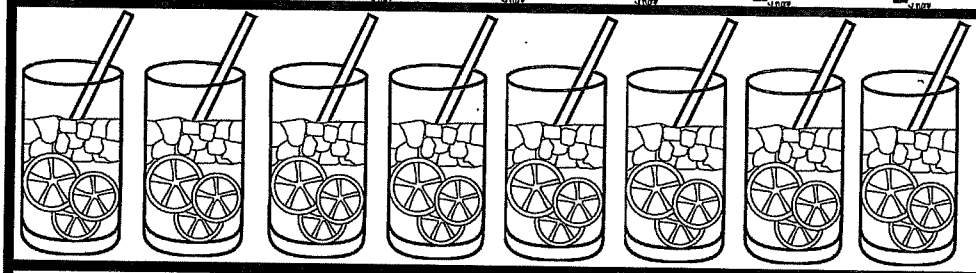

8-4= _____

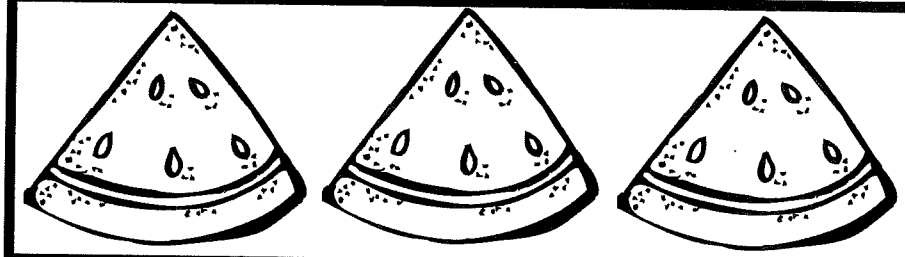

3-1= _____

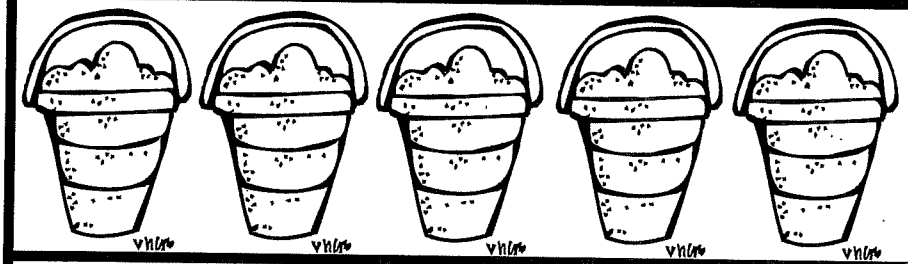

5-3= _____

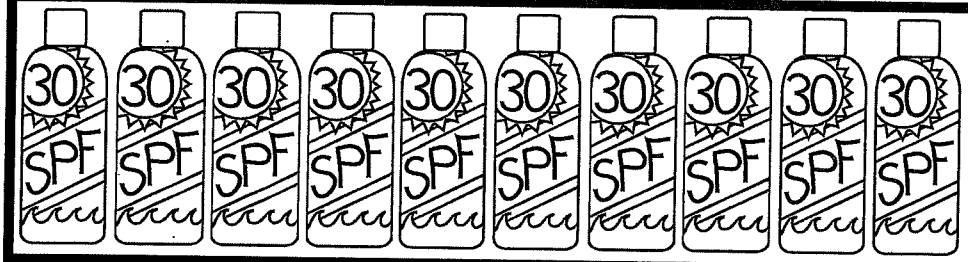

10-6= _____

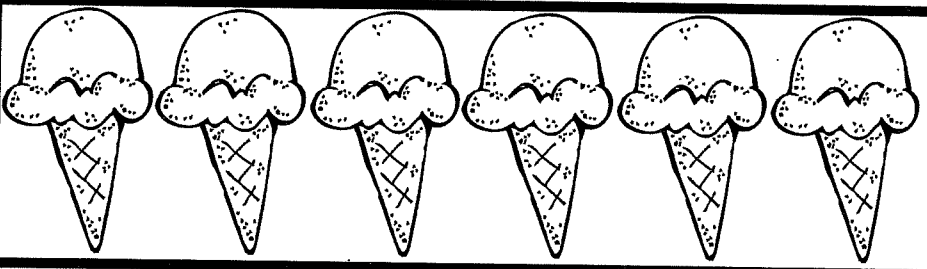

6-5= _____

name: _____

Beach Ball Bonanza

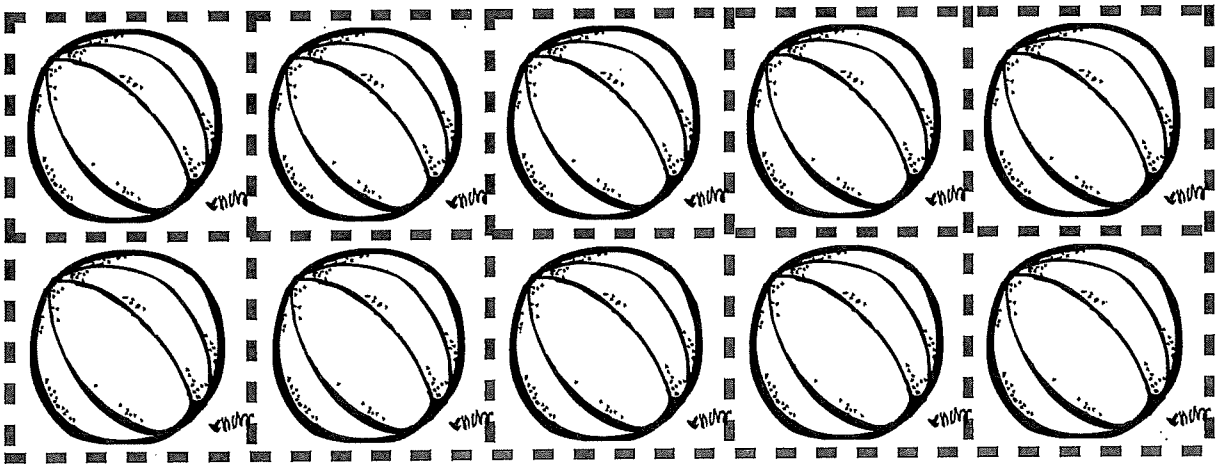

Directions: Use the beach ball counters to solve the subtraction sentences.

9-4= ___	6-3= ___
5-4= ___	9-5= ___
4-1= ___	8-6= ___
7-2= ___	2-2= ___
1-0= ___	3-1= ___

name: _____

SURFIN' TEN

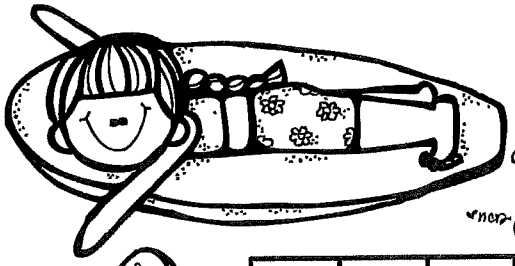

hang ten

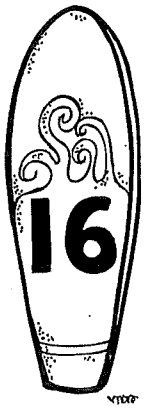

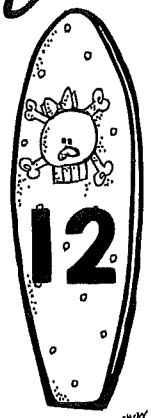

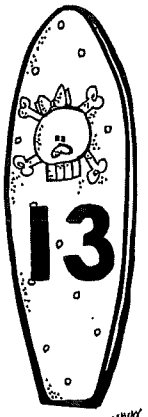

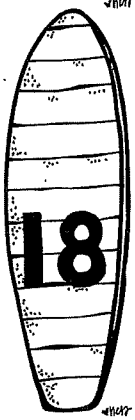

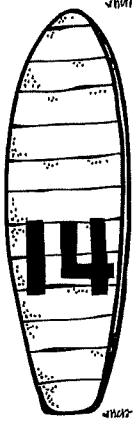

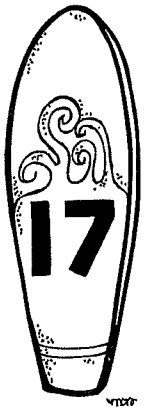

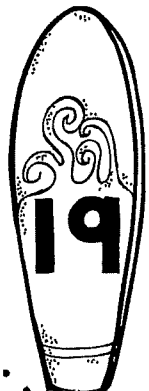

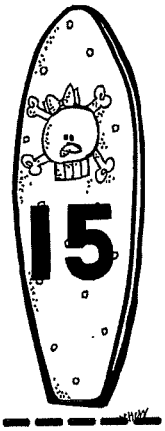

Directions: color the tens frame to represent the numbers. .

name: _____

100's Chart

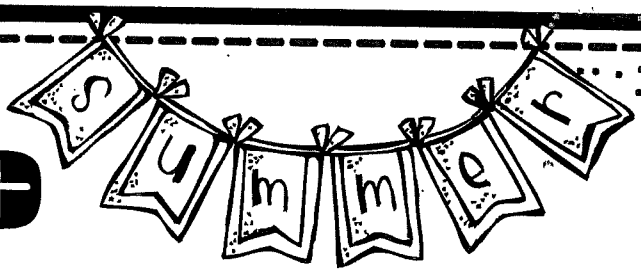

1	2	3		5	6	7		9	10
11		13	14		16	17	18		20
21	22		24	25		27	28	29	
31		33	34		36		38	39	40
	42	43		45		47		49	50
51		53		55		57	58		
61	62		64		66	67		69	70
	72	73		75	76		78	79	
81	82		84		86	87		89	90
91		93		95		97	98	99	

name: _____ SUMMER Shapes!

2D Shapes	3D Shapes

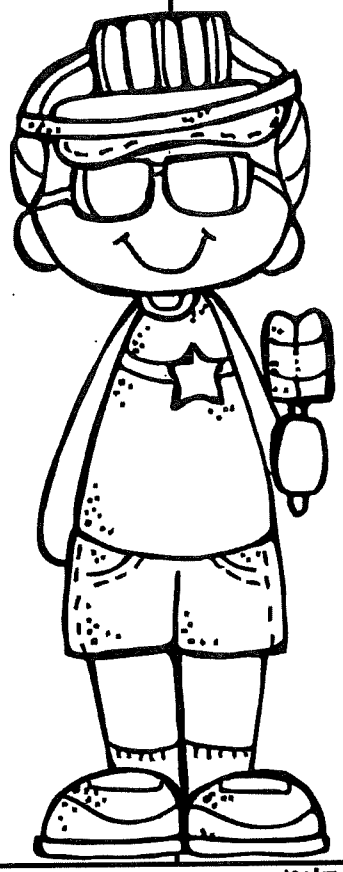

n45 Happy Little Kindergarten

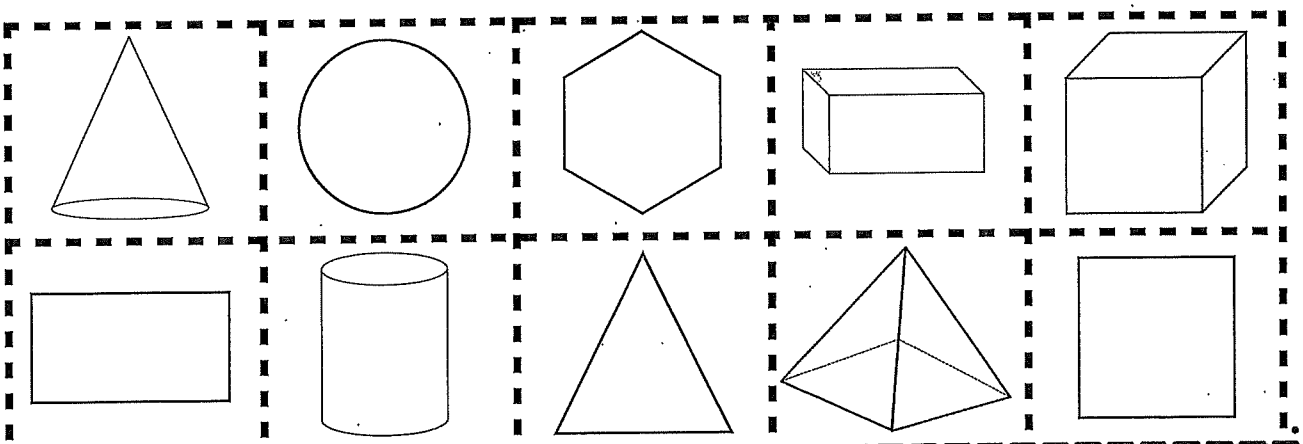

name: _____

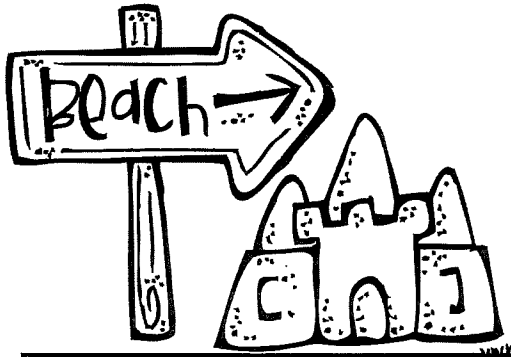

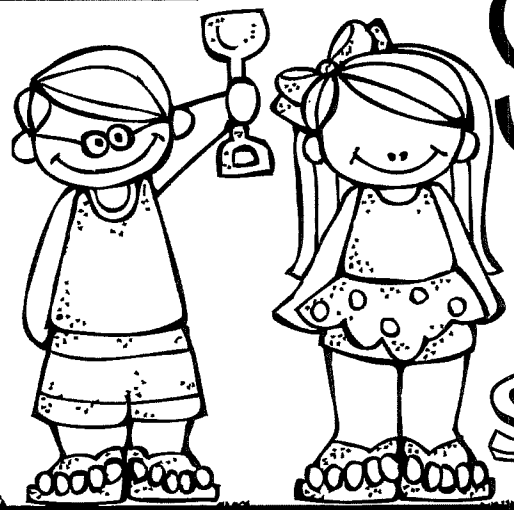

Directions: Use the spinner to complete the math sentences.

SURFS UP! SIGNS

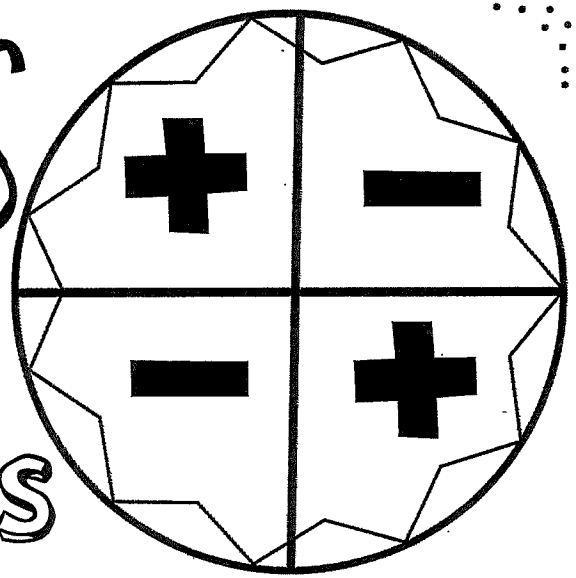

5 ___ 4 = ___ 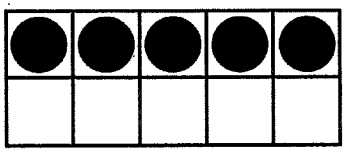	10 ___ 0 = ___ 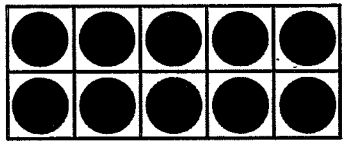
8 ___ 1 = ___ 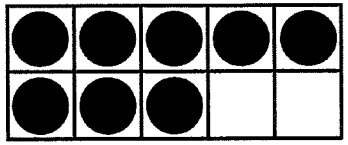	3 ___ 2 = ___ 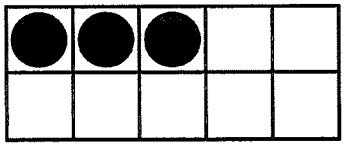
4 ___ 4 = ___ 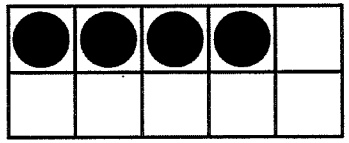	1 ___ 1 = ___ 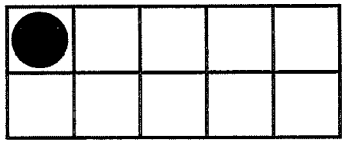
6 ___ 3 = ___ 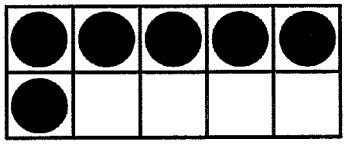	9 ___ 1 = ___ 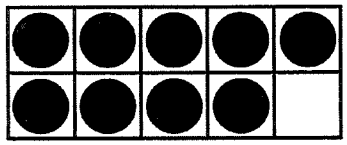
2 ___ 1 = ___ 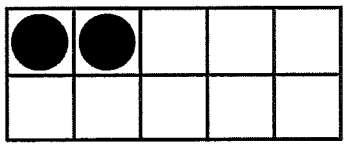	7 ___ 2 = ___ 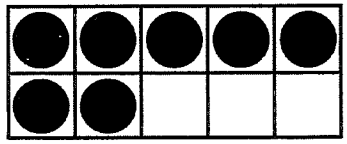

Happy Kindergarten

name: _____

Flip Flop

Addition

Directions: Add polkadots to each flip flop to represent and solve the addition sentence.

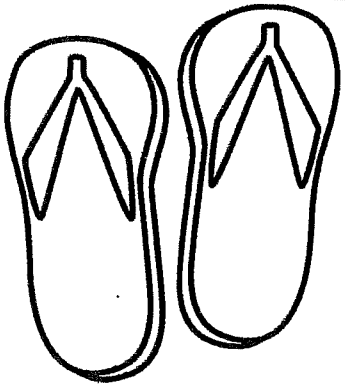

3+2= ____

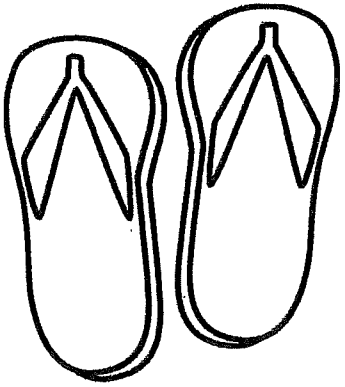

5+4= ____

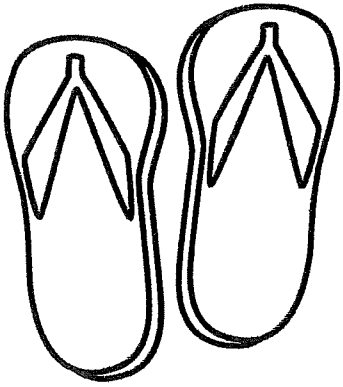

5+2= ____

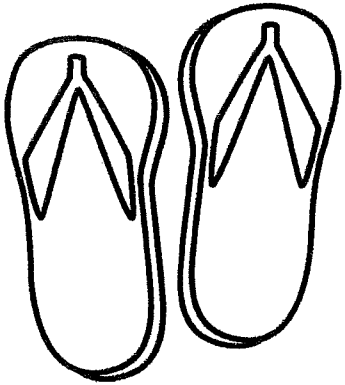

4+4= ____

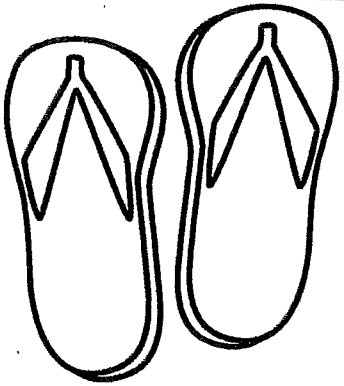

9+1= ____

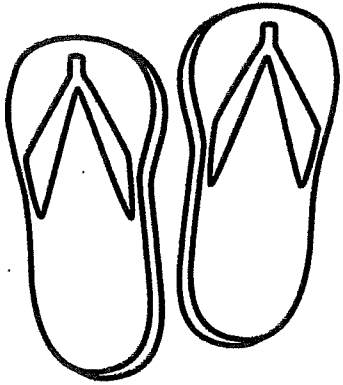

0+7= ____

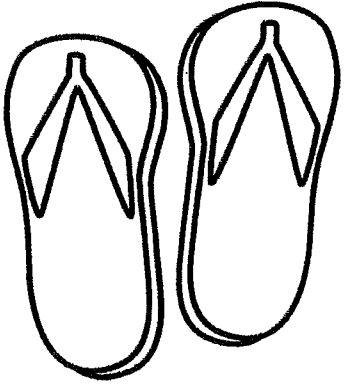

8+1= ____

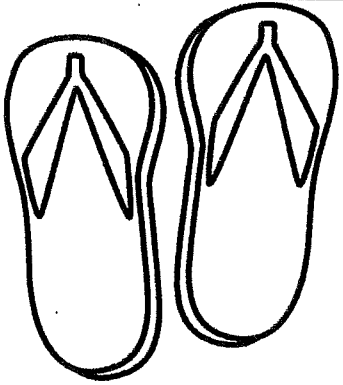

6+3= ____

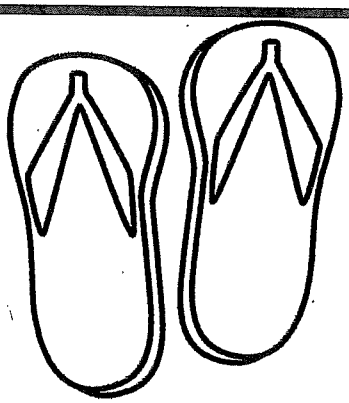

2+2= ____

Name_____

Time by the Hour and Half Hour

Directions: Write the times under each clock.
Color a flower that matches the time.

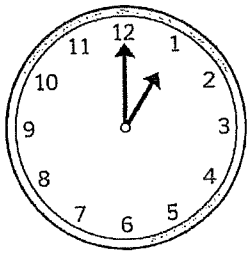

:_____

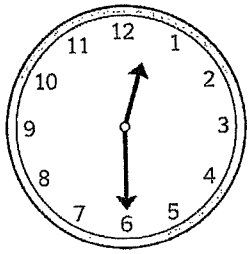

:_____

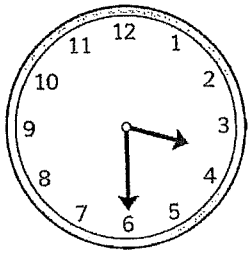

:_____

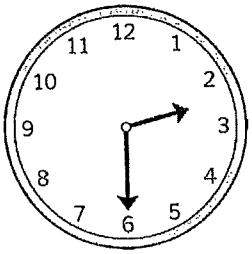

:_____

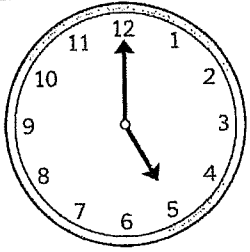

:_____

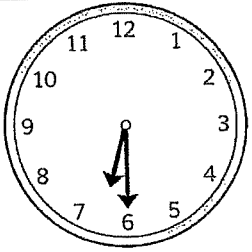

:_____

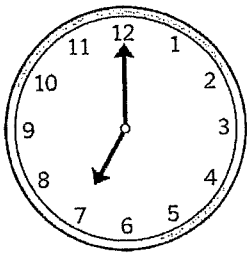

:_____

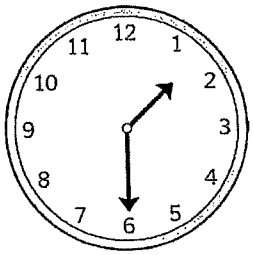

:_____

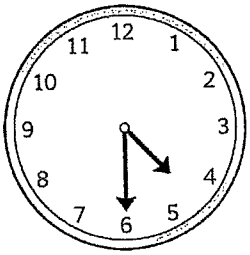

:_____

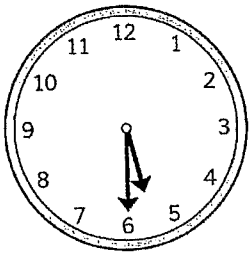

:_____

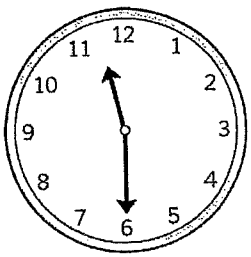

:_____

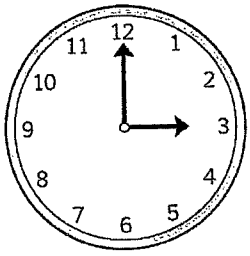

:_____

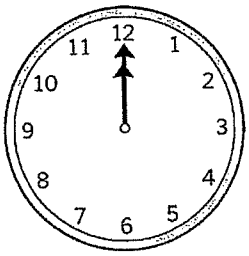

:_____

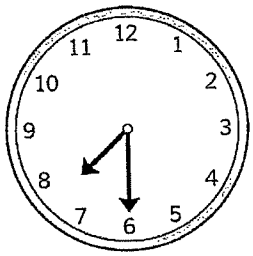

:_____

2:30	12:00	5:30
5:00	1:00	7:00
12:30	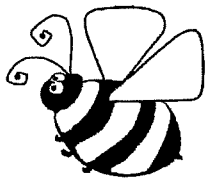	11:30
4:30	6:30	3:30
1:30	3:00	7:30

© Annie Moffatt @ The Moffatt Girls 2

Name _____

Time to the Half Hour

Color the correct time shown on the clock.

1.

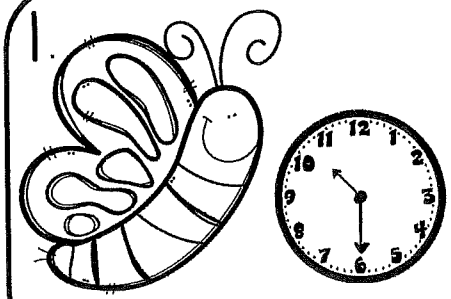

9:30

10:30

12:30

2.

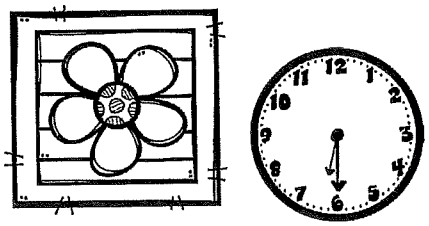

12:30

6:30

9:30

3.

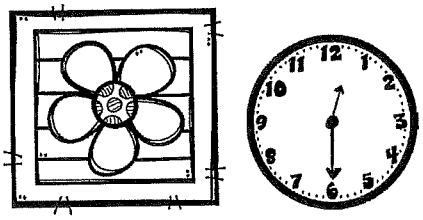

12:30

1:30

6:30

4.

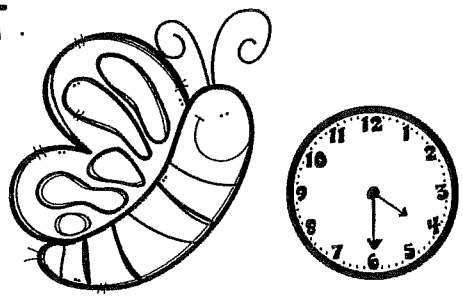

4:30

3:30

1:30

5.

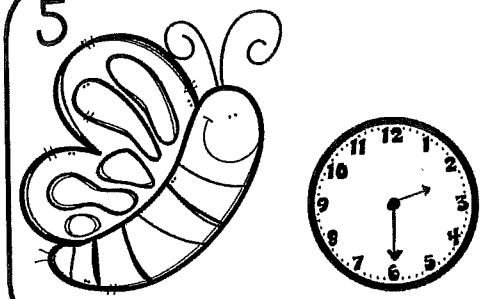

3:30

2:30

11:30

6.

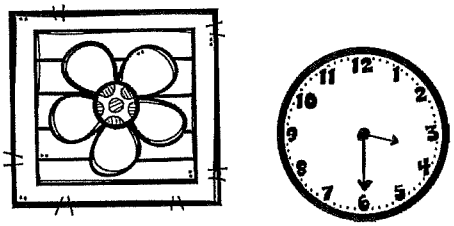

6:30

4:30

3:30

7.

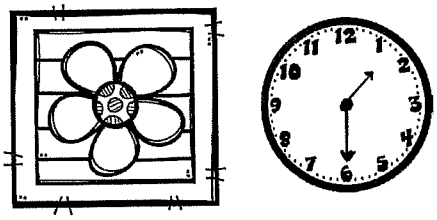

2:30

1:30

10:30

8.

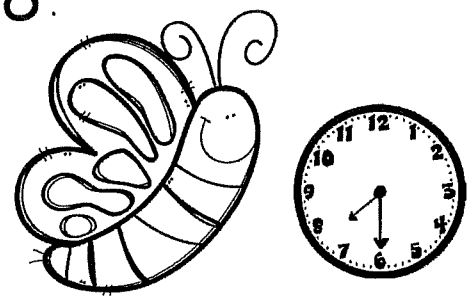

8:30

7:30

6:30

9.

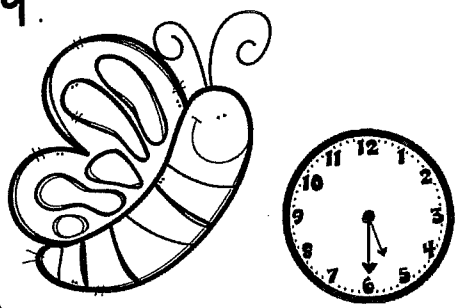

7:30

9:30

5:30

10.

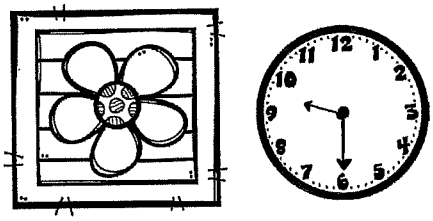

6:30

8:30

9:30

Name _____

FIND the DIMES and the PENNIES

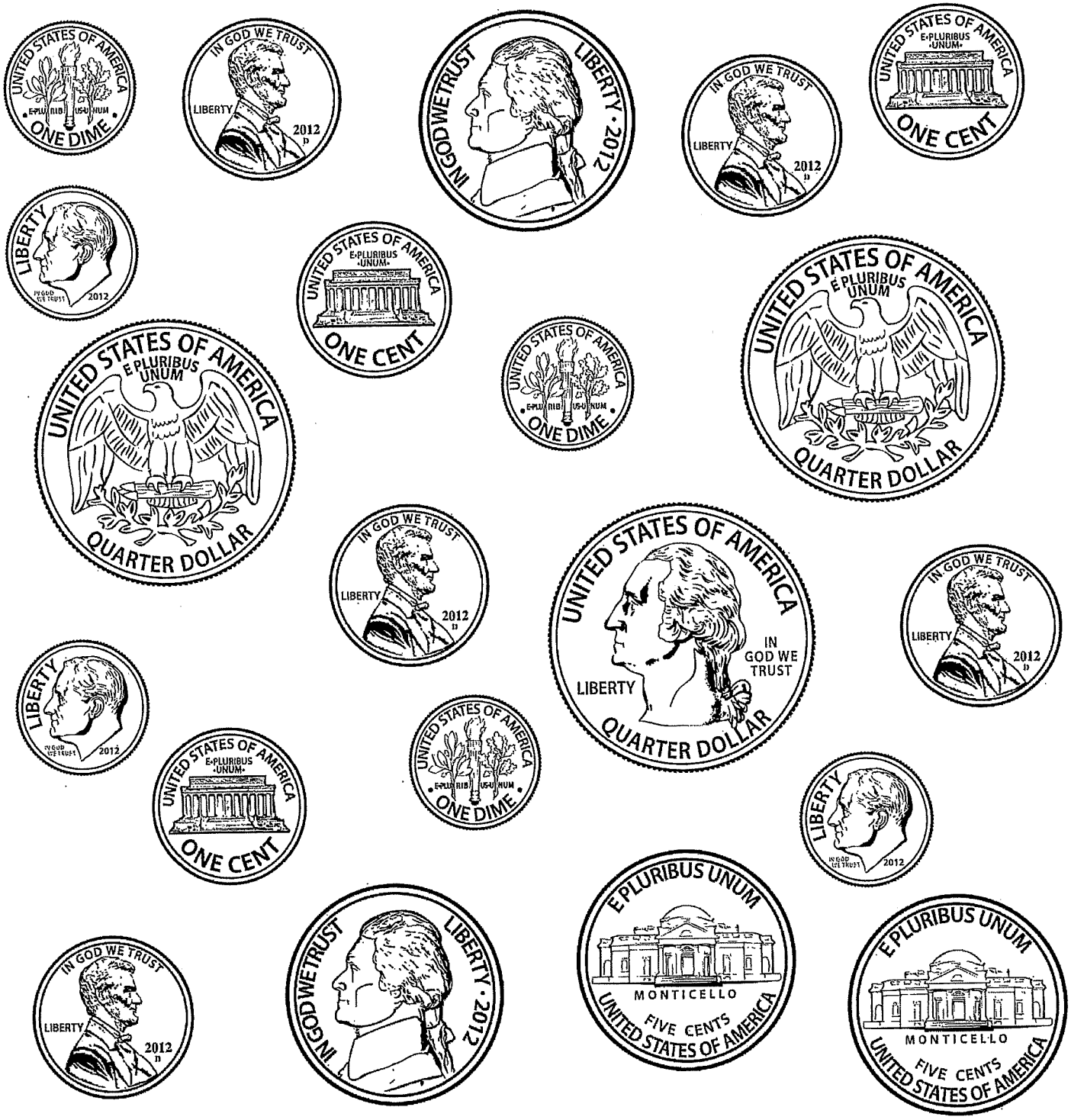

Color all the dimes blue. Color all the pennies orange.

How many dimes did you find? _____

How many pennies did you find? _____

Name _____

FIND the NICKELS and the QUARTERS

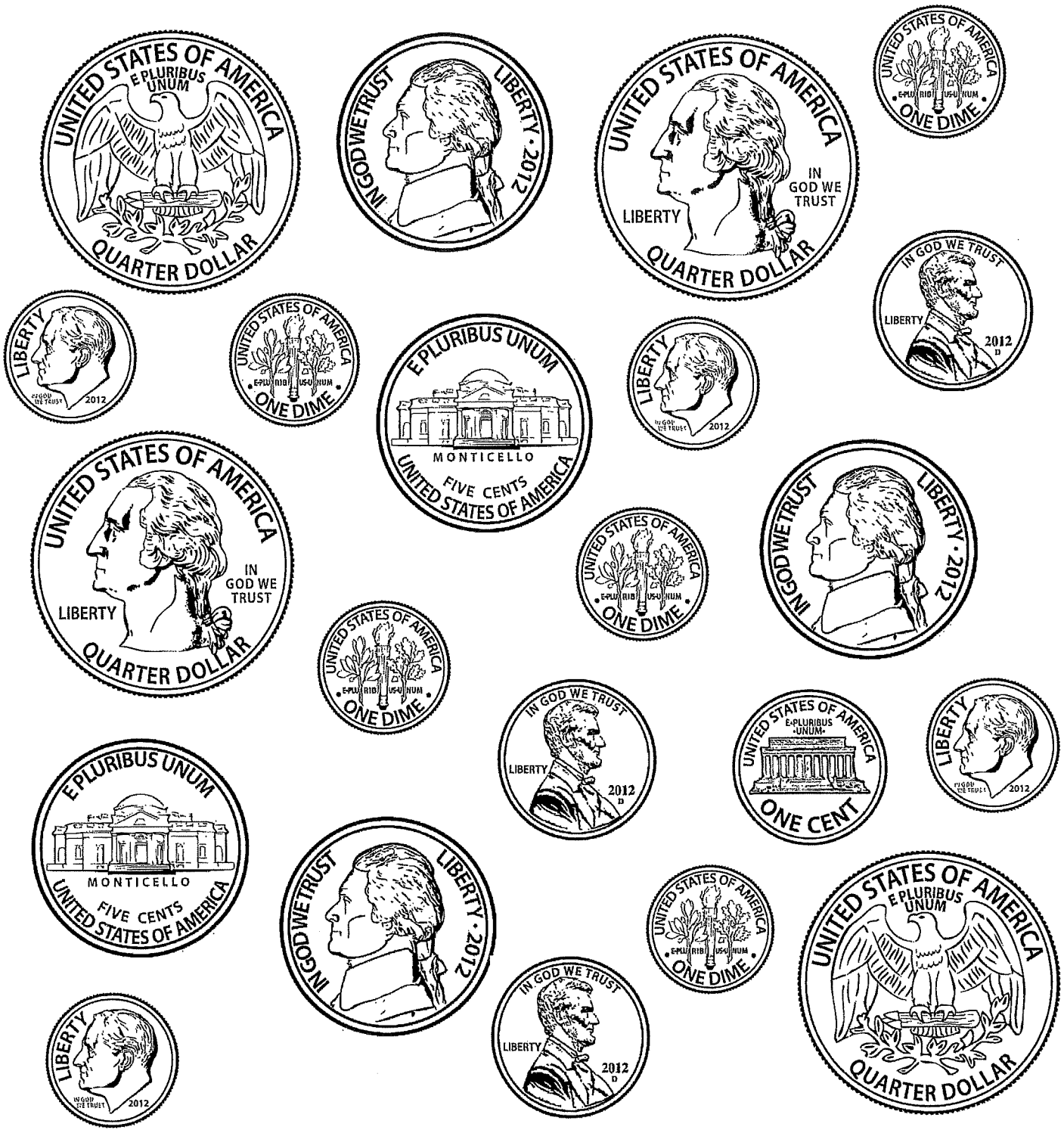

Color all the nickels blue. Color all the quarters red.
How many nickels did you find? _____
How many quarters did you find? _____

Name_____

Name and color the coin

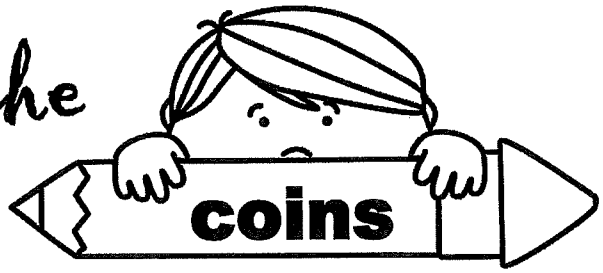

Roll the dice, name and color a coin in that row.

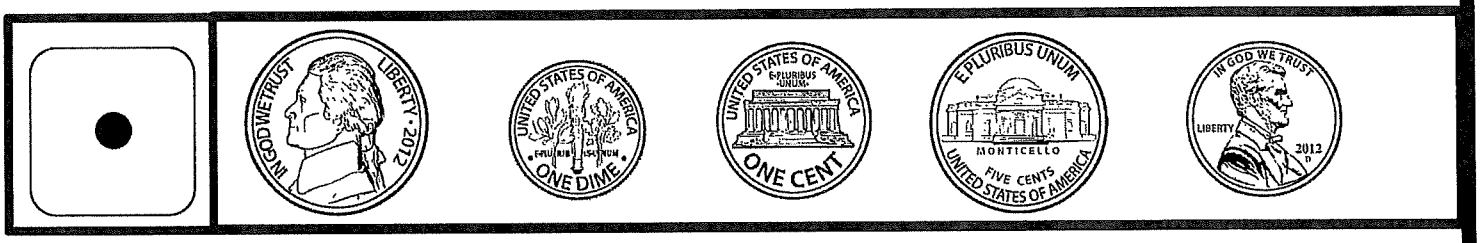

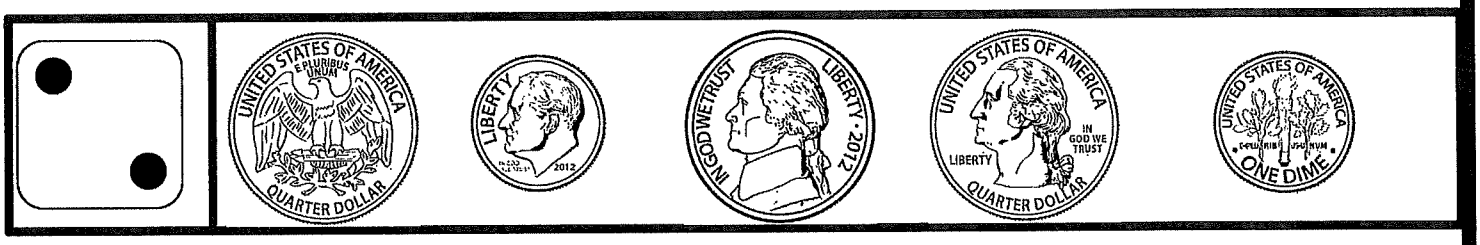

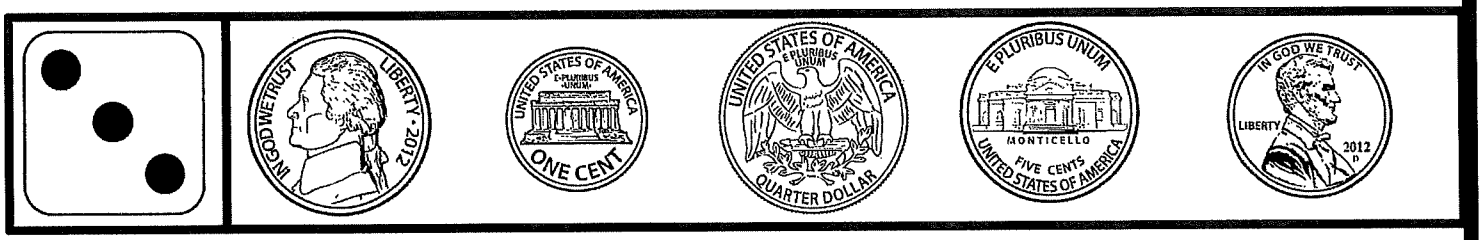

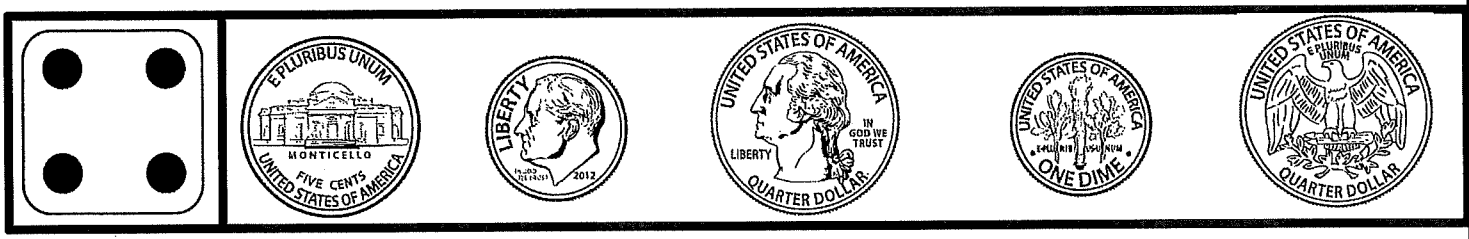

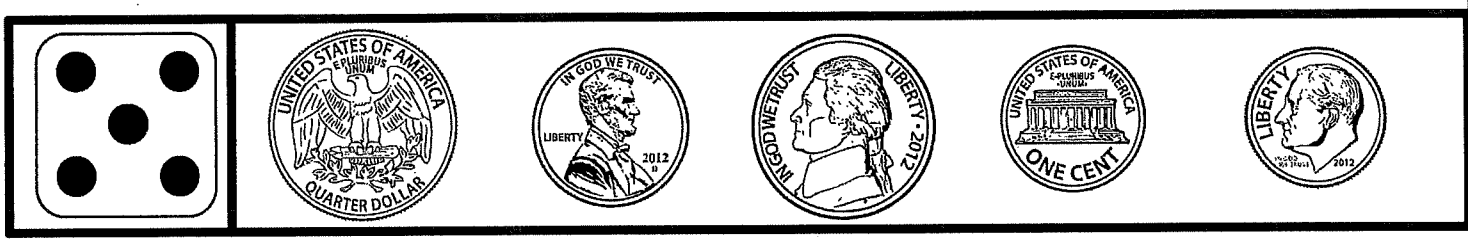

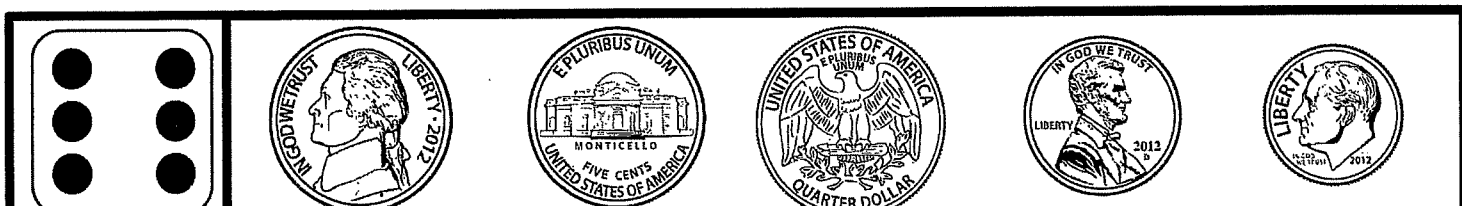

What's the value?

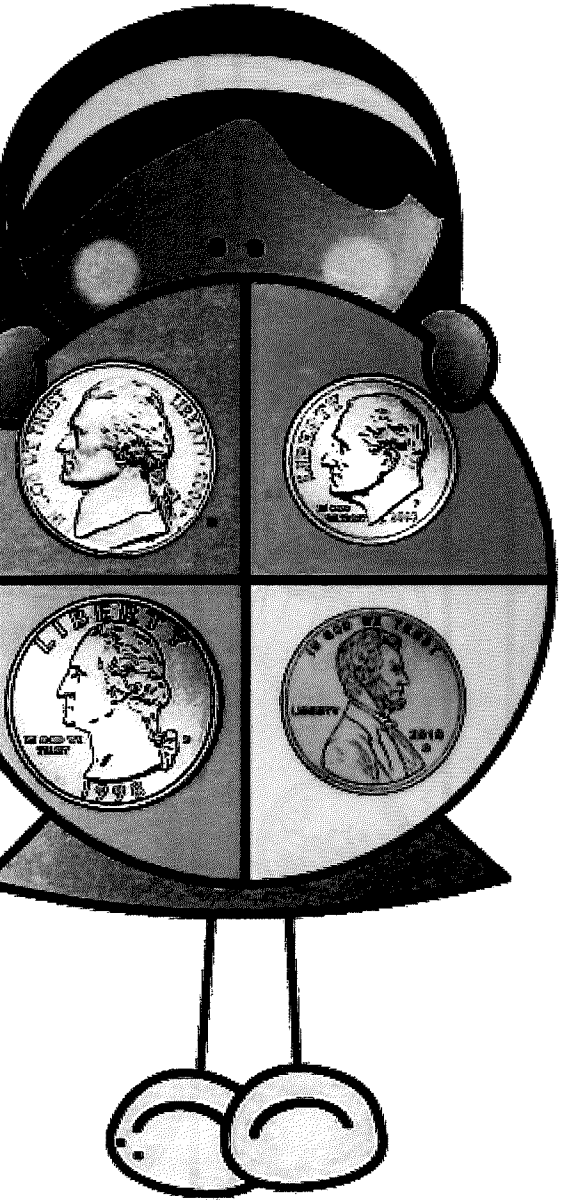

a paper clip and pencil for the spinner.

Spin the spinner, and cover the coin value.

25¢	10¢	1¢	10¢	5¢
10¢	5¢	25¢	5¢	1¢
5¢	1¢	10¢	1¢	25¢
1¢	25¢	1¢	5¢	10¢
25¢	10¢	5¢	25¢	1¢

Math 4 Fun by Stacy 2018

Find My Coins

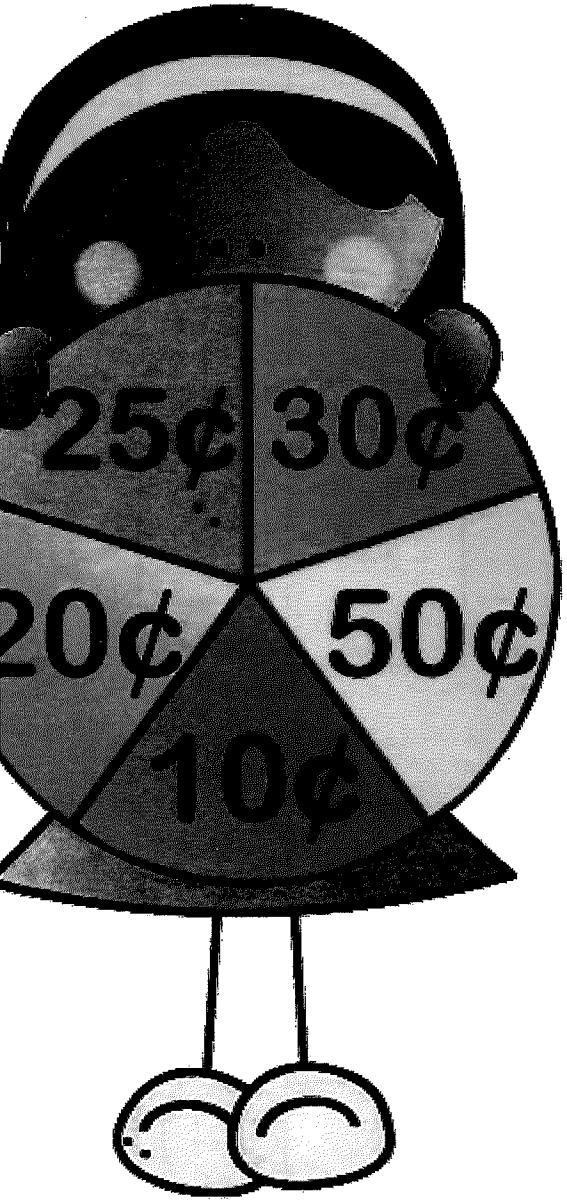

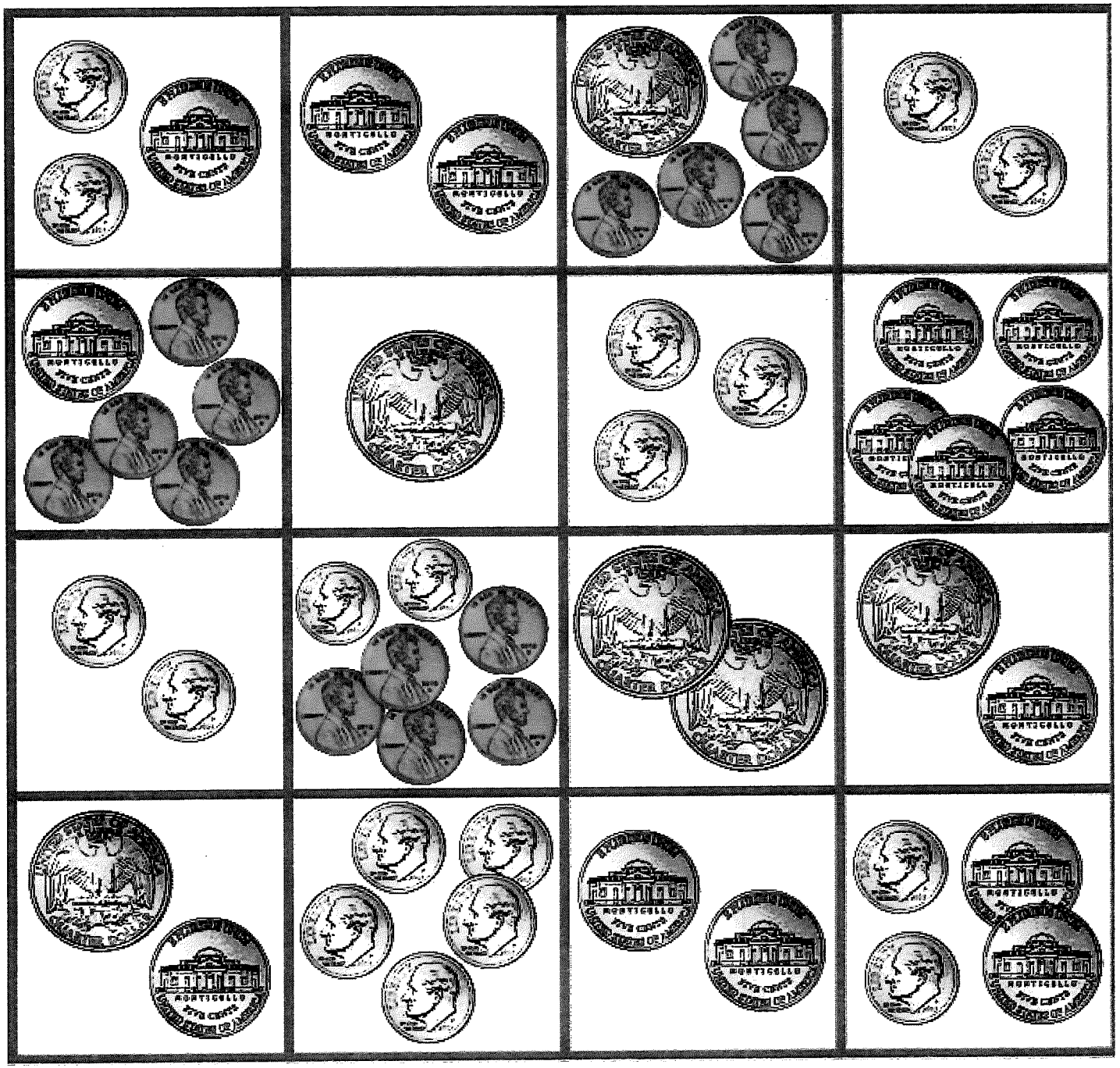

a paper clip and pencil for the spinner.

Spin the spinner, and cover the coins.

Math 4 Fun by Stacy 2018

Name: _____

Compare Numbers

Compare using <, >, or =

52	>	38

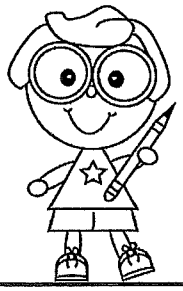

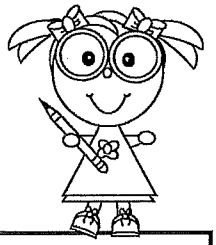

1

74		74

2

99		89

3

29		21

4

46		82

5

67		61

6

52		42

7

20		40

8

31		13

9

52		31

10

87		78

11

64		74

12

31		31

Name: _____

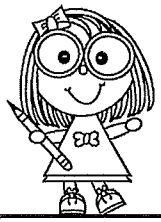

Order Numbers

Order these numbers from least to greatest.

1 78, 70, 77 _____	2 47, 97, 87 _____
3 34, 31, 39 _____	4 46, 56, 36 _____
5 79, 89, 69 _____	6 18, 13, 15 _____
7 13, 96, 57 _____	8 68, 75, 86 _____
9 36, 34, 38	10 31, 25, 30 _____

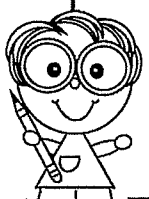

11

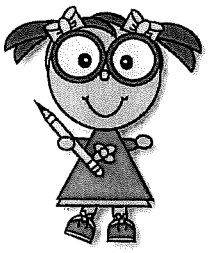

Compare.

27 < > = 17

©Teacher's Take-Out

12

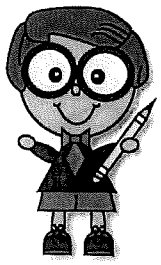

Compare.

27 < > = 45

©Teacher's Take-Out

13

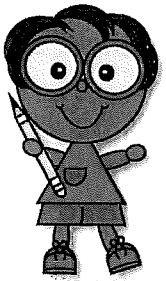

Compare.

34 < > = 34

©Teacher's Take-Out

14

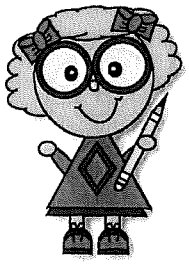

Compare.

22 < > = 32

©Teacher's Take-Out

15

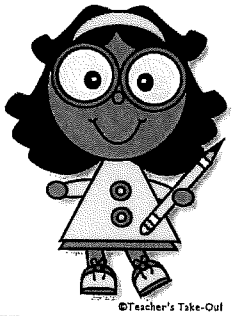

Compare.

64 < > = 23

©Teacher's Take-Out

16

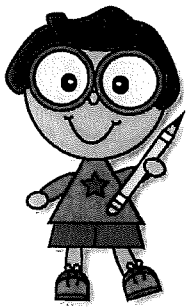

Compare.

16 < > = 61

©Teacher's Take-Out

17

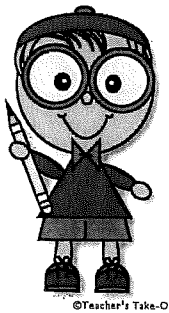

Compare.

68 < > = 68

©Teacher's Take-Out

18

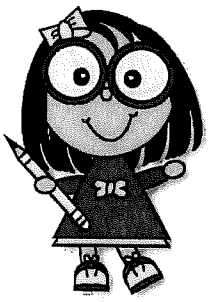

Compare.

25 < > = 24

©Teacher's Take-Out

19

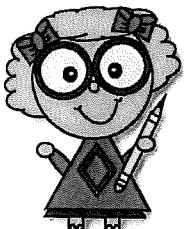

Compare.

21 < > = 20

20

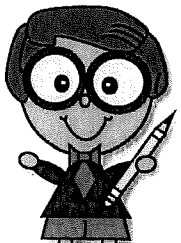

Compare.

31 < > = 38

21

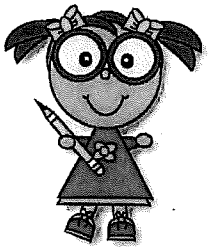

Compare.

15 < > = 15

©Teacher's Take-Out

22

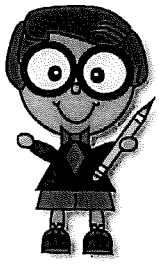

Compare.

37 < > = 26

©Teacher's Take-Out

23

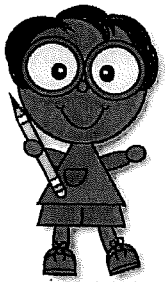

Compare.

53 < > = 24

©Teacher's Take-Out

24

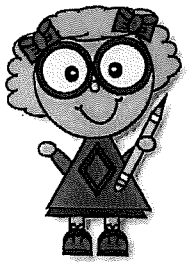

Compare.

28 < > = 59

©Teacher's Take-Out

25

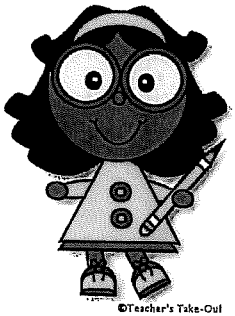

Compare.

80 < > = 79

©Teacher's Take-Out

26

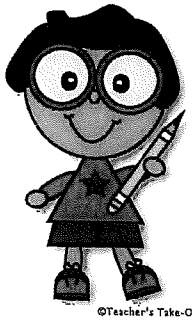

Compare.

35 < > = 53

©Teacher's Take-Out

27

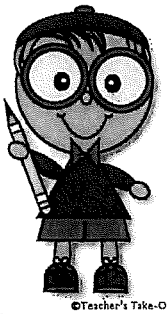

Compare.

84 < > = 84

©Teacher's Take-Out

28

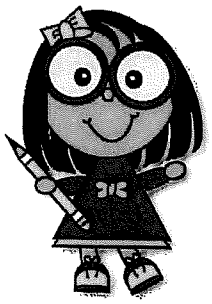

Compare.

74 < > = 32

©Teacher's Take-Out

29

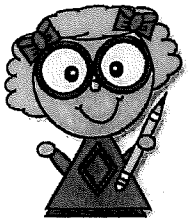

Compare.

26 < > = 84

30

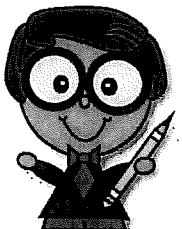

Compare.

88 < > = 78

Name_____

COLOR BY CODE

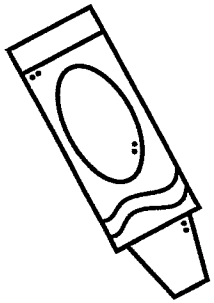

SURF AND SHAPES

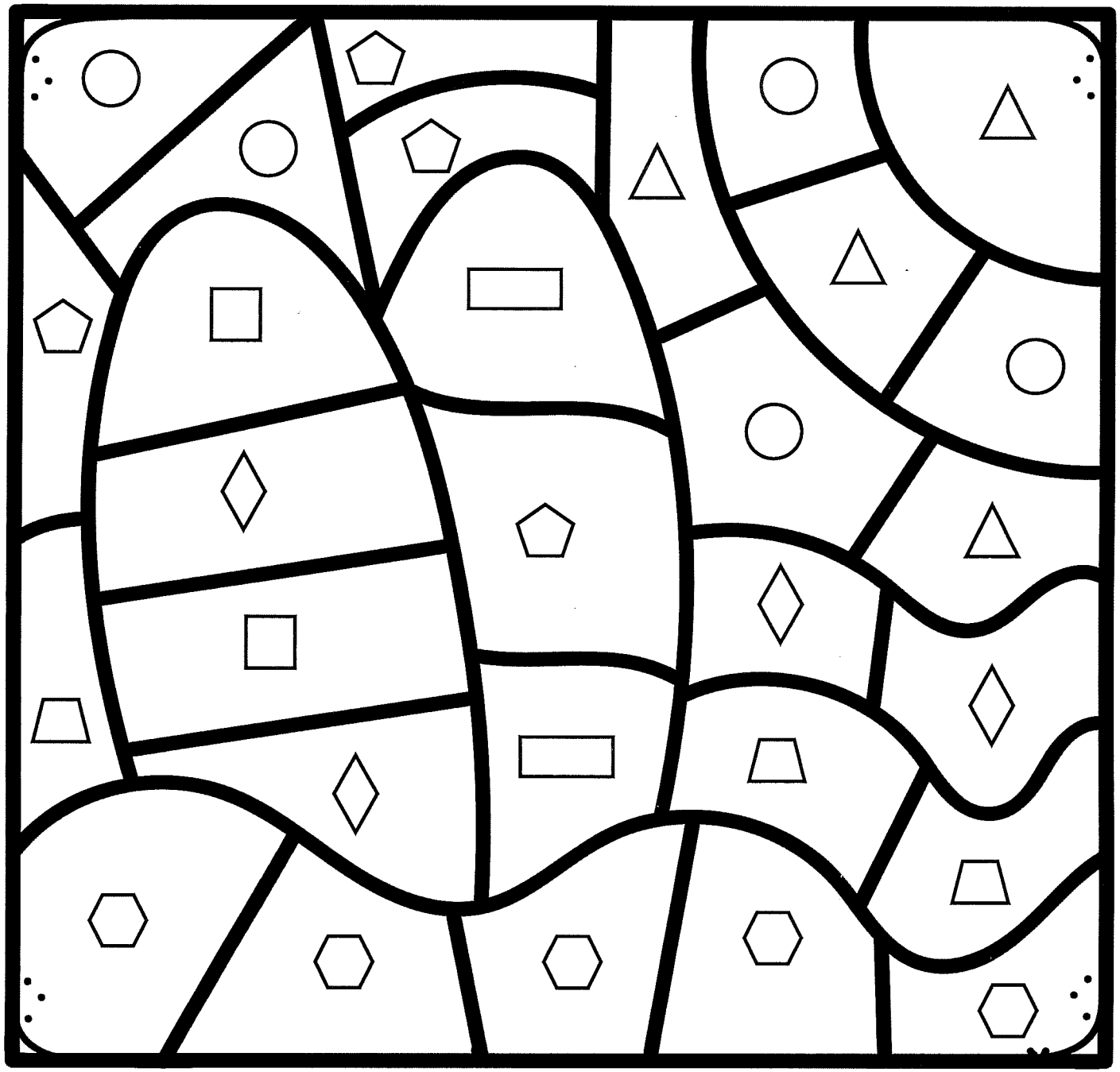

- green- ▭
- light green- □
- orange- ○
- yellow- △
- blue- ⏢
- light blue- ◇
- pink- ⬠
- brown- ⬡

Spin Each Spinner to Make a 2 Digit Number

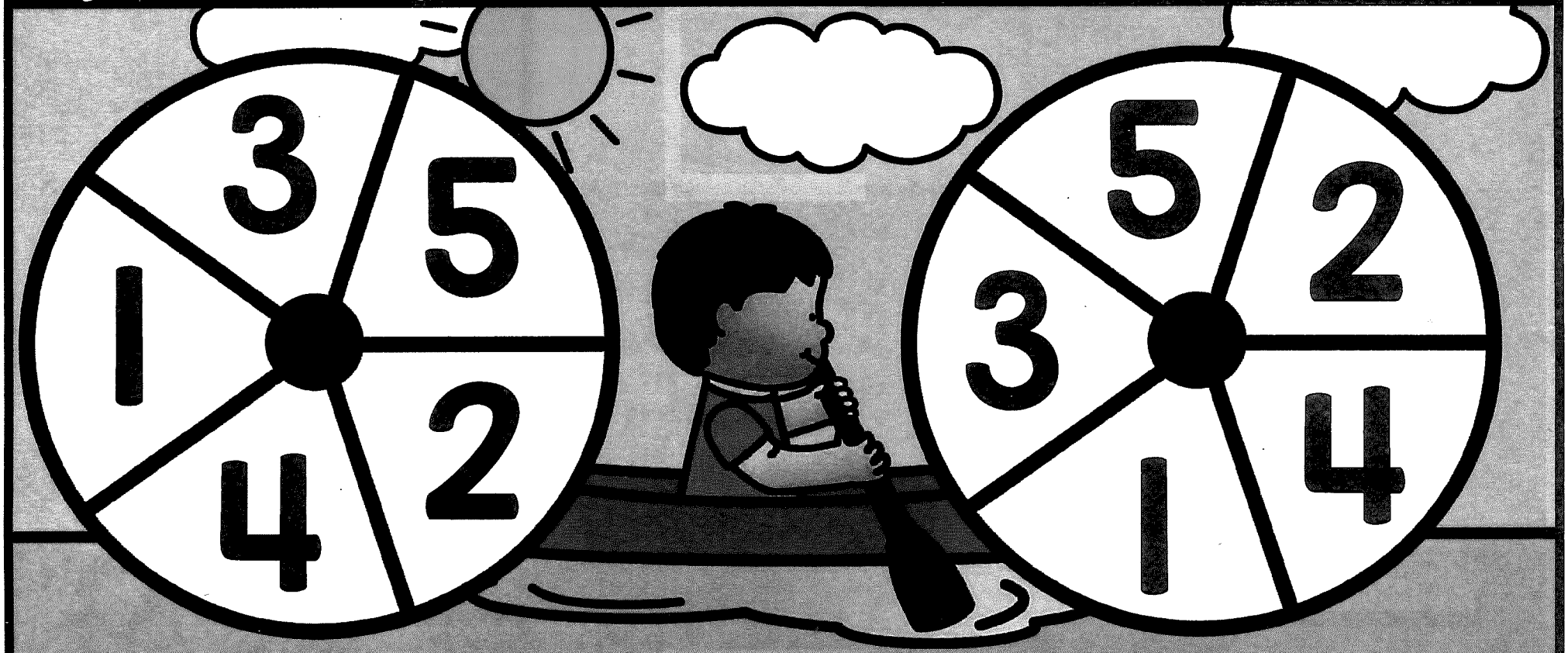

Write the number you made and the next 5 numbers:

© Annie Moffatt @ The Moffatt Girls

Spin Each Spinner to Make a 2 Digit Number

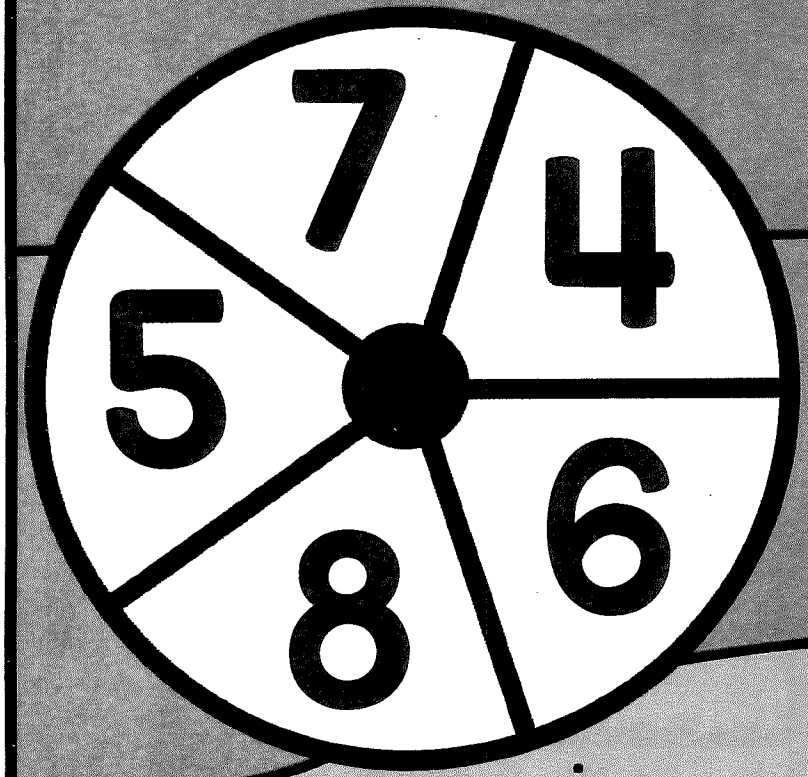

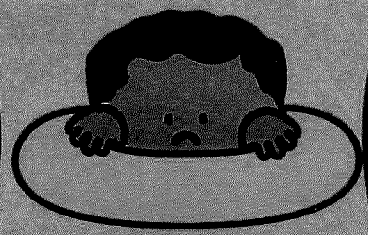

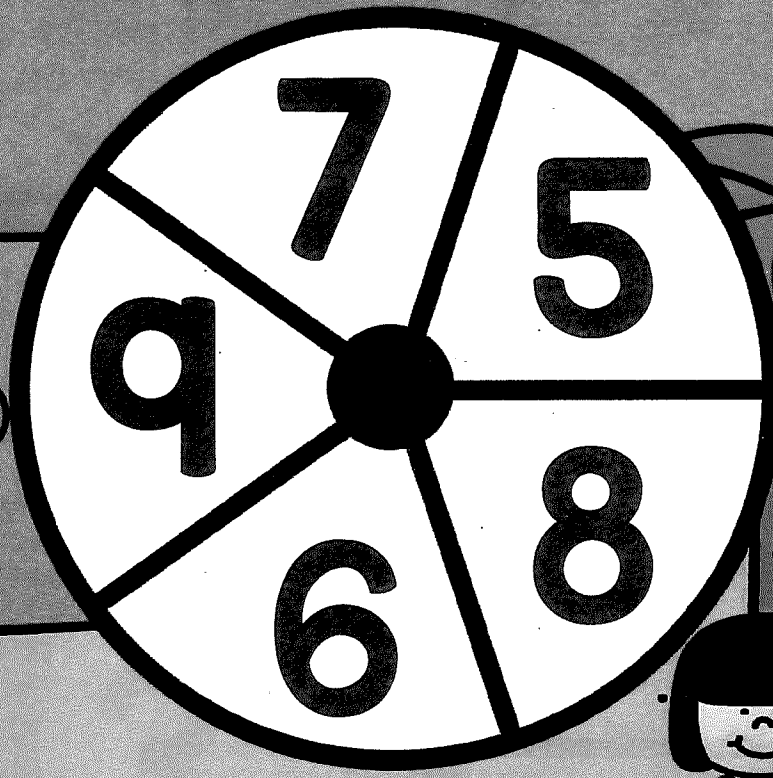

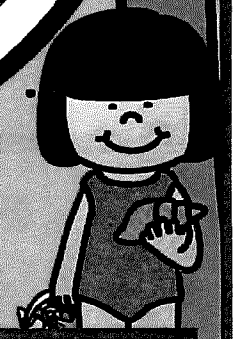

Write the number you made and the next 5 numbers:

© Annie Moffatt @ The Moffatt Girls

Name: _____

Sandy Ten Frames

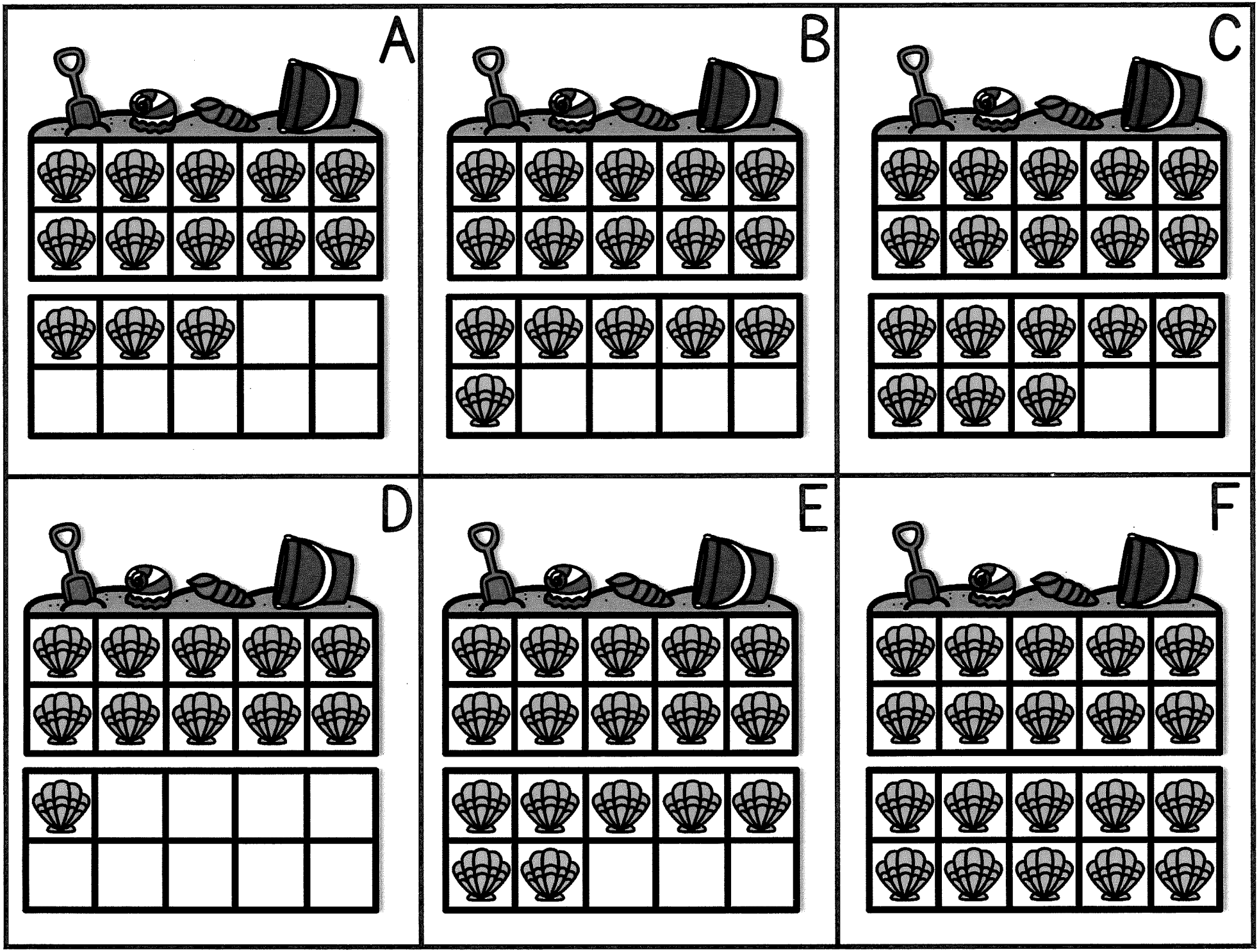

Directions: Count the ten frame to determine the number represented. Create an addition sentence to match and record it below.

A	____ +	____ =	____	F	____ +	____ =	____
B	____ +	____ =	____	G	____ +	____ =	____
C	____ +	____ =	____	H	____ +	____ =	____
D	____ +	____ =	____	I	____ +	____ =	____
E	____ +	____ =	____	J	____ +	____ =	____

A
B
C
D
E
F

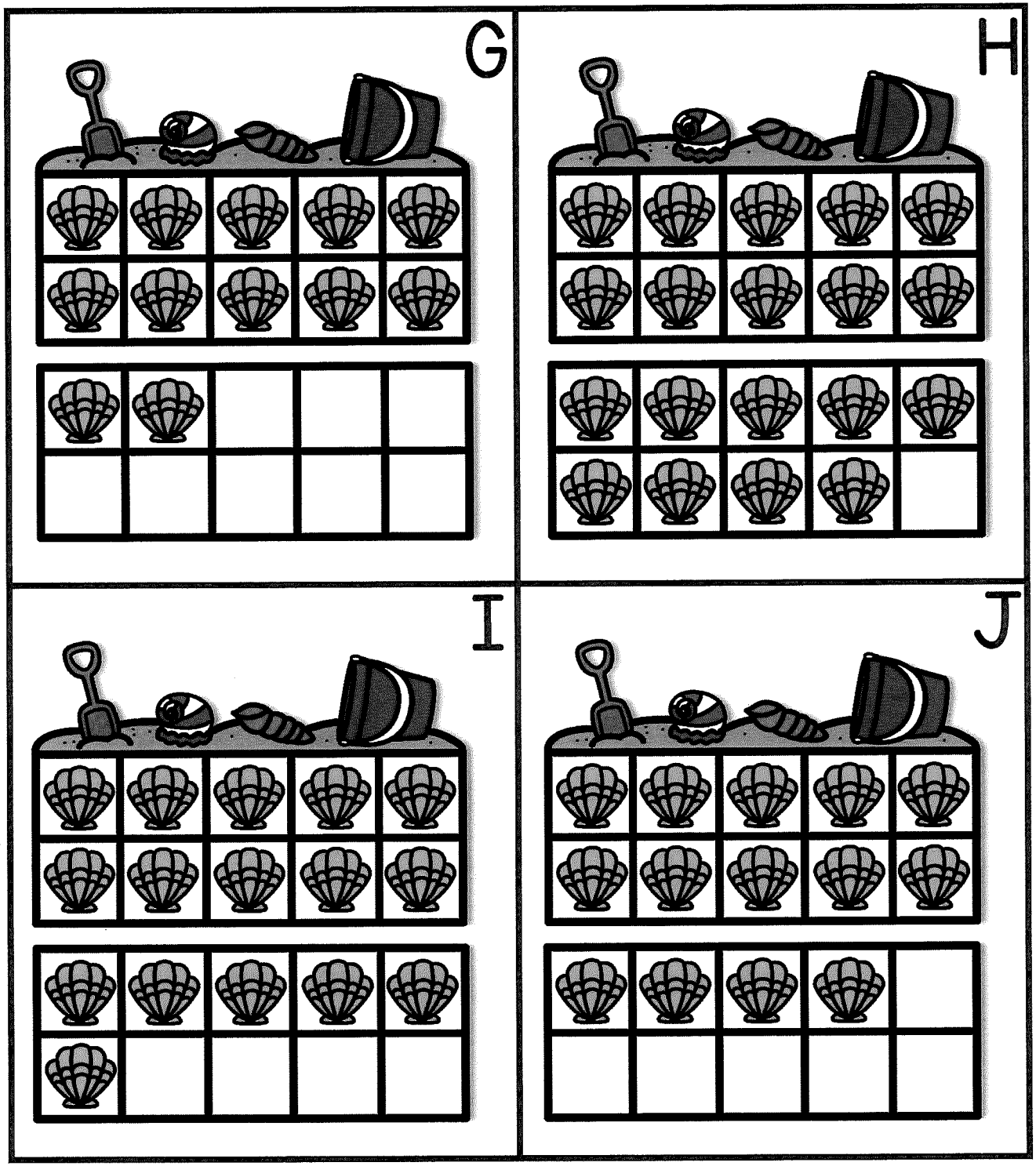
G
H
I
J

Name: _____

Directions: Match the letter on the card to the letters below.
Write an addition sentence to match the pictures on the card.

At the Beach **Addition**

A	____ +	____ =	____	B	____ +	____ =	____
C	____ +	____ =	____	D	____ +	____ =	____
E	____ +	____ =	____	F	____ +	____ =	____
G	____ +	____ =	____	H	____ +	____ =	____
I	____ +	____ =	____	J	____ +	____ =	____
K	____ +	____ =	____	L	____ +	____ =	____

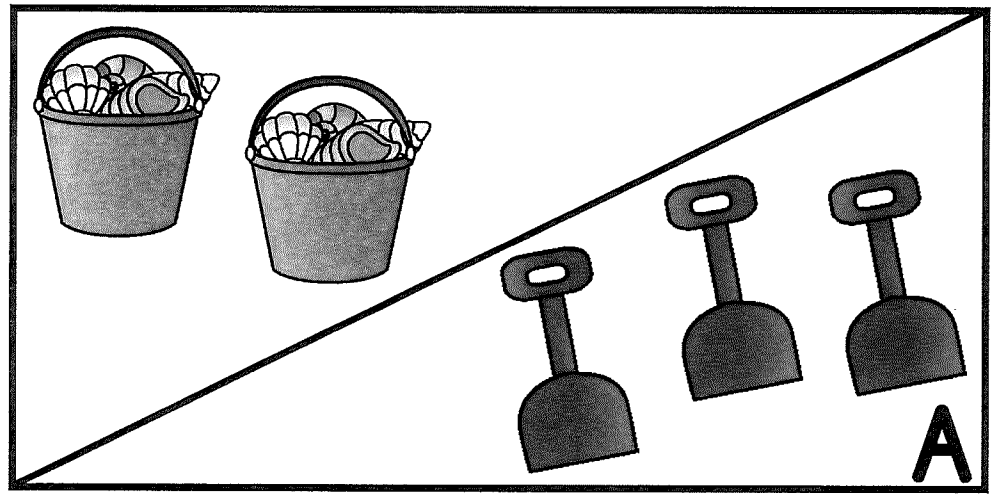

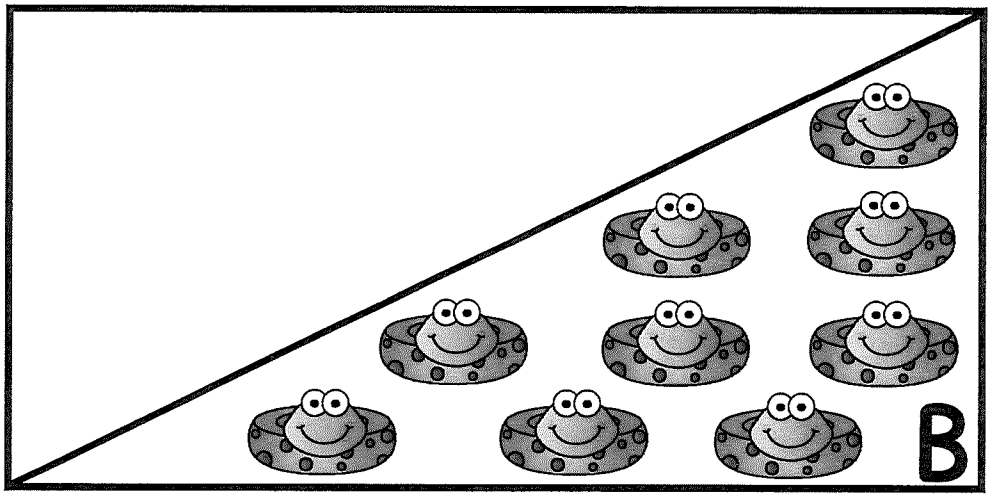

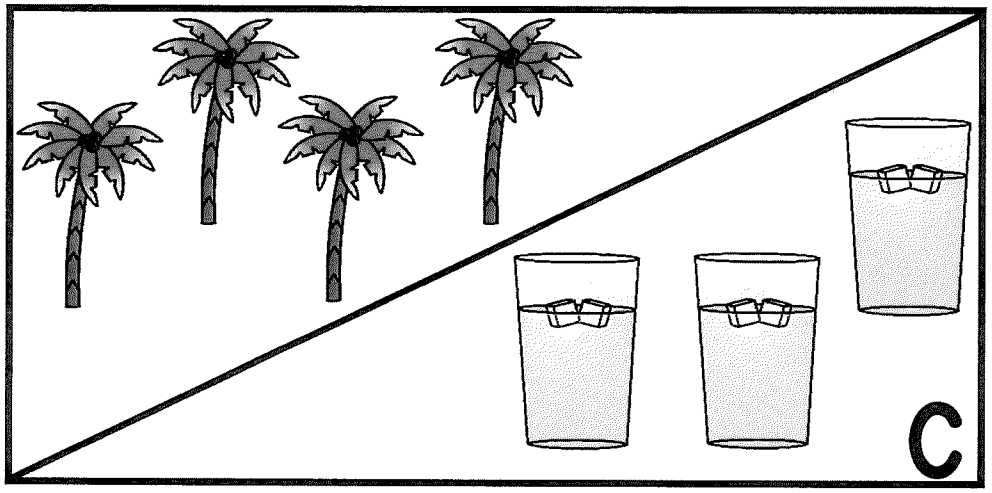

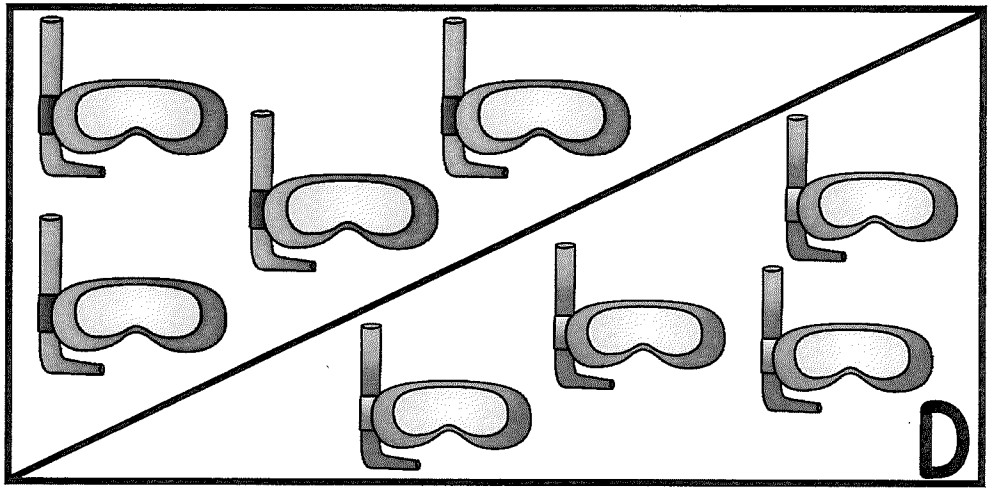

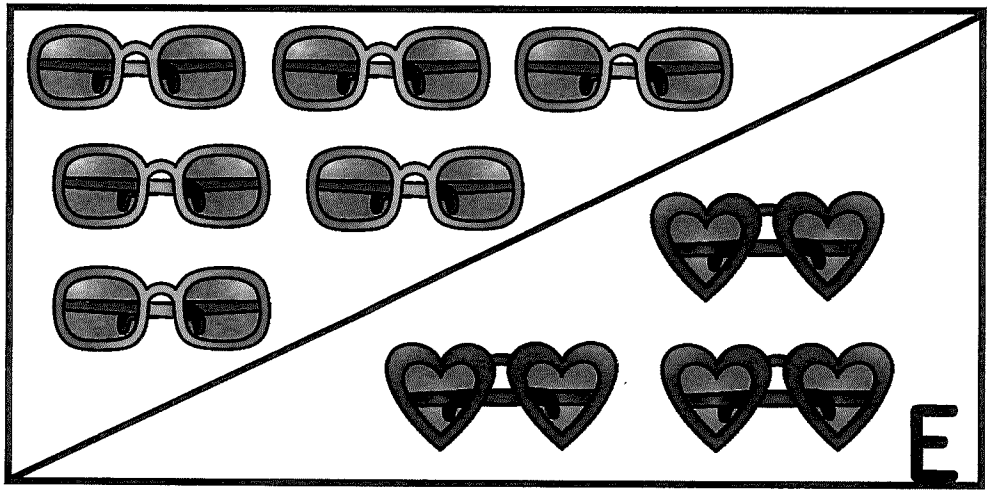

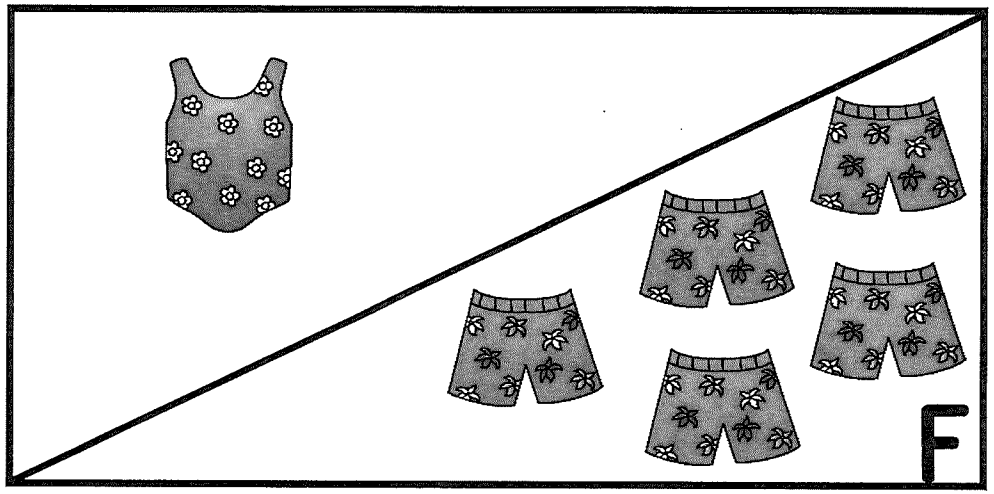

The Printable Princess

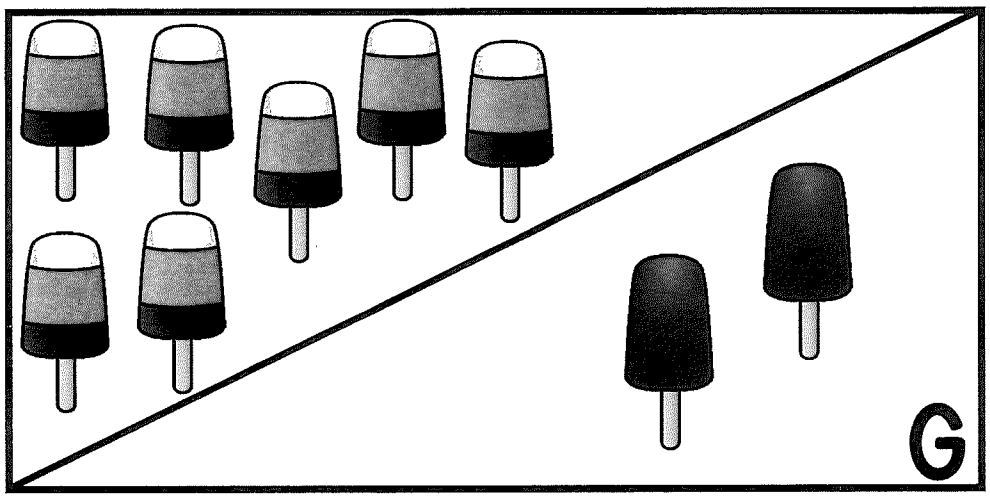
G

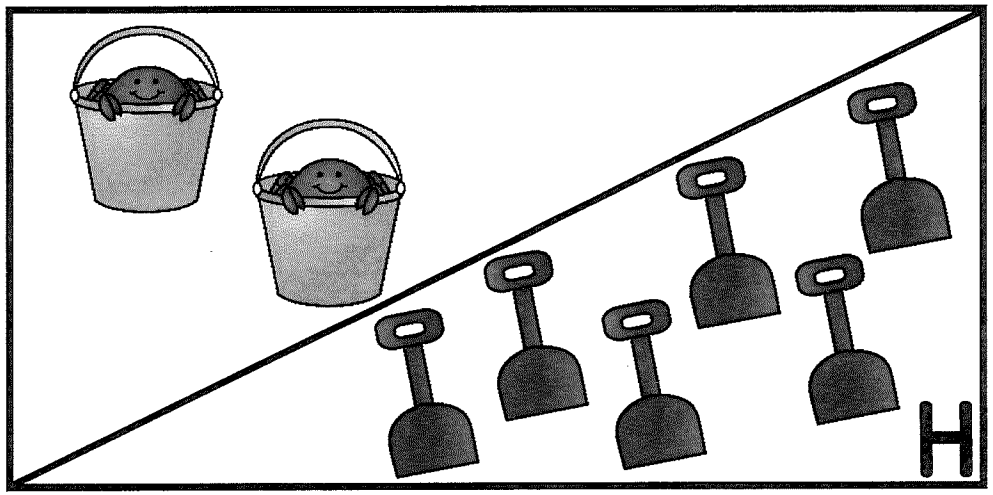
H

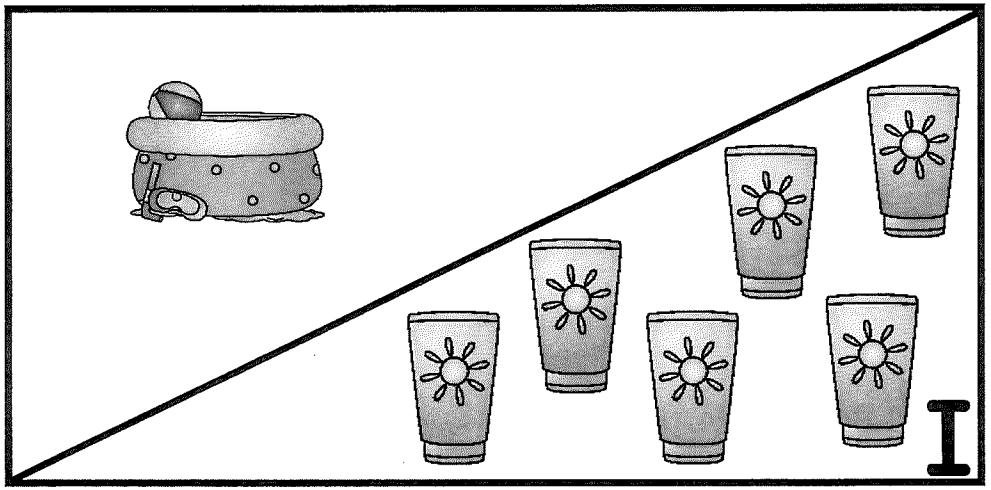
I

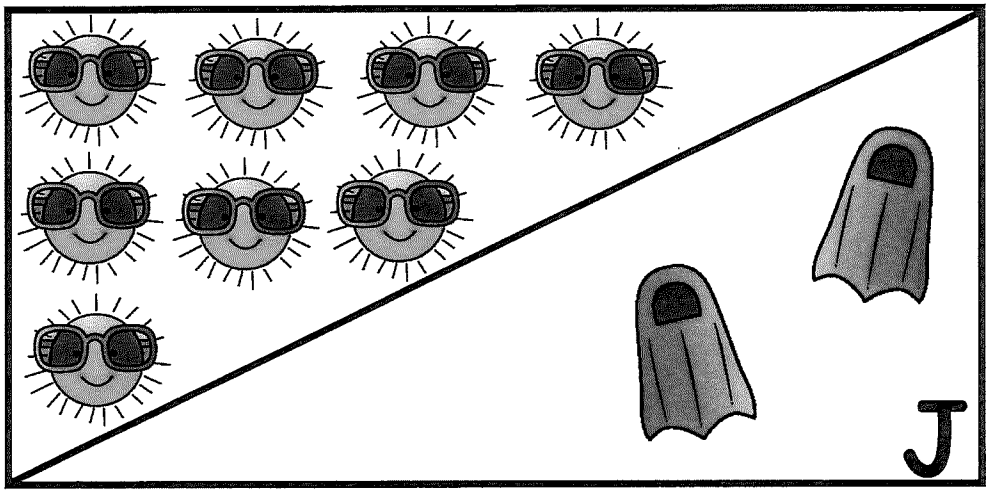
J

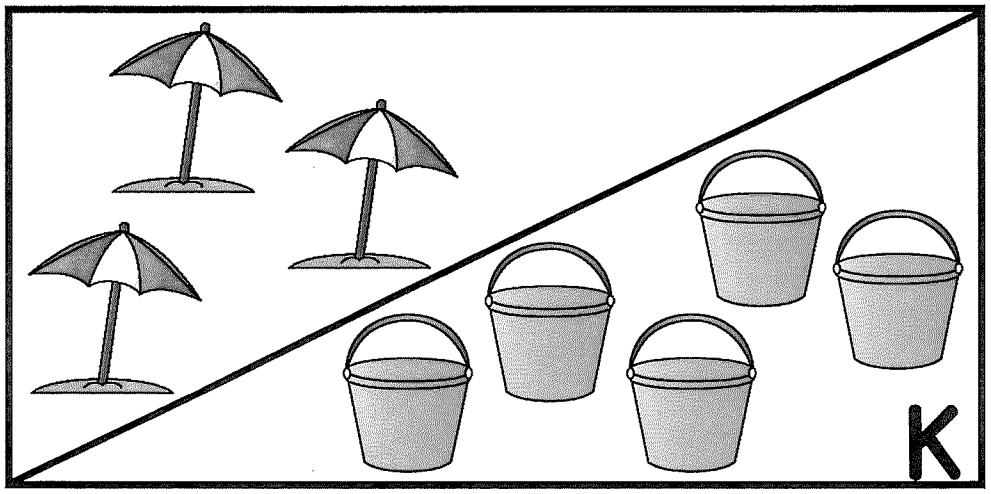
K

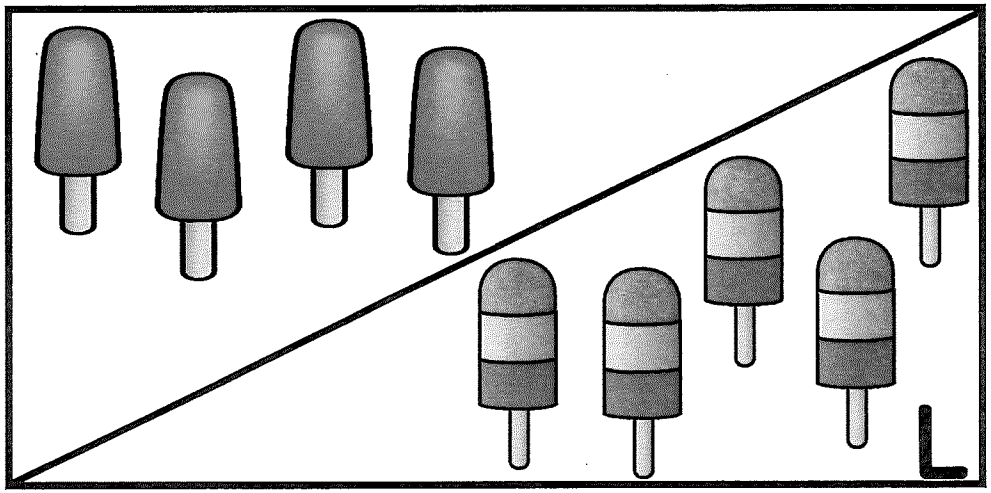
L

Name: _____

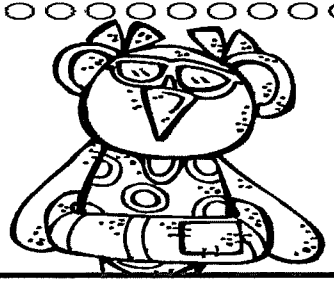

Directions: Count the base ten blocks. Dab the number to show your answer.

Base Ten Dab

12 / 11	17 / 18	15 / 16
14 / 13	9 / 10	20 / 19
17 / 18	13 / 12	10 / 11

Name: _____

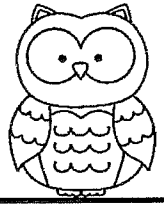

Directions: Use the pictures below to write a subtraction sentence.

Summer **Subtraction**

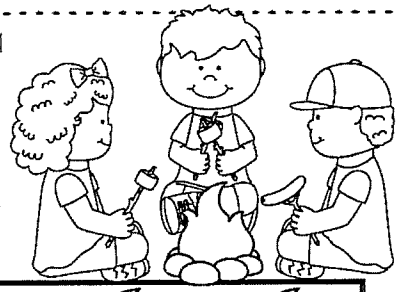

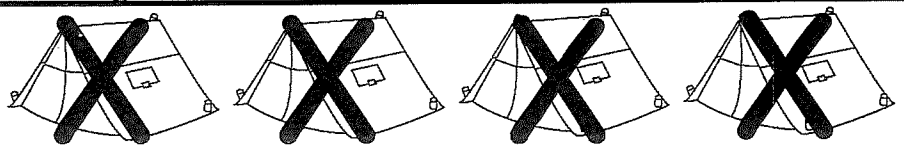

_____ - _____ = _____

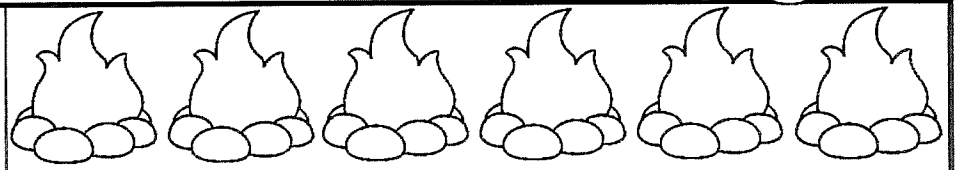

_____ - _____ = _____

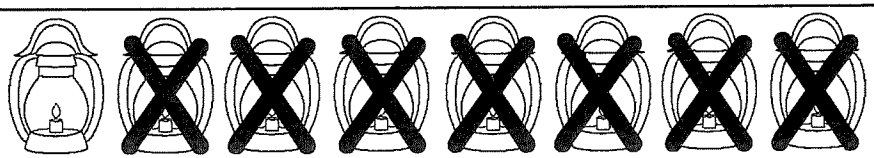

_____ - _____ = _____

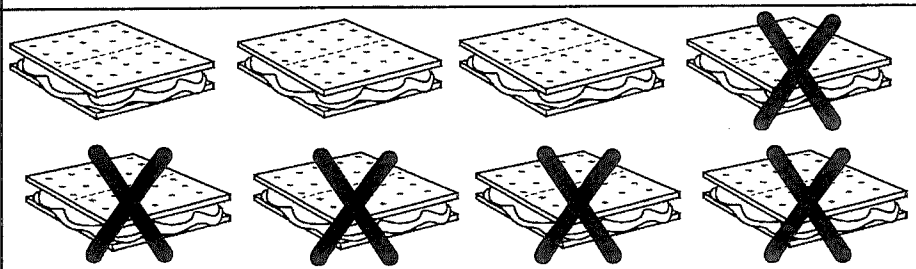

_____ - _____ = _____

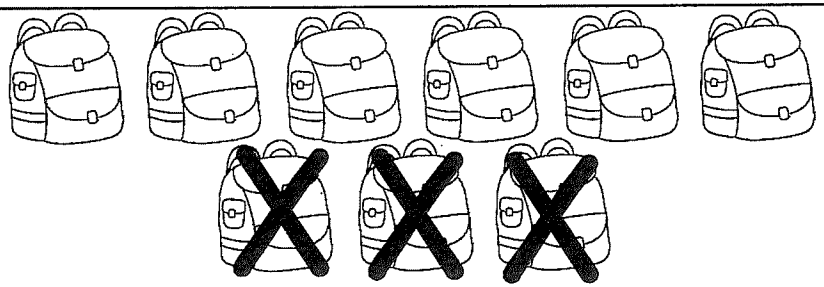

_____ - _____ = _____

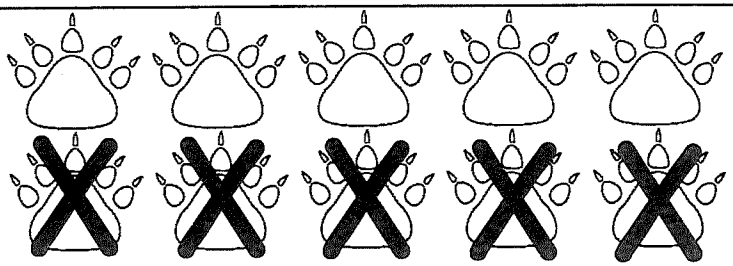

_____ - _____ = _____

The Printable Princess

Sorting Coins by Type

penny

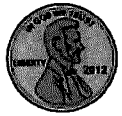

nickel

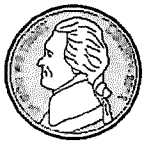

dime

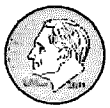

quarter

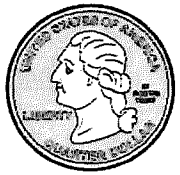

© Annie Moffatt @ The Moffatt Girls

Name: _____

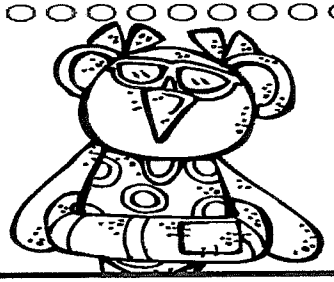

Directions: Count the base ten blocks. Dab the number to show your answer.

Base Ten Dab

24 / 23	24 / 25	29 / 30
28 / 27	21 / 22	24 / 23
21 / 22	26 / 27	25 / 26

Name: _____

Count and Compare

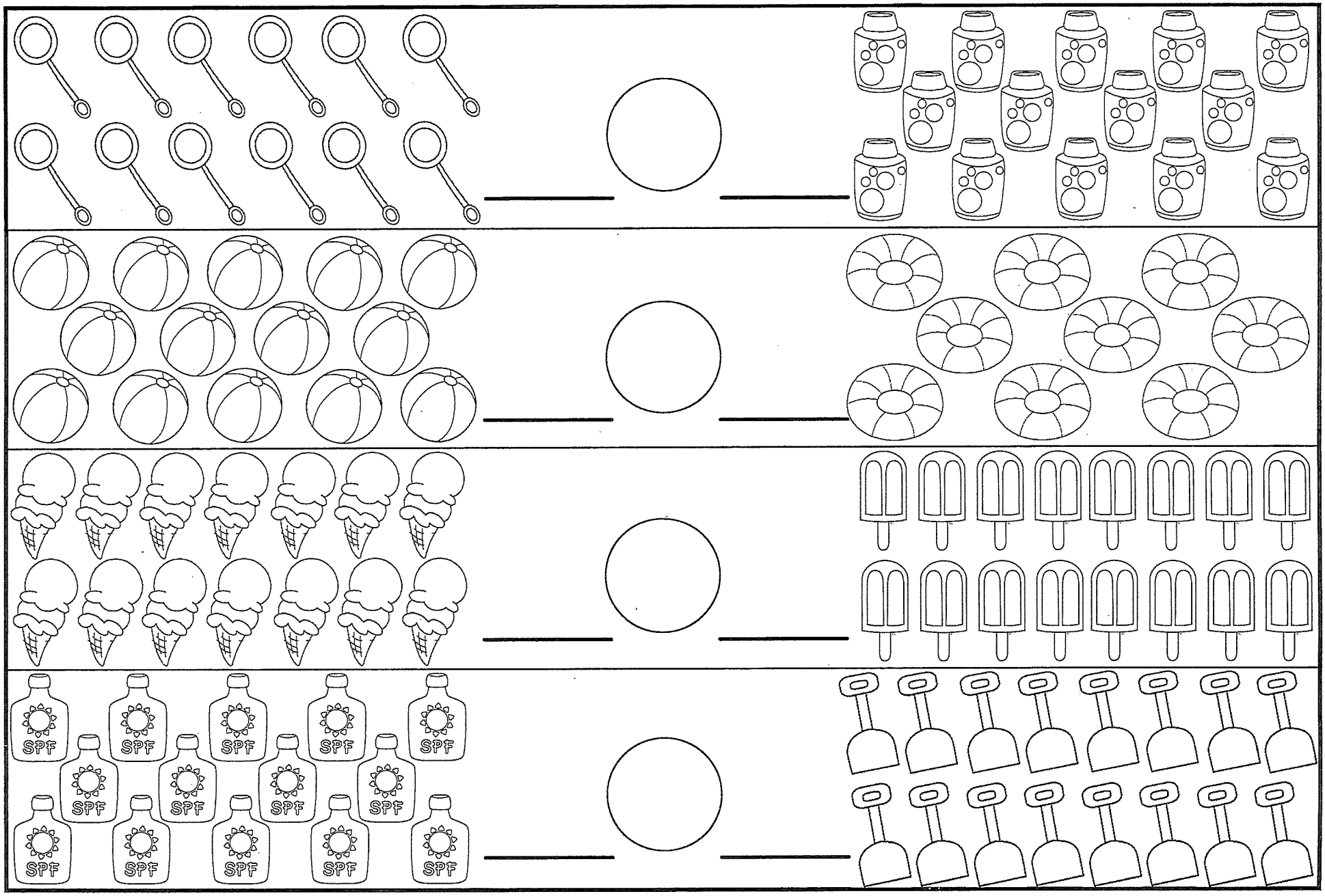

Directions: Count each set of objects and record the number on the line. In the circle, use the symbols < > or = to compare the numbers.

Name: _____

Directions: Use the pictures below to write an addition sentence.

At the Beach **Addition**

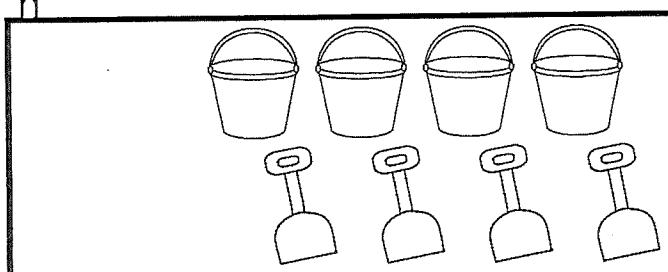

_____ + _____ = _____

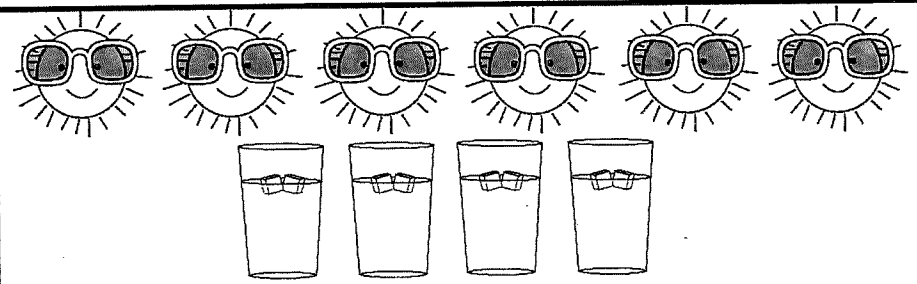

_____ + _____ = _____

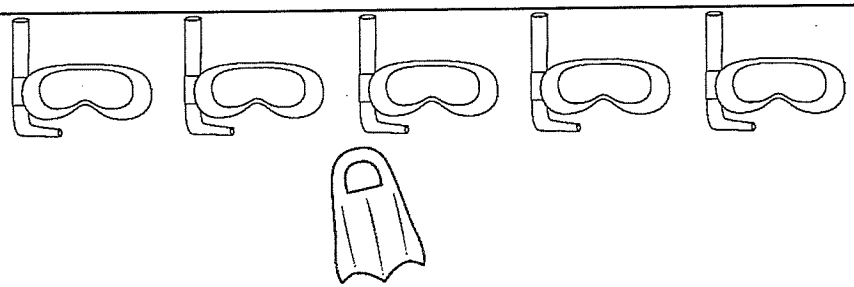

_____ + _____ = _____

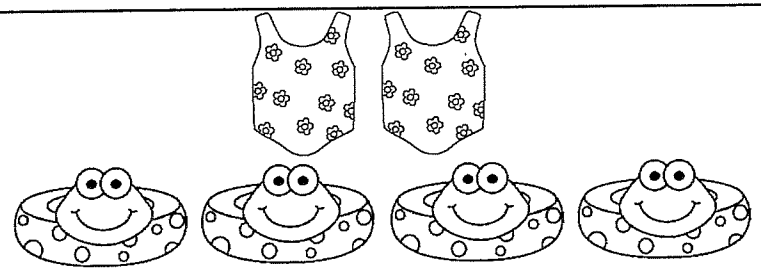

_____ + _____ = _____

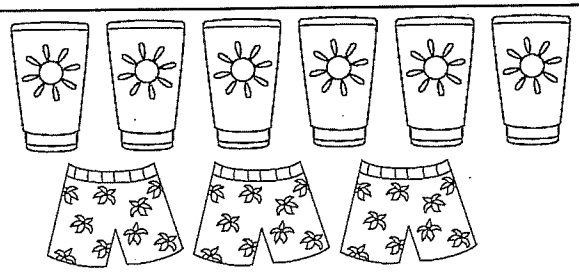

_____ + _____ = _____

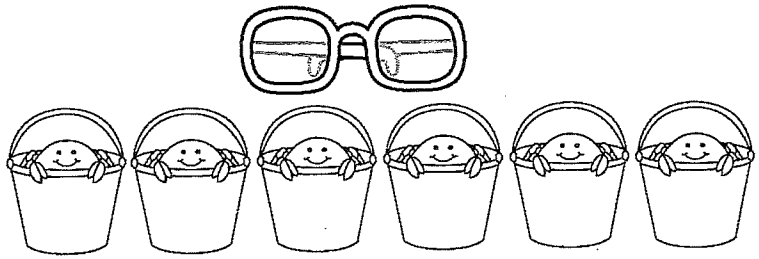

_____ + _____ = _____

The Printable Princess

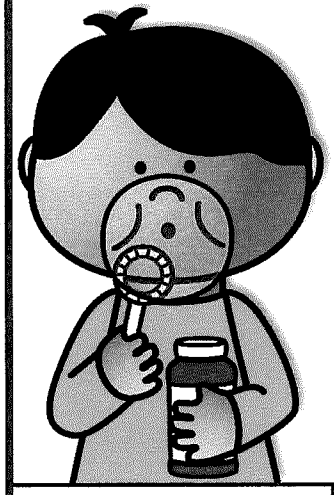

A

4

9 - 6 =	2 + 2 =	7 - 1 =

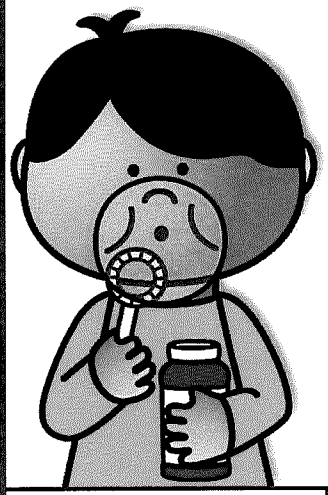

B

6

9 - 3 =	3 + 5 =	8 - 4 =

C

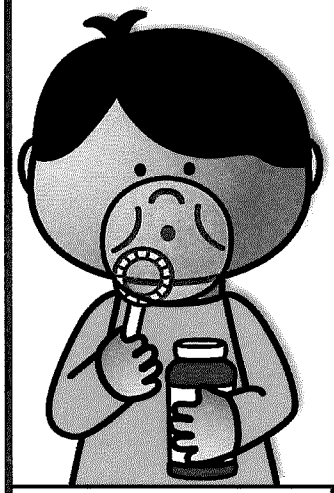

9

6 + 2 =	9 - 2 =	5 + 4 =

D

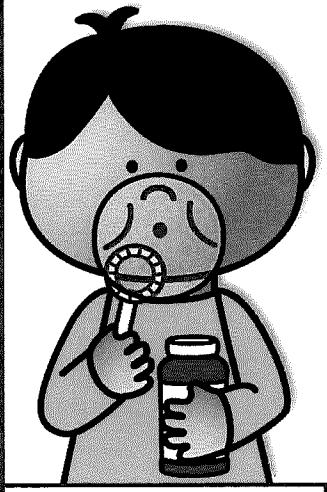

5

7 - 2 =	4 + 0 =	8 - 4 =

E

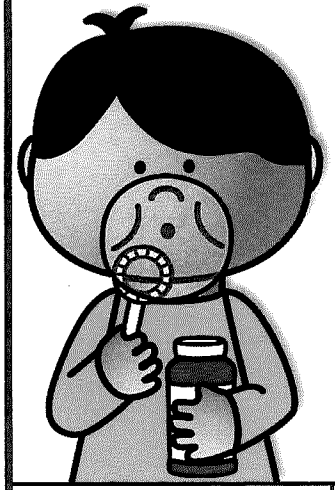

3

2 + 3 =	10 − 8 =	7 − 4 =

F

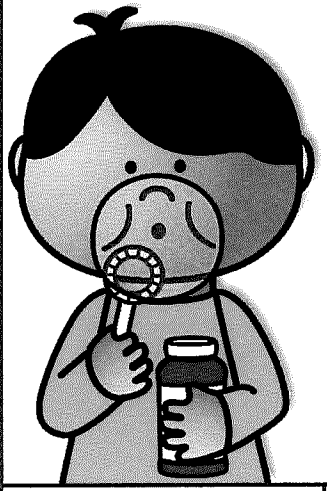

8

10 − 3 =	6 + 2 =	5 + 4 =

G

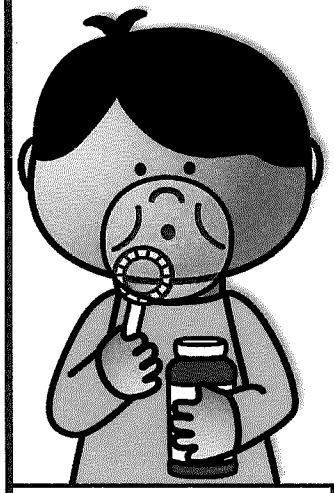

10

4 + 6 =	5 + 2 =	7 + 1 =

H

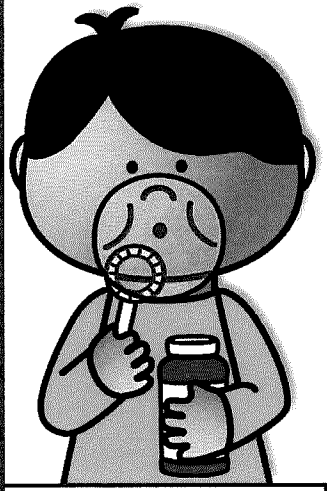

2

9 − 4 =	7 − 3 =	8 − 6 =

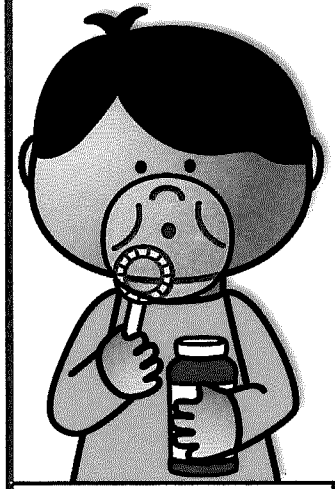

I

1

0 - 3 =	6 - 5 =	7 - 5 =

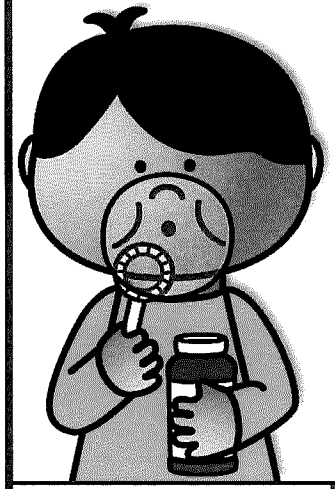

J

7

3 + 4 =	10 - 4 =	2 + 6 =

Name: _____

Bubbly Equations

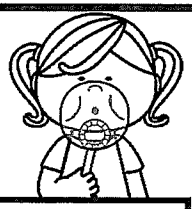

Directions: Solve to determine which equation matches the number. Record the equation on the lines below.

A	___ ○ ___	=	___	F	___ ○ ___	=	___
B	___ ○ ___	=	___	G	___ ○ ___	=	___
C	___ ○ ___	=	___	H	___ ○ ___	=	___
D	___ ○ ___	=	___	I	___ ○ ___	=	___
E	___ ○ ___	=	___	J	___ ○ ___	=	___