I CAN SUBTRACT!

Cross out the correct number of objects and solve the problem.

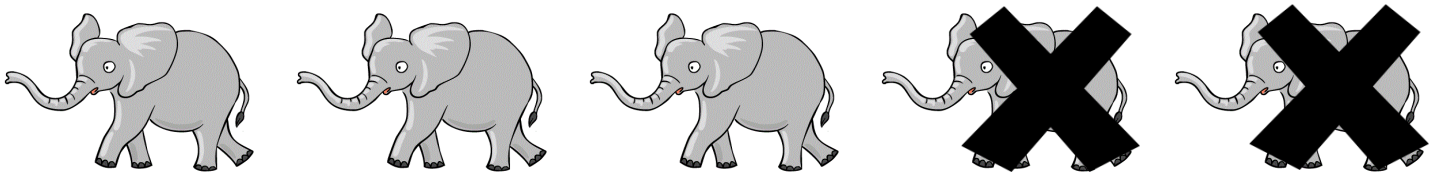

5 - 2 = _____

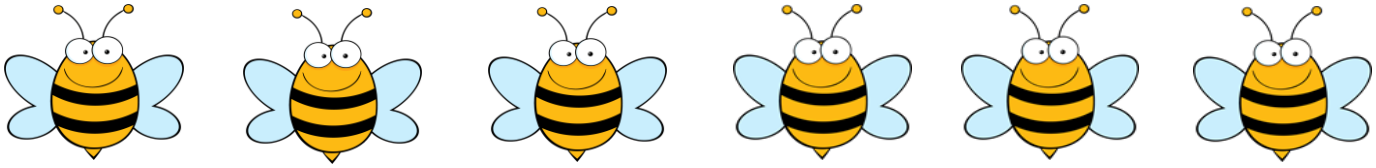

6 - 3 = _____

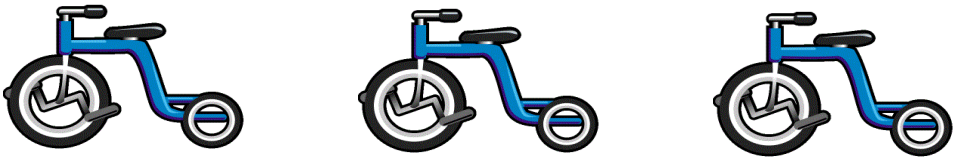

3 - 2 = _____

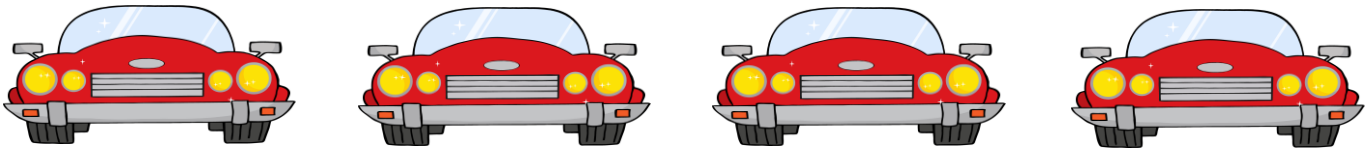

4 - 1 = _____

©preschool-printable-activities.com